26A

Prénom .....

Date .....

Maths au CP

Nombres et calculs

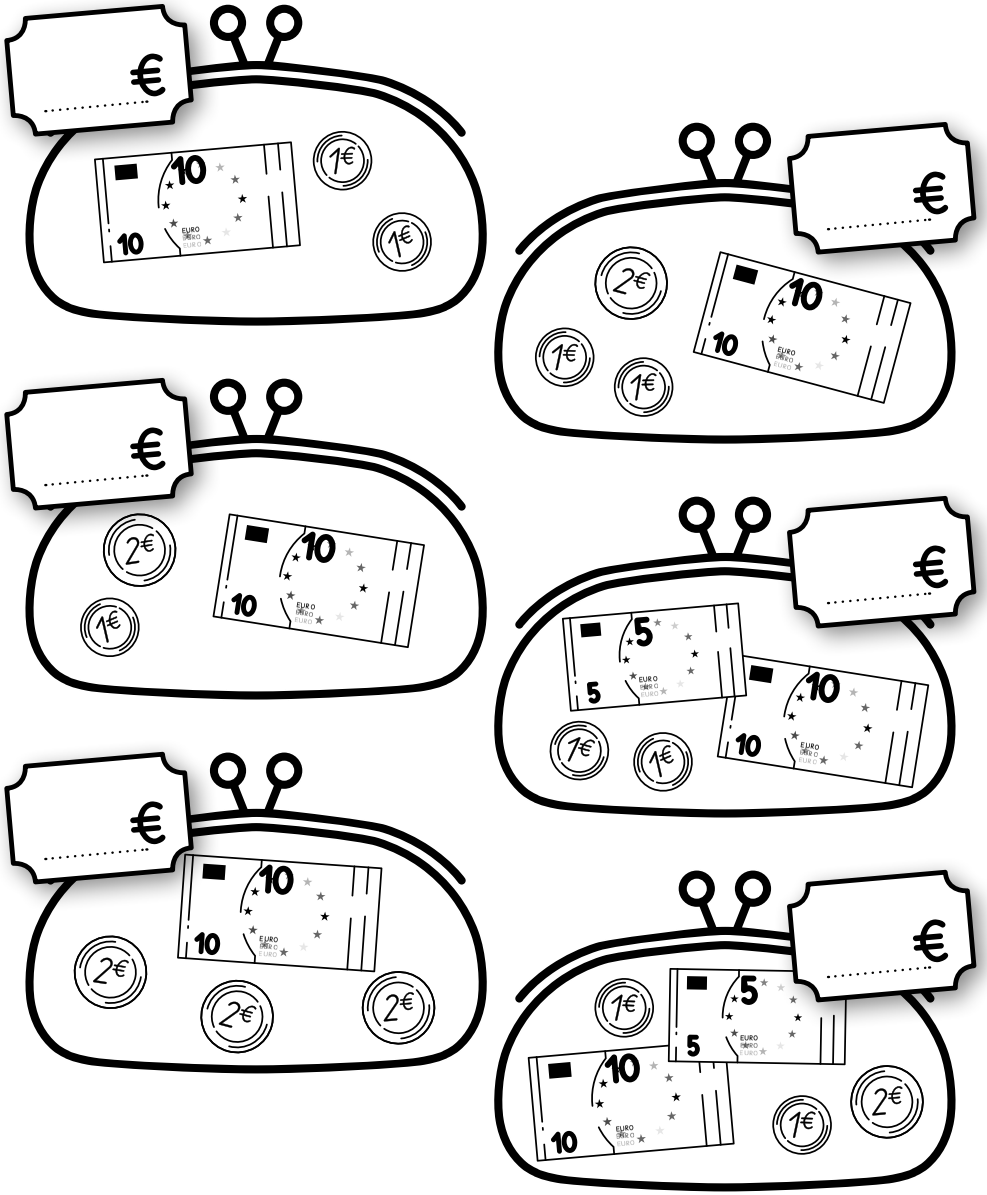

Écris la somme contenue dans chaque portemonnaie.

26A

Prénom .....

Date .....

Maths au CP

Nombres et calculs

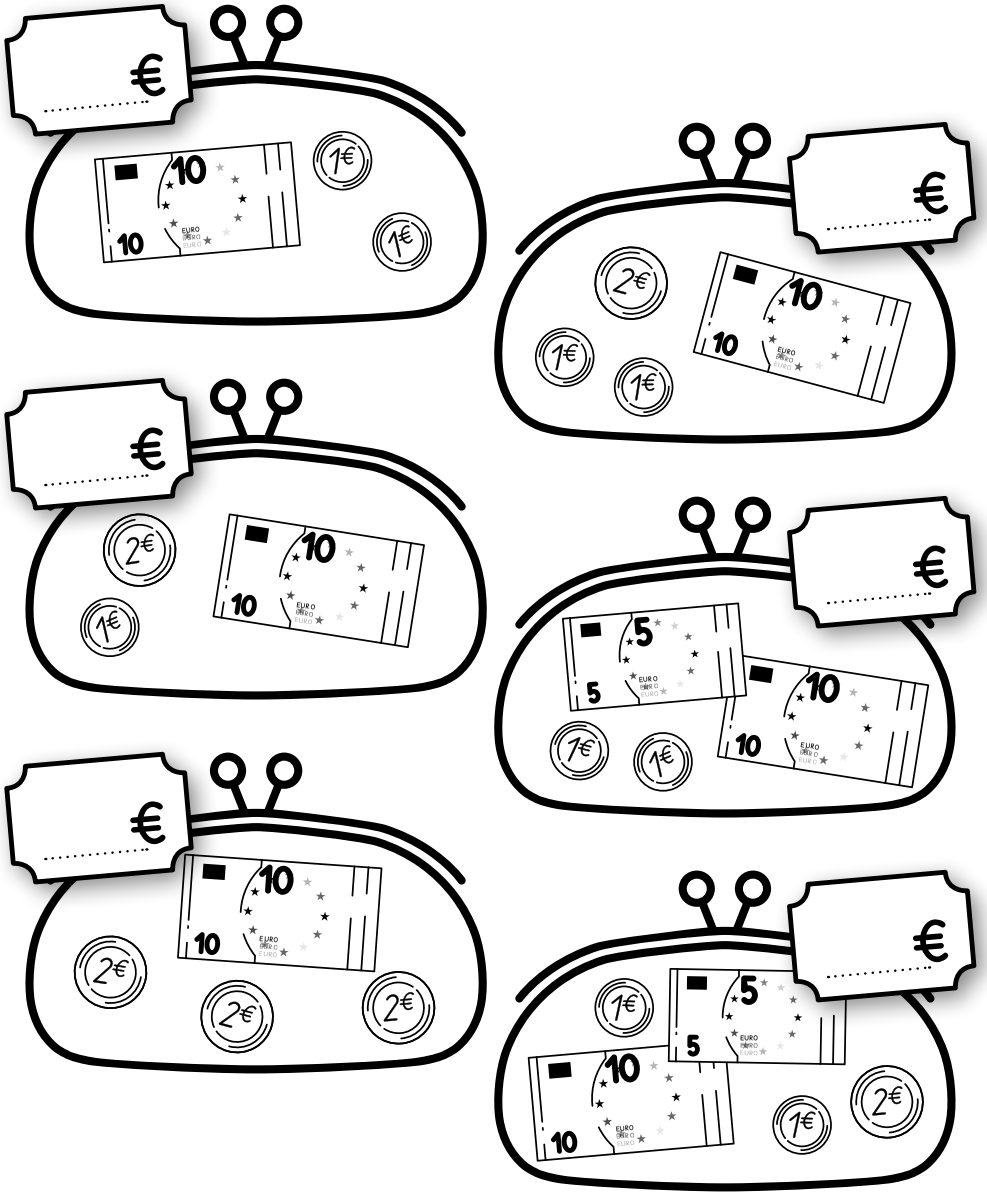

Écris la somme contenue dans chaque portemonnaie.

26B

Prénom .....

Date .....

Maths au CP
Nombres et calculs

Dessine les pièces et les billets puis calcule la somme contenue dans le portemonnaie.

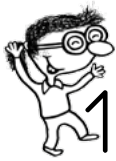

10 + 5 + 1 = 16

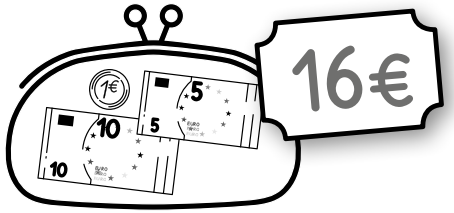

10 + 2 + 2 + 5 = ...

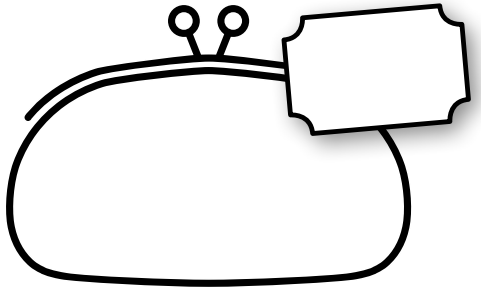

10 + 10 + 1 = ...

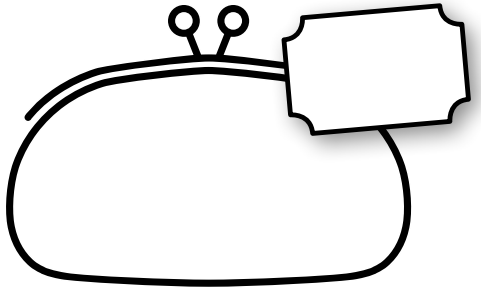

10 + 5 + 10 + 1 = ...

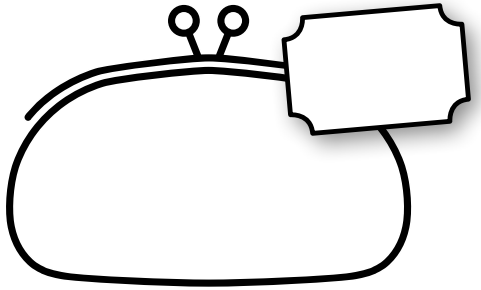

26B

Prénom .....

Date .....

Maths au CP
Nombres et calculs

Dessine les pièces et les billets puis calcule la somme contenue dans le portemonnaie.

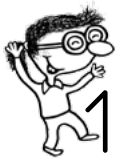

10 + 5 + 1 = 16

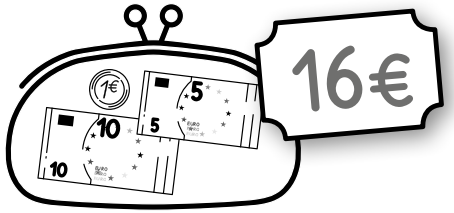

10 + 2 + 2 + 5 = ...

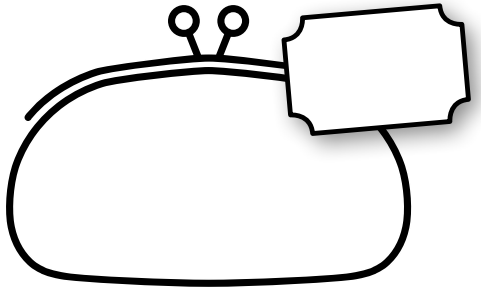

10 + 10 + 1 = ...

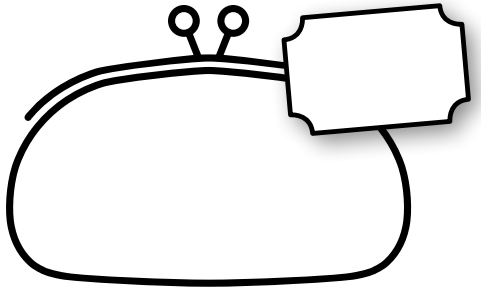

10 + 5 + 10 + 1 = ...

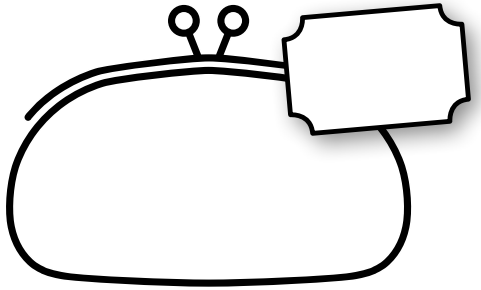

26C

Prénom .....

Date .....

Maths au CP
Nombres et calculs

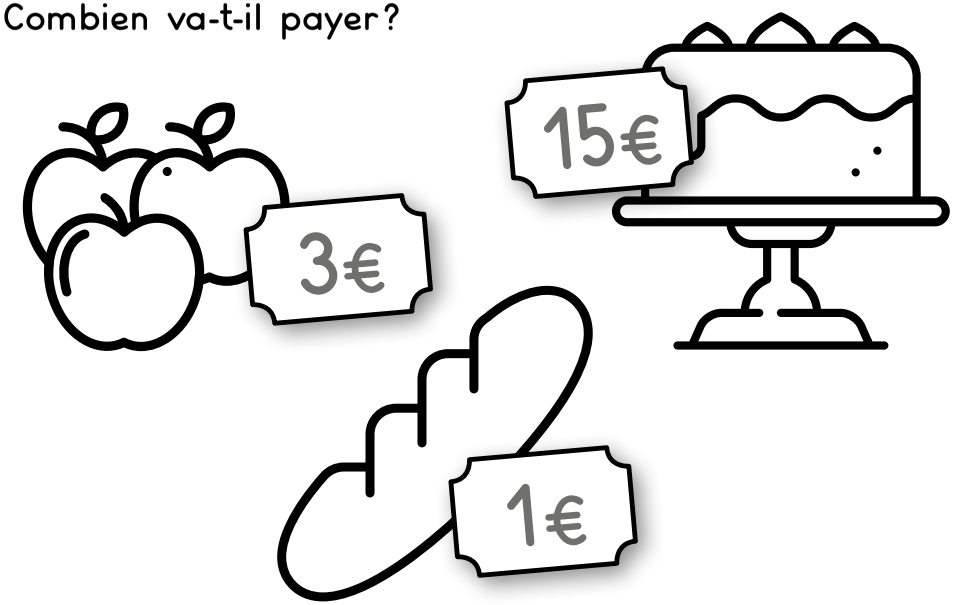

Sami fait les courses au supermarché.
Il achète des pommes, du pain et un gâteau.
Combien va-t-il payer ?

Je cherche.

Je réponds.

Sami va payer ..... euros.

26C

Prénom .....

Date .....

Maths au CP
Nombres et calculs

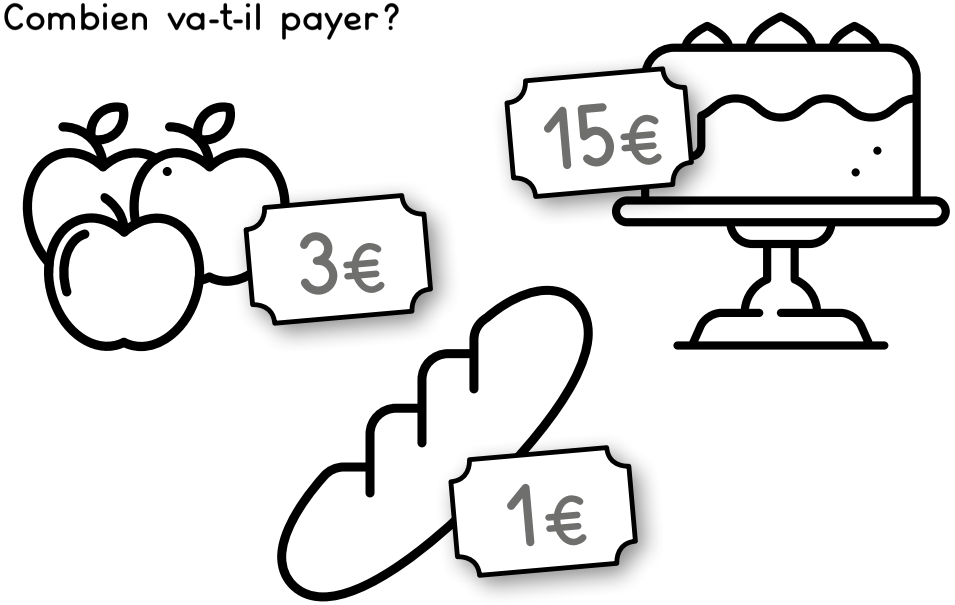

Sami fait les courses au supermarché.
Il achète des pommes, du pain et un gâteau.
Combien va-t-il payer ?

Je cherche.

Je réponds.

Sami va payer ..... euros.

26D

Prénom .....

Date .....

Maths au CP

Nombres et calculs

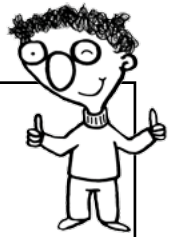

Écris la valeur sur les pièces et les billets pour obtenir les sommes demandées.

10€	5 2 2 1
18€	
15€	
7€	
20€	
19€	
21€	
25€	
23€	
27€	
29€	

26E

Prénom .....

Date .....

Maths au CP

Nombres et calculs

Je complète le tableau.

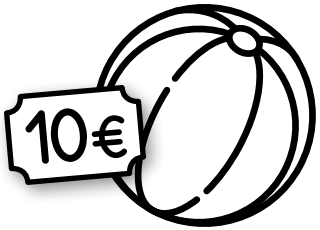

Un ballon

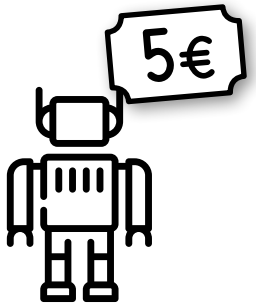

Un robot

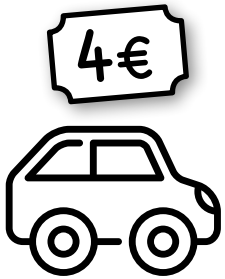

Une voiture

J'achète	Je calcule	Je paye
	.....+.....=.....	.....€
	.....+.....=.....	.....€
	....+....+....=....	.....€
	.....+.....=.....	.....€
	....+....+....=....	.....€

26E

Prénom .....

Date .....

Maths au CP

Nombres et calculs

Je complète le tableau.

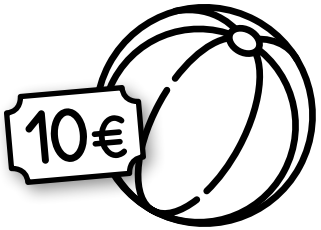

Un ballon

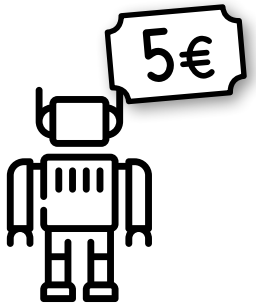

Un robot

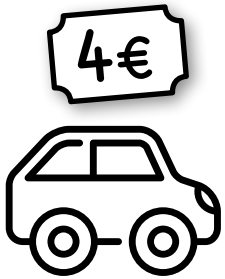

Une voiture

J'achète	Je calcule	Je paye
	.....+.....=.....	.....€
	.....+.....=.....	.....€
	....+....+....=....	.....€
	.....+.....=.....	.....€
	....+....+....=....	.....€