_____

PAIRE ou IMPAIRE

..... + ... + ... = ...

.....

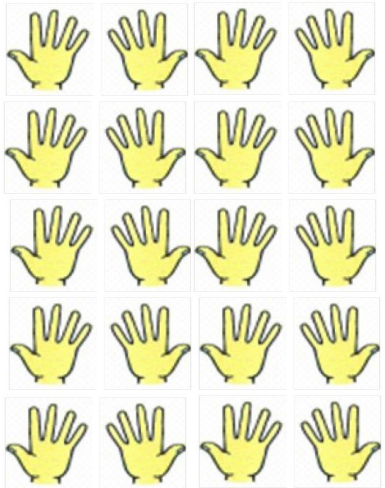

+ 1	
- 1	
+ 10	
- 10	

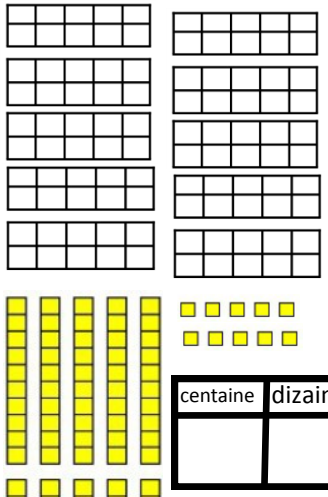

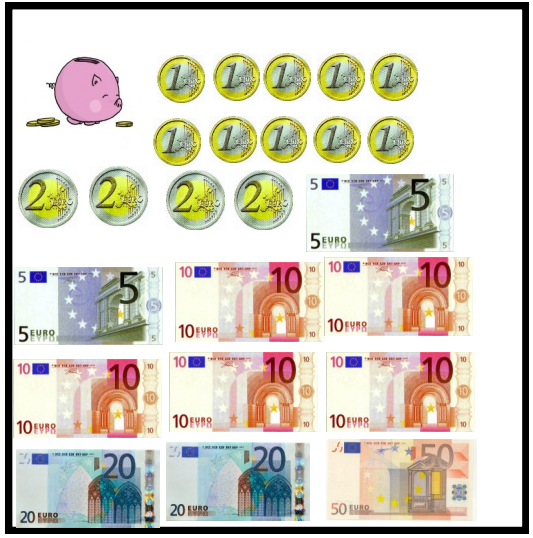

centaine	dizaine	unité

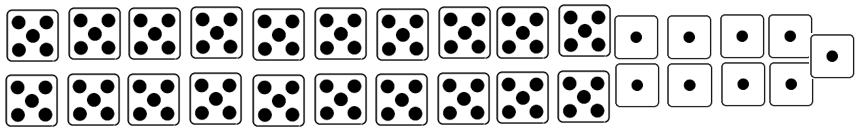

_____

PAIRE ou IMPAIRE

..... + ... + ... = ...

.....

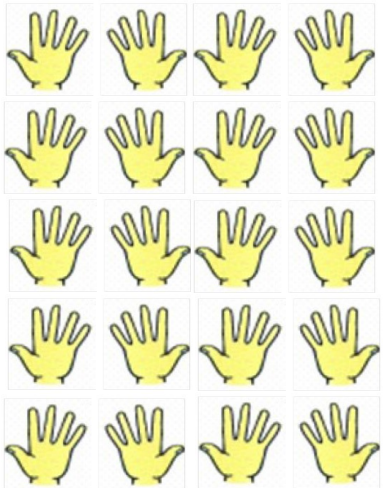

+ 1	
- 1	
+ 10	
- 10	

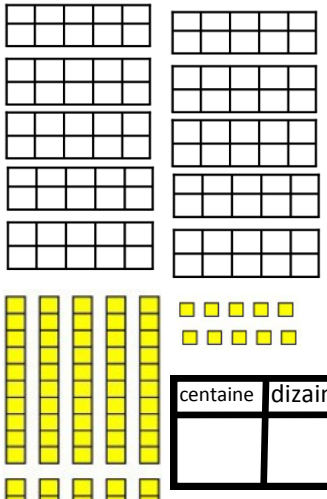

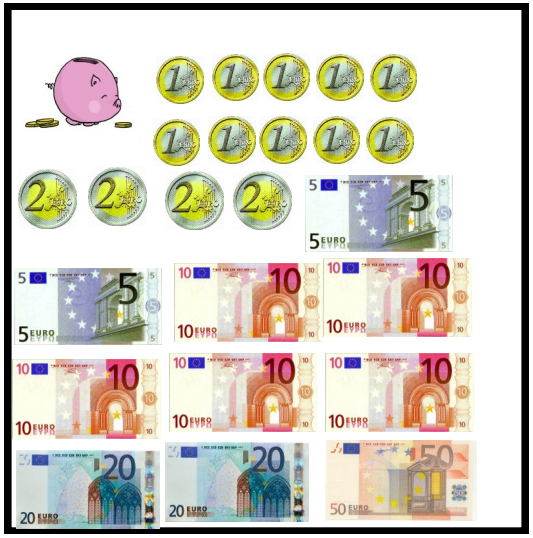

centaine	dizaine	unité

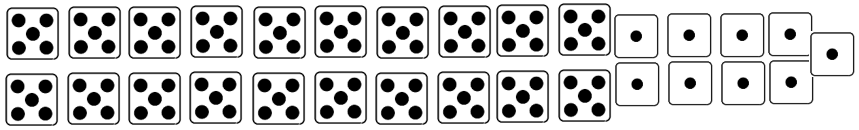