Logico
Additions des
nombres inférieurs à 6

1 + 0 =	3
3 + 0 =	6
2 + 2 =	1
2 + 0 =	4
1 + 4 =	3
2 + 1 =	2
4 + 1 =	5
5 + 1 =	5

Sanleane.fr

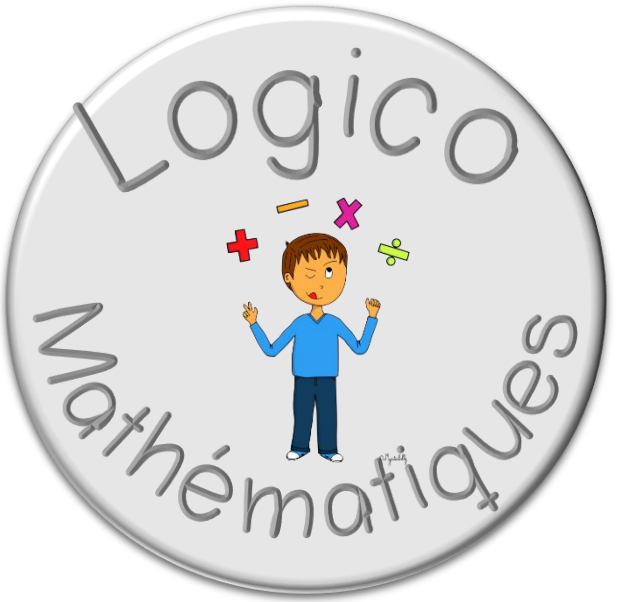

Logico
Compléments à 10

1 + . = 10	3
3 + . = 10	6
2 + . = 10	7
9 + . = 10	5
4 + . = 10	8
5 + . = 10	2
8 + . = 10	1
7 + . = 10	9

Sanleane.fr

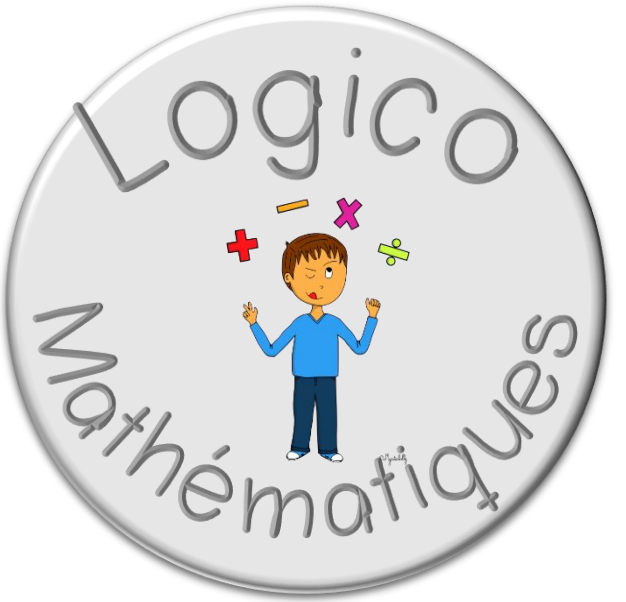

Logico
Compléments à 10

6 + . = 10	6
0 + . = 10	10
5 + . = 10	2
7 + . = 10	7
3 + . = 10	3
8 + . = 10	9
4 + . = 10	5
1 + . = 10	4

Sanleane.fr

Logico Mathématiques

Logico

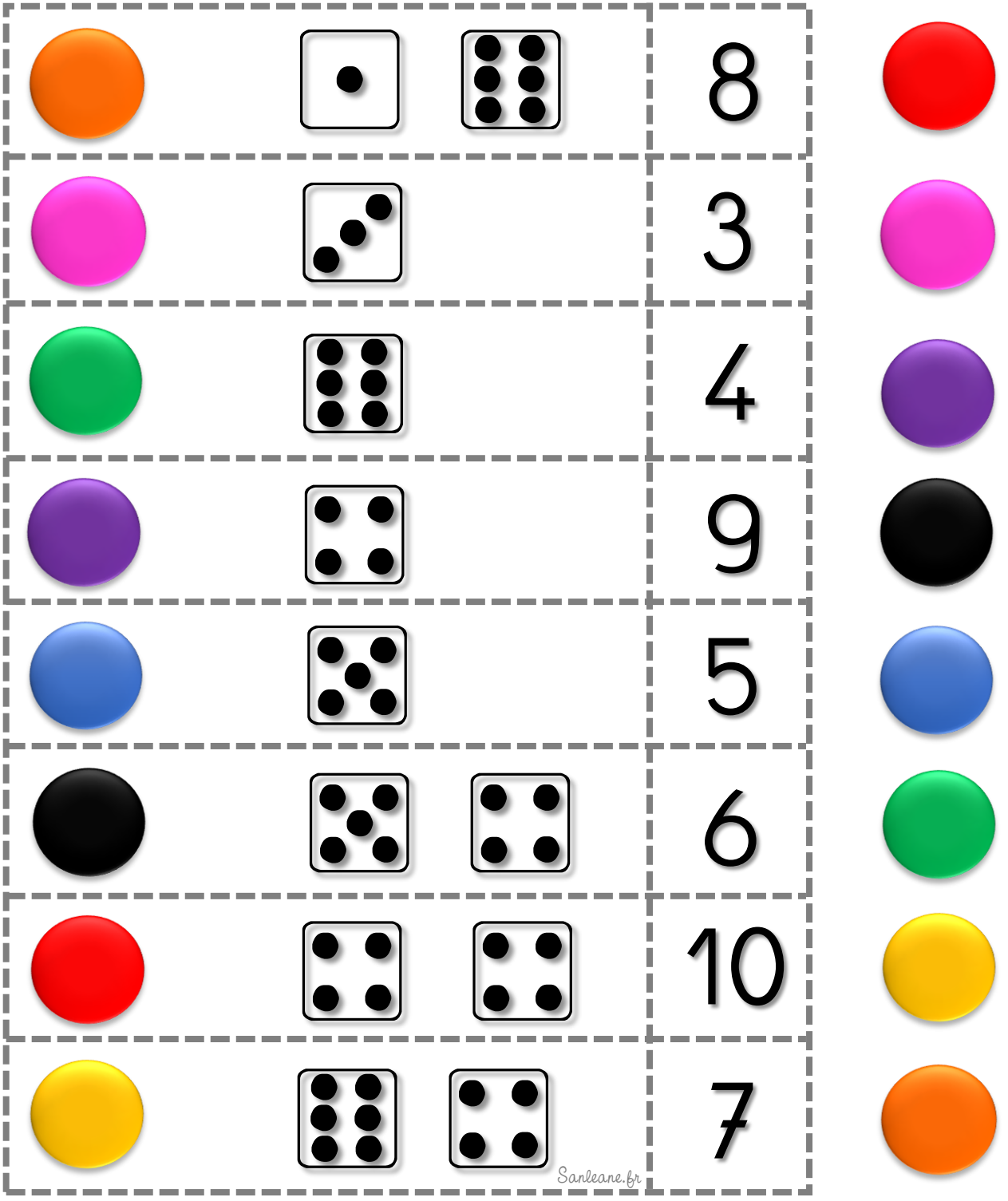

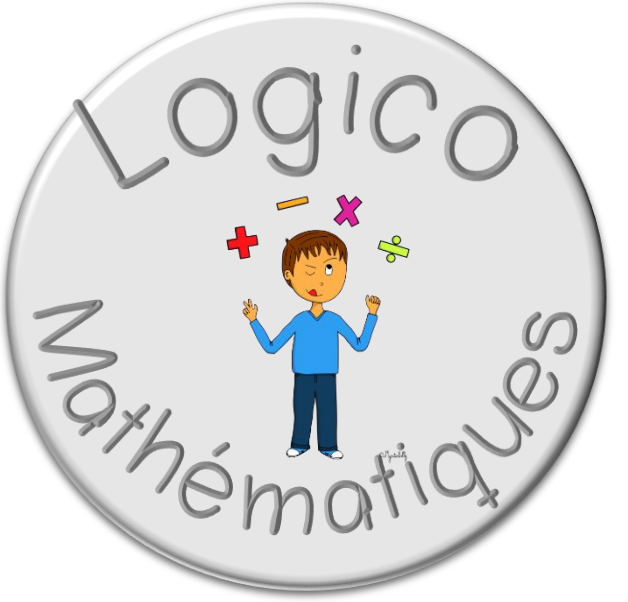

Dénombrer des quantités
inférieures à 10

Logico

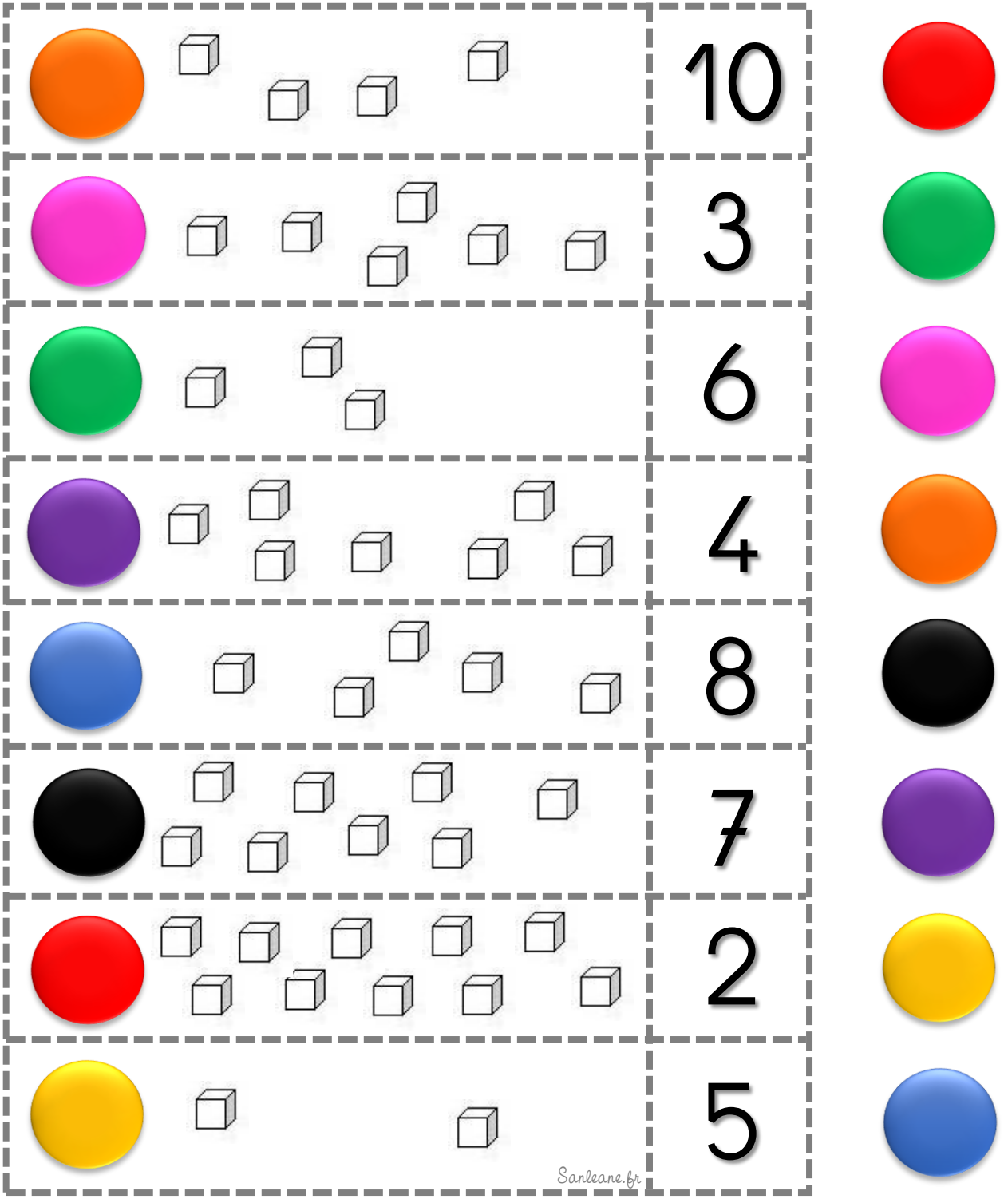

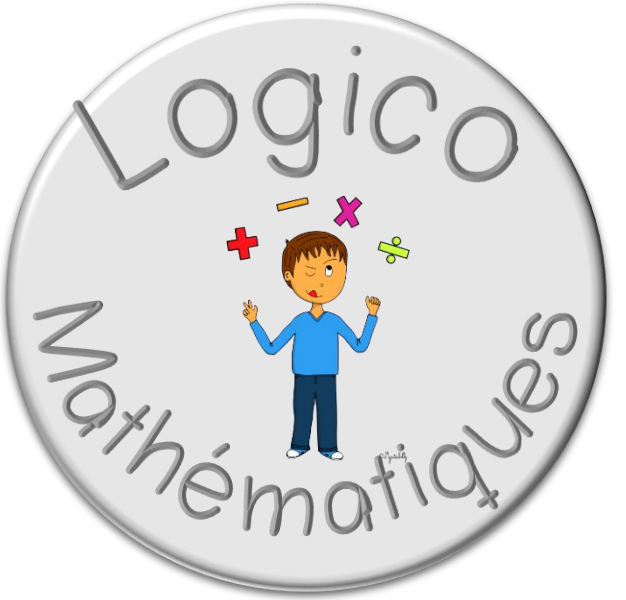

Dénombrer des quantités
inférieures à 10

Logico

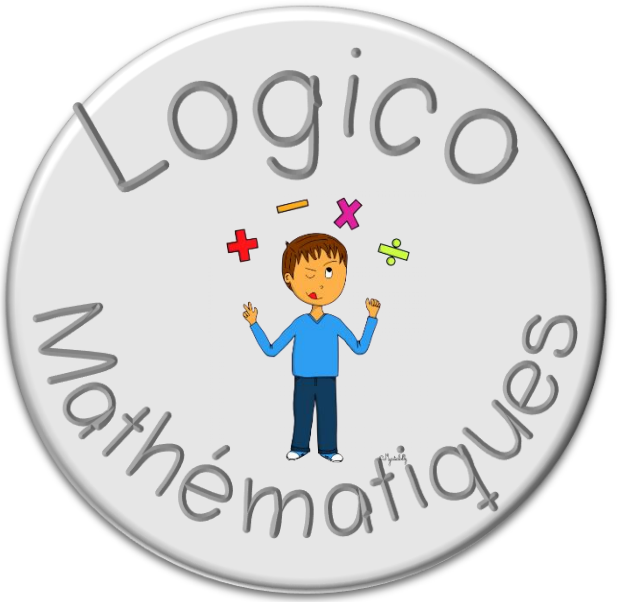

Lire les nombres inférieurs à 10

quatre	3
cinq	9
sept	4
deux	8
trois	2
huit	6
neuf	7
six	5

Sanleane.fr

Logico

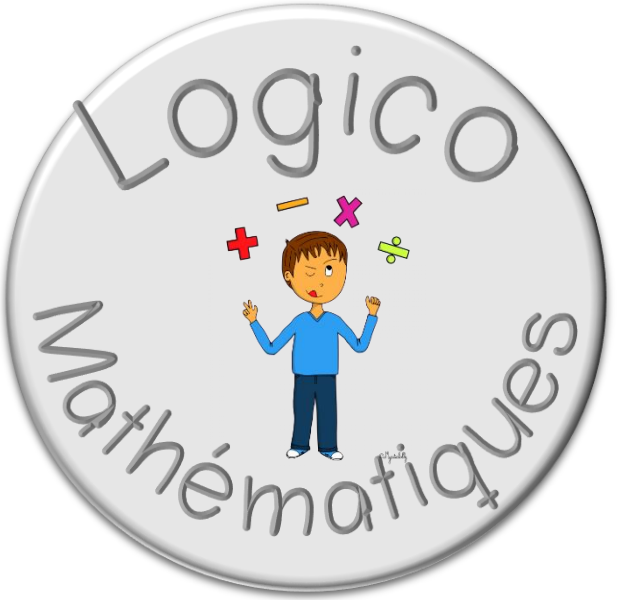

Lire les nombres

quinze	13	
onze	17	
seize	14	
dix	11	
treize	12	
douze	16	
quatorze	10	
dix-sept	15	

Sanleane.fr