CE2

NUMERATION

LE NOMBRE 1000

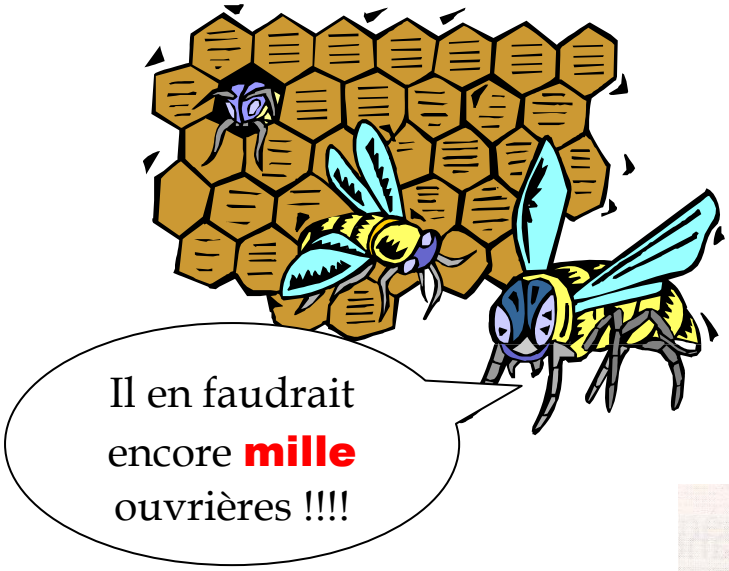

1000

MILLE

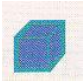

1 unité

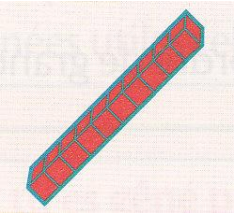

10 unités
1 dizaine

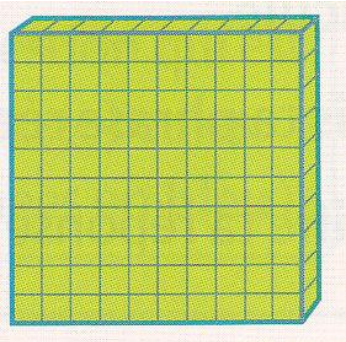

100 unités
10 dizaines
1 centaine

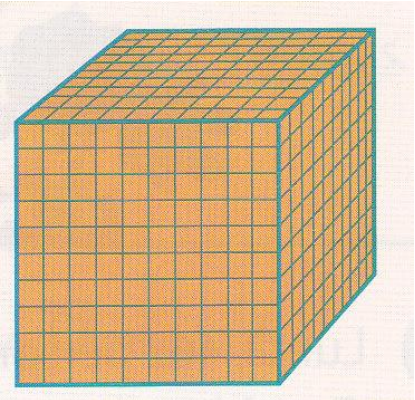

1000 unités
100 dizaines
10 centaines
1 millier

©chezdavid.eklablog.com

CE2

N 7a

Dessine ce qui manque pour faire 1000

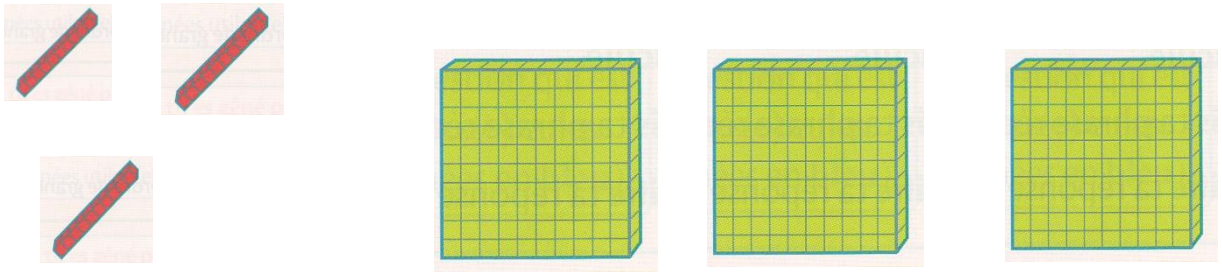

.....

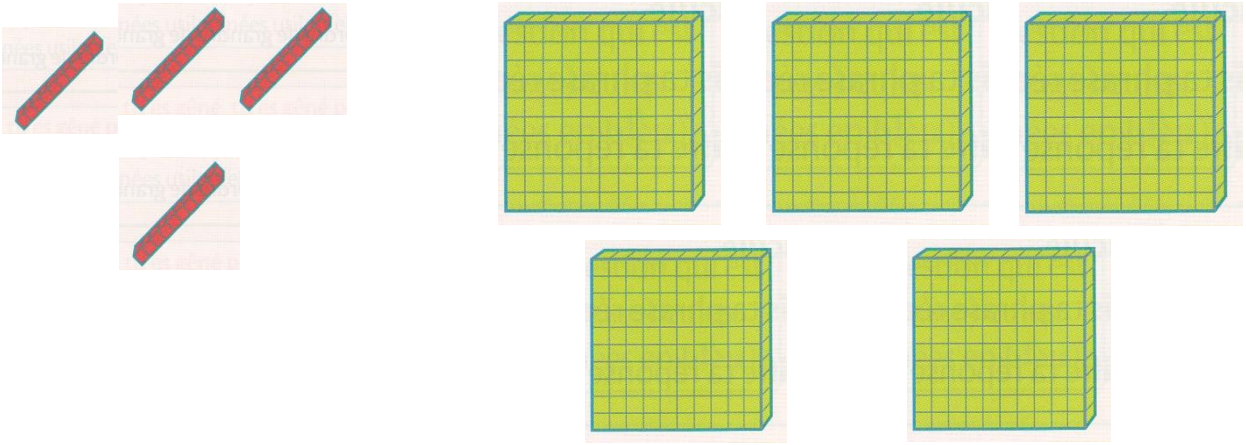

.....

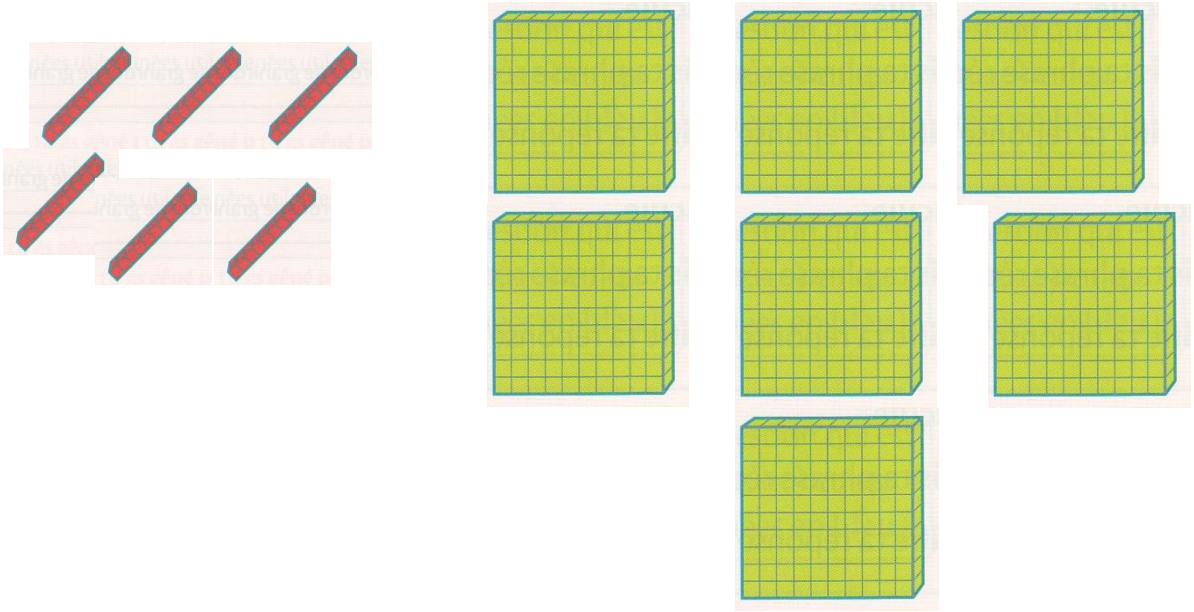

©chezdavid.eklablog.com

CE2

NUMERATION

LE NOMBRE 1000

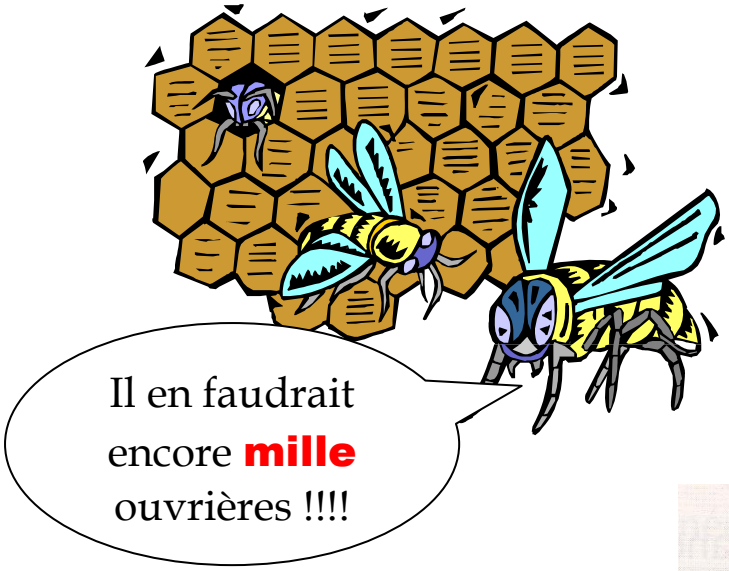

1000

MILLE

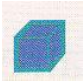

1 unité

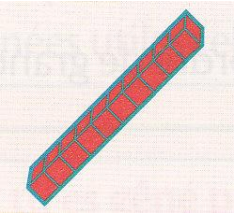

10 unités
1 dizaine

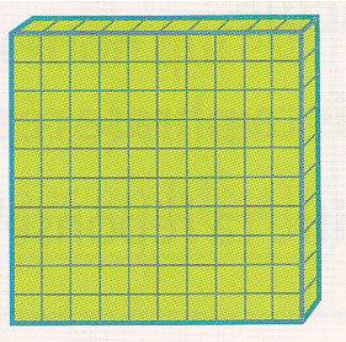

100 unités
10 dizaines
1 centaine

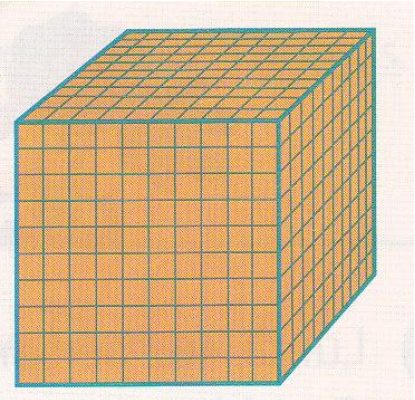

1000 unités
100 dizaines
10 centaines
1 millier

©chezdavid.eklablog.com

CE2

N 7b

Ecris ce qui manque pour faire 1000

500 + ... = 1000

800 + ... = 1000

100 + ... = 1000

890 + ... = 1000

450 + ... = 1000

740 + ... = 1000

©chezdavid.eklablog.com