Drawing the Time

Name: _____ **Date:** _____

Draw the hands of each clock to show the correct time.

(1)

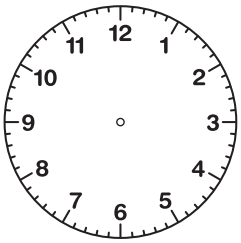

The time is 3:20.

(2)

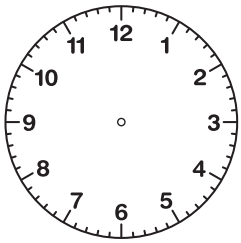

The time is 9:44.

(3)

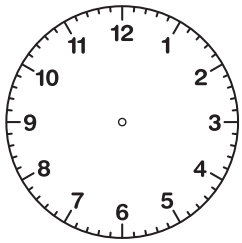

The time is 9:57.

(4)

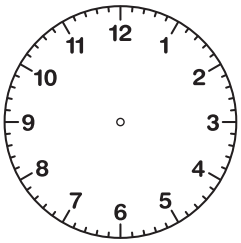

The time is 8:22.

(5)

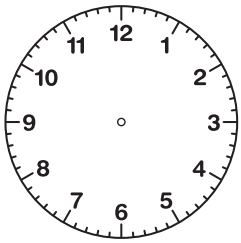

The time is 9:00.

(6)

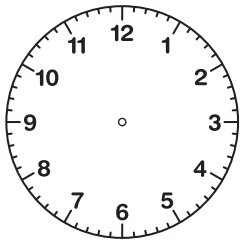

The time is 11:46.

(7)

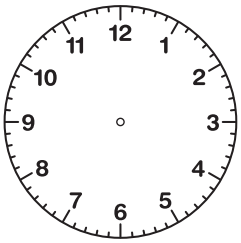

The time is 8:54.

(8)

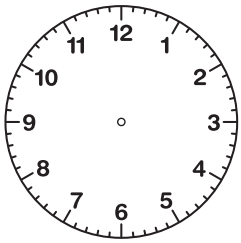

The time is 10:48.

(9)

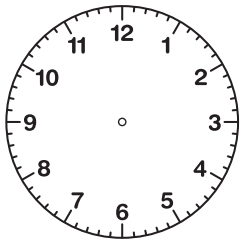

The time is 2:10.

(10)

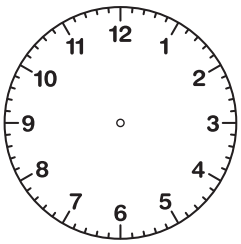

The time is 8:58.

(11)

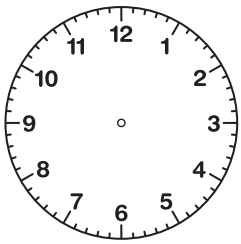

The time is 7:31.

(12)

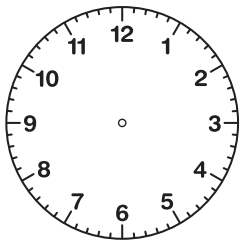

The time is 2:01.

Copyright ©2020 WorksheetWorks.com

Drawing the Time
ANSWER KEY

Draw the hands of each clock to show the correct time.

(1)

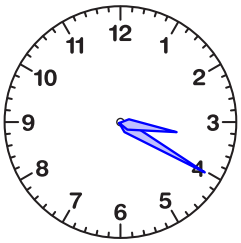

The time is 3:20.

(2)

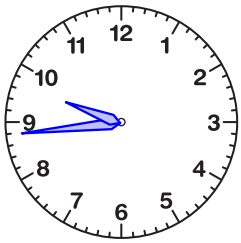

The time is 9:44.

(3)

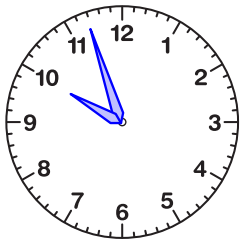

The time is 9:57.

(4)

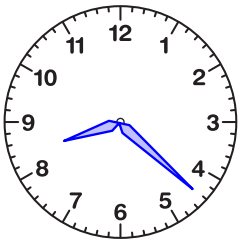

The time is 8:22.

(5)

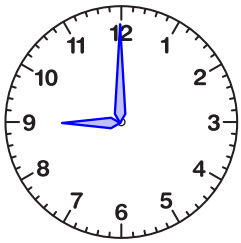

The time is 9:00.

(6)

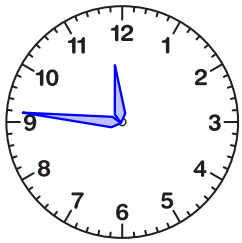

The time is 11:46.

(7)

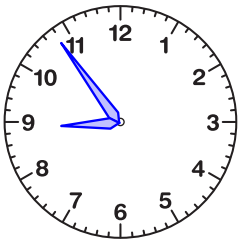

The time is 8:54.

(8)

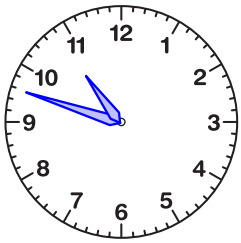

The time is 10:48.

(9)

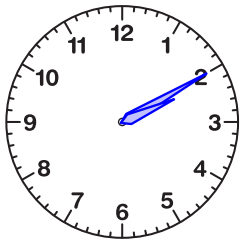

The time is 2:10.

(10)

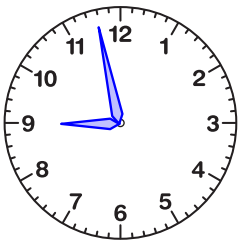

The time is 8:58.

(11)

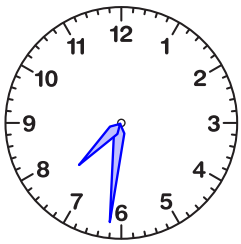

The time is 7:31.

(12)

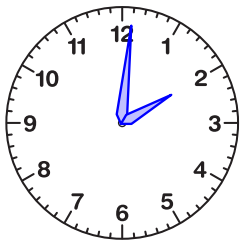

The time is 2:01.

Copyright ©2020 WorksheetWorks.com