Les moutons en fuite !

Décomposition des nombres de 6 à 9

Les moutons du fermier ont disparu dans la forêt.
Sur chaque carte, il est indiqué le nombre total de moutons.
A toi de trouver combien de moutons sont cachés dans la forêt.
Place une pince sur le bon nombre.

Téléchargé gratuitement sur www.maitresseautableau.eklablog.com

www.maitresseautableau.eklablog.com

6

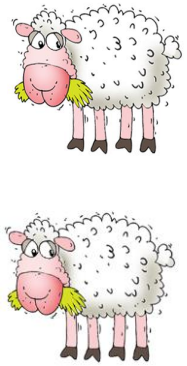

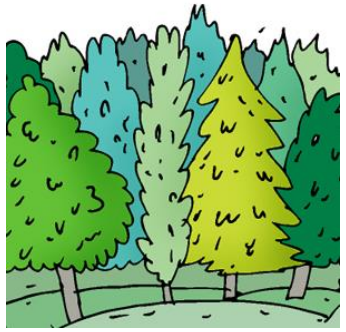

0	2	4	5

www.maitresseautableau.eklablog.com

6

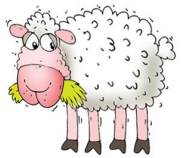

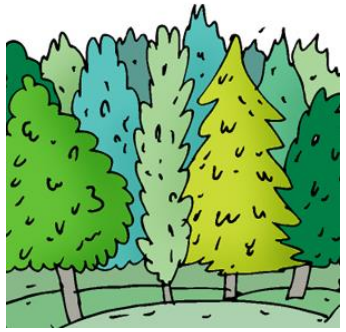

1	3	5	6

www.maitresseautableau.eklablog.com

6

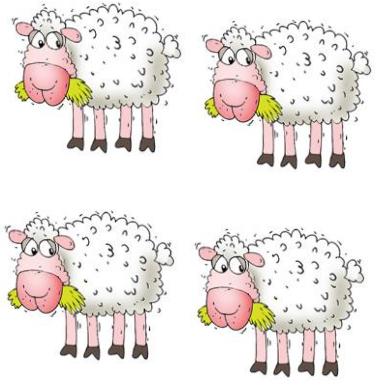

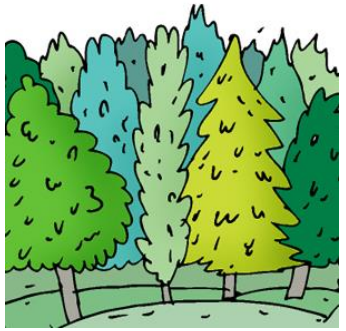

0	1	2	3

www.maitresseautableau.eklablog.com

6

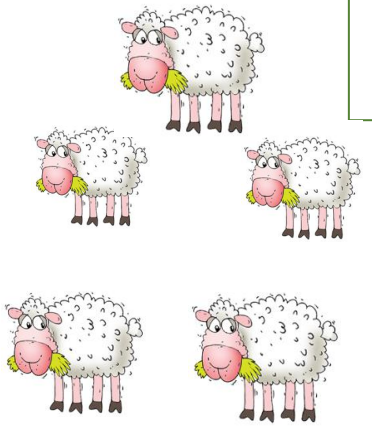

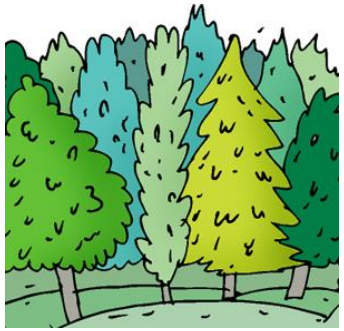

0	1	2	3

www.maitresseautableau.eklablog.com

6

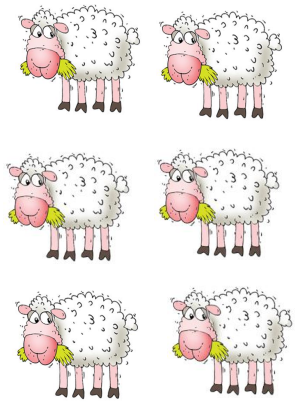

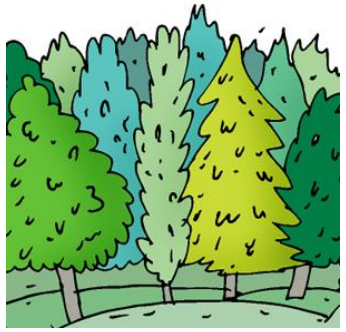

0	2	4	5

www.maitresseautableau.eklablog.com

6

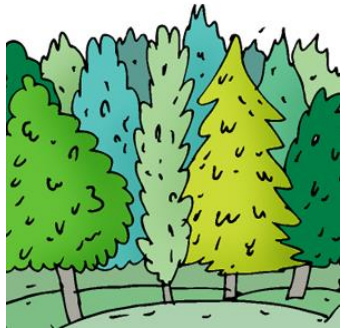

1	3	5	6

www.maitresseautableau.eklablog.com

6

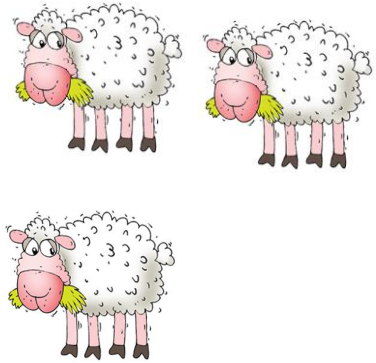

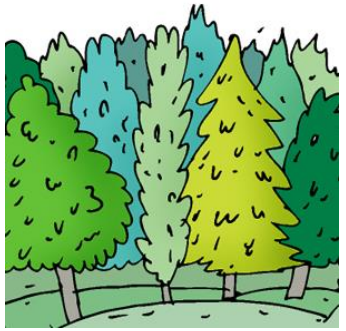

0	1	2	3

www.maitresseautableau.eklablog.com

7

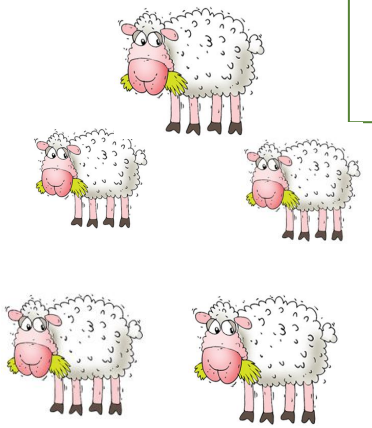

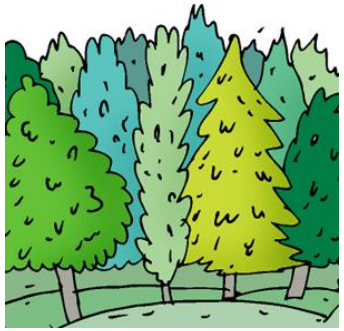

0	1	2	3

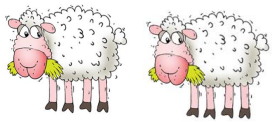

7

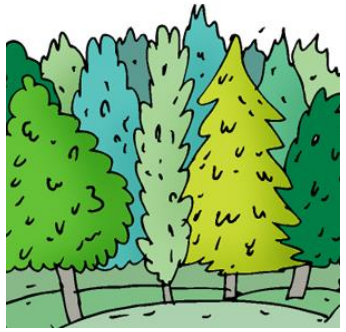

www.maitresseautableau.eklablog.com

0	2	4	5

7

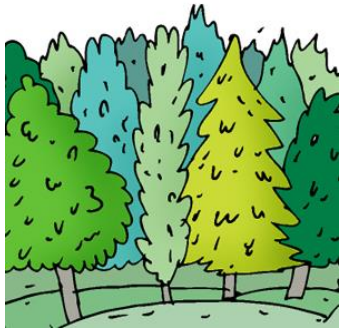

www.maitresseautableau.eklablog.com

0	3	5	7

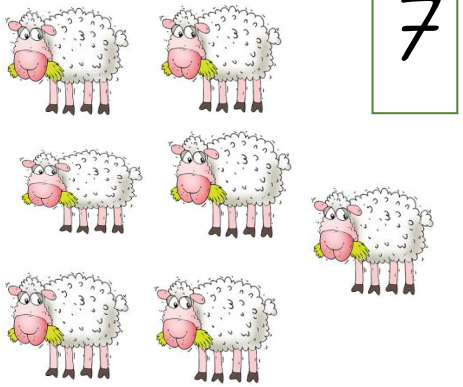

7

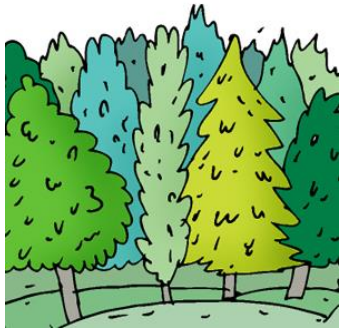

www.maitresseautableau.eklablog.com

0	1	2	3

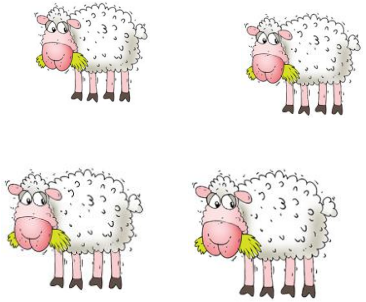

7

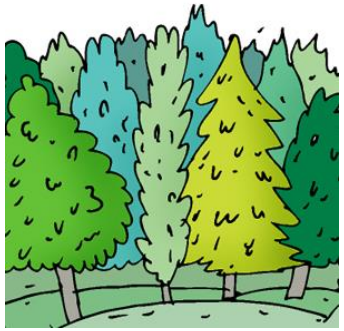

www.maitresseautableau.eklablog.com

0	1	2	3

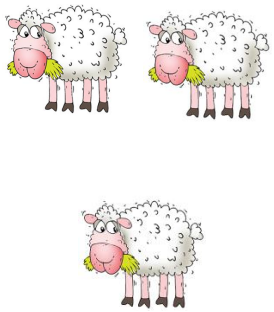

7

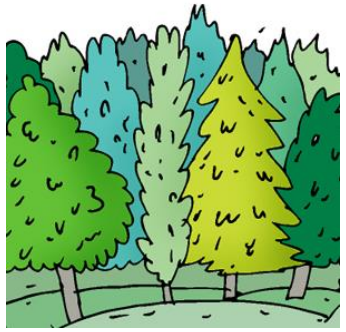

www.maitresseautableau.eklablog.com

0	2	4	5

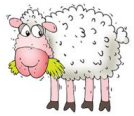

7

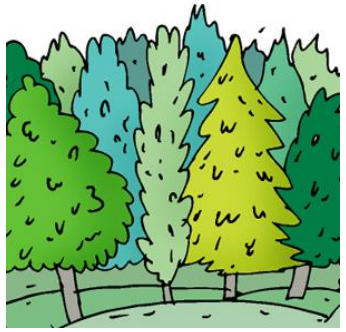

www.maitresseautableau.eklablog.com

3	5	6	7

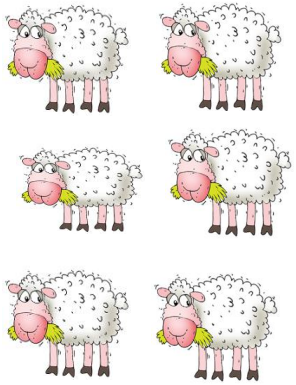

7

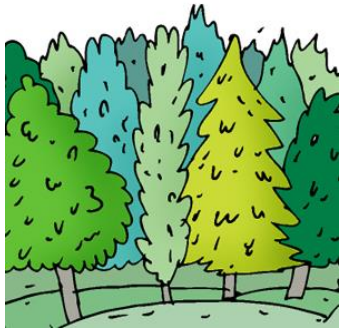

www.maitresseautableau.eklablog.com

0	1	2	3

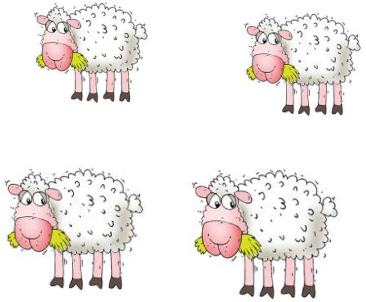

8

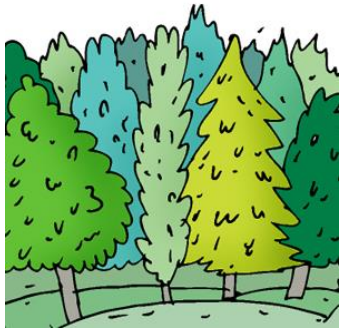

www.maitresseautableau.eklablog.com

0	2	3	4

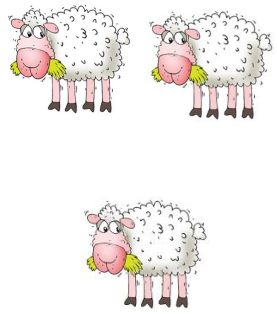

8

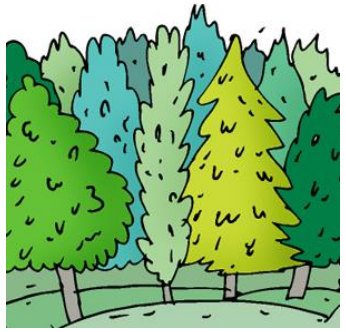

www.maitresseautableau.eklablog.com

0	2	4	5

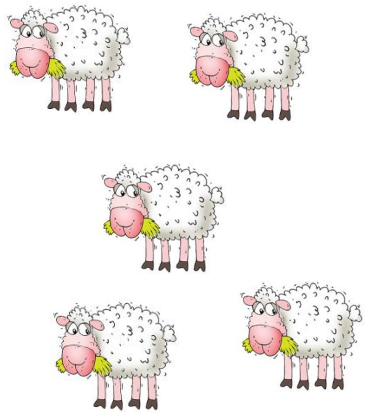

8

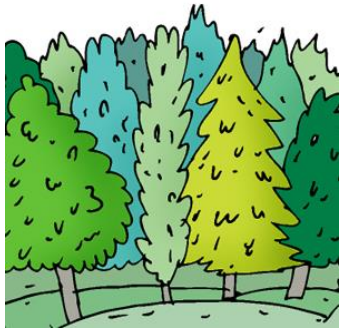

www.maitresseautableau.eklablog.com

3	5	6	7

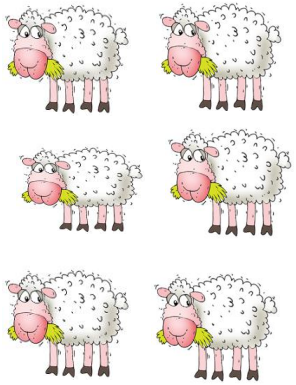

8

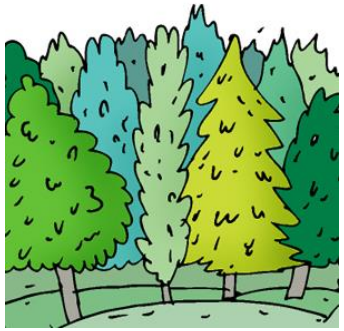

www.maitresseautableau.eklablog.com

0	1	2	3

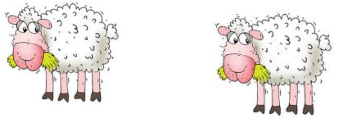

8

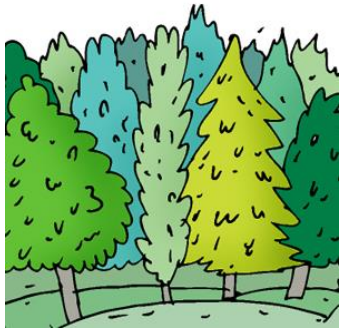

www.maitresseautableau.eklablog.com

2	4	6	8

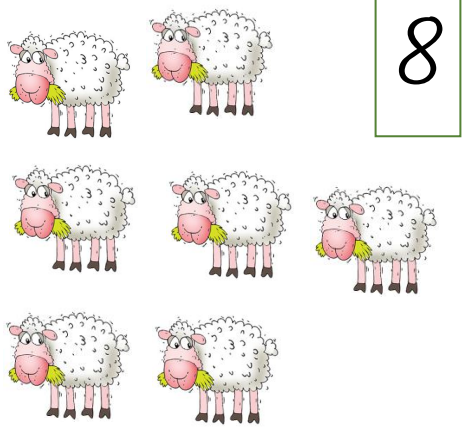

8

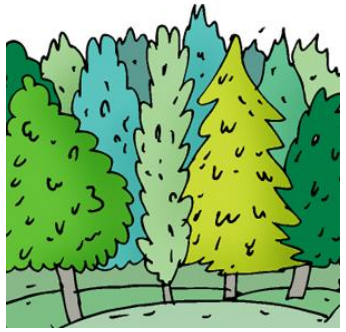

www.maitresseautableau.eklablog.com

0	1	7	8

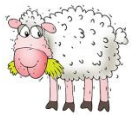

8

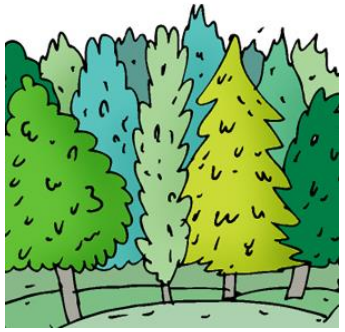

www.maitresseautableau.eklablog.com

8	5	6	7

8

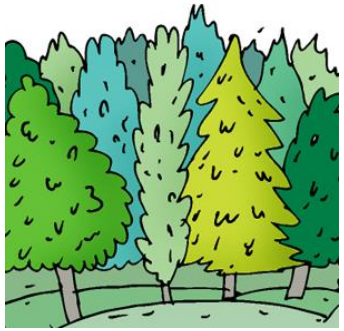

www.maitresseautableau.eklablog.com

0	5	7	8

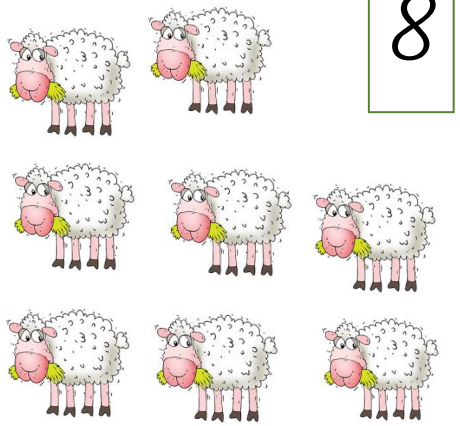

8

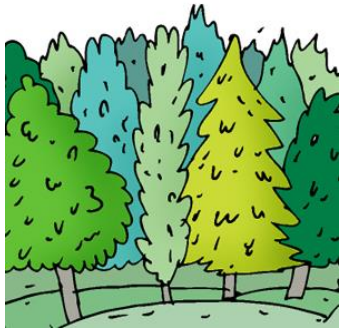

www.maitresseautableau.eklablog.com

0	4	6	8

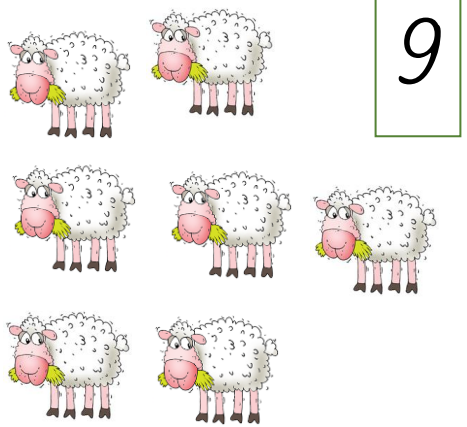

9

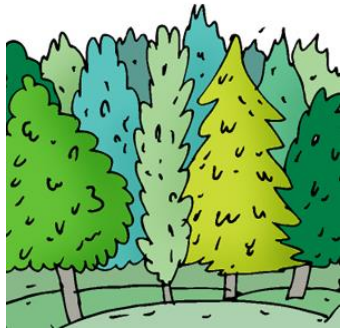

www.maitresseautableau.eklablog.com

0	8	7	8

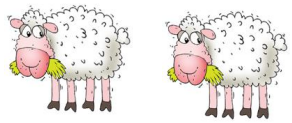

9

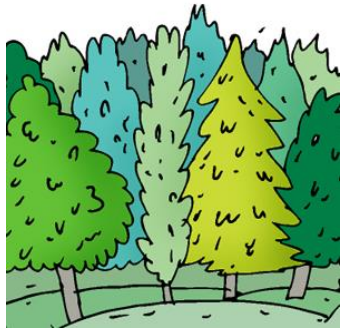

www.maitresseautableau.eklablog.com

8	5	6	7

9

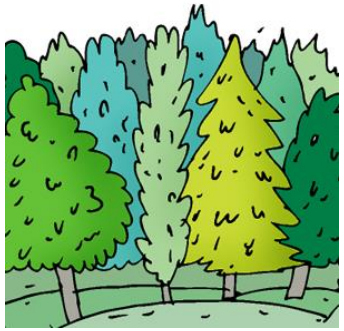

www.maitresseautableau.eklablog.com

0	8	9	7

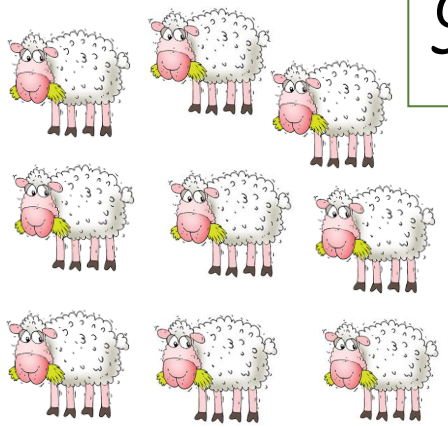

9

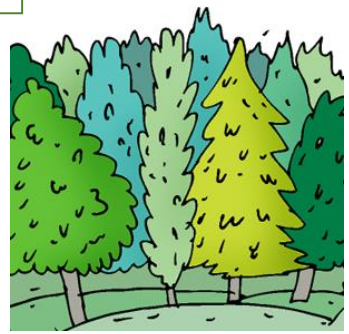

www.maitresseautableau.eklablog.com

0	4	6	8

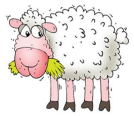

9

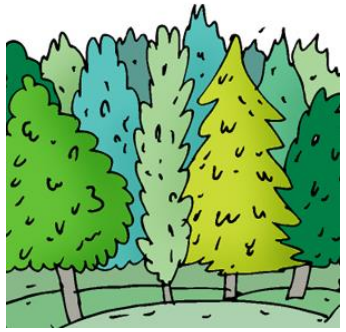

www.maitresseautableau.eklablog.com

1	9	7	8

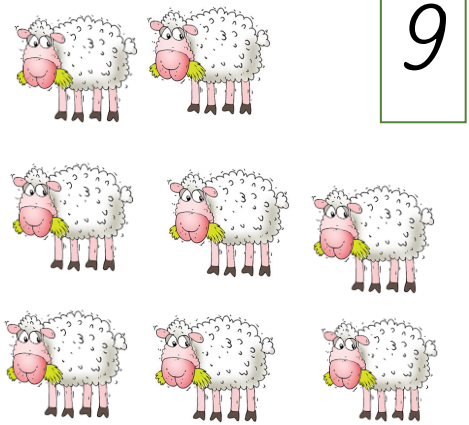

9

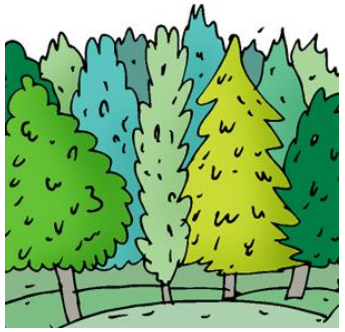

www.maitresseautableau.eklablog.com

0	1	8	9

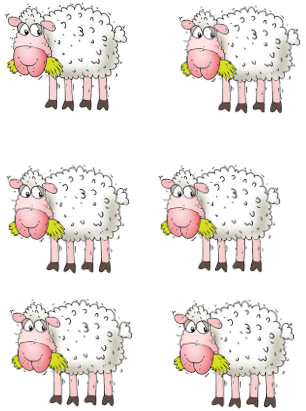

9

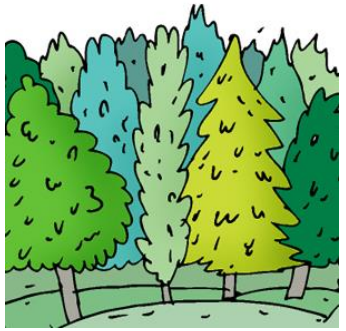

www.maitresseautableau.eklablog.com

3	5	7	8

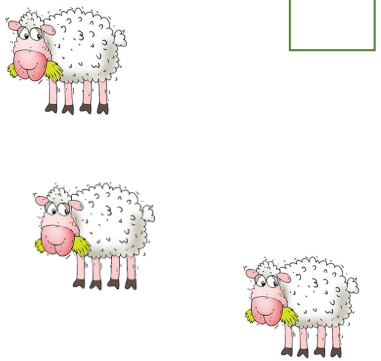

9

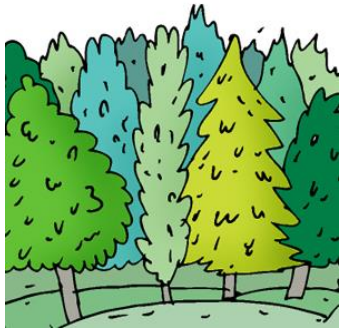

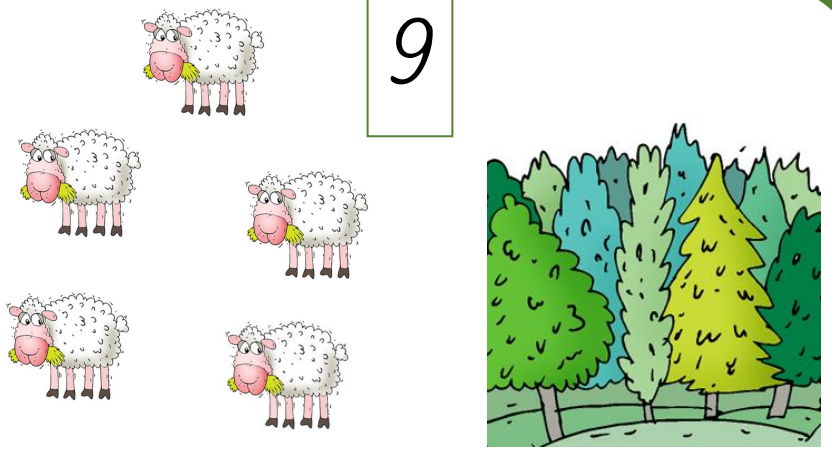

www.maitresseautableau.eklablog.com

3	4	6	9

9

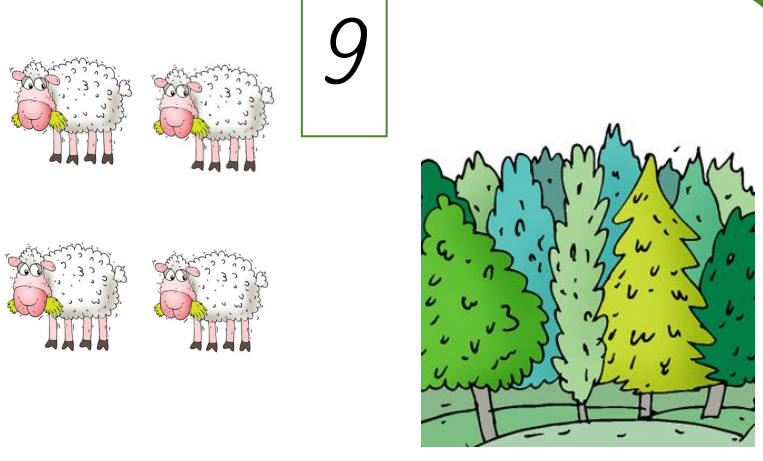

www.maitresseautableau.eklablog.com

0	4	5	9

9
www.maitresseautableau.eklablog.com

0	1	8	5

Pour la manipulation

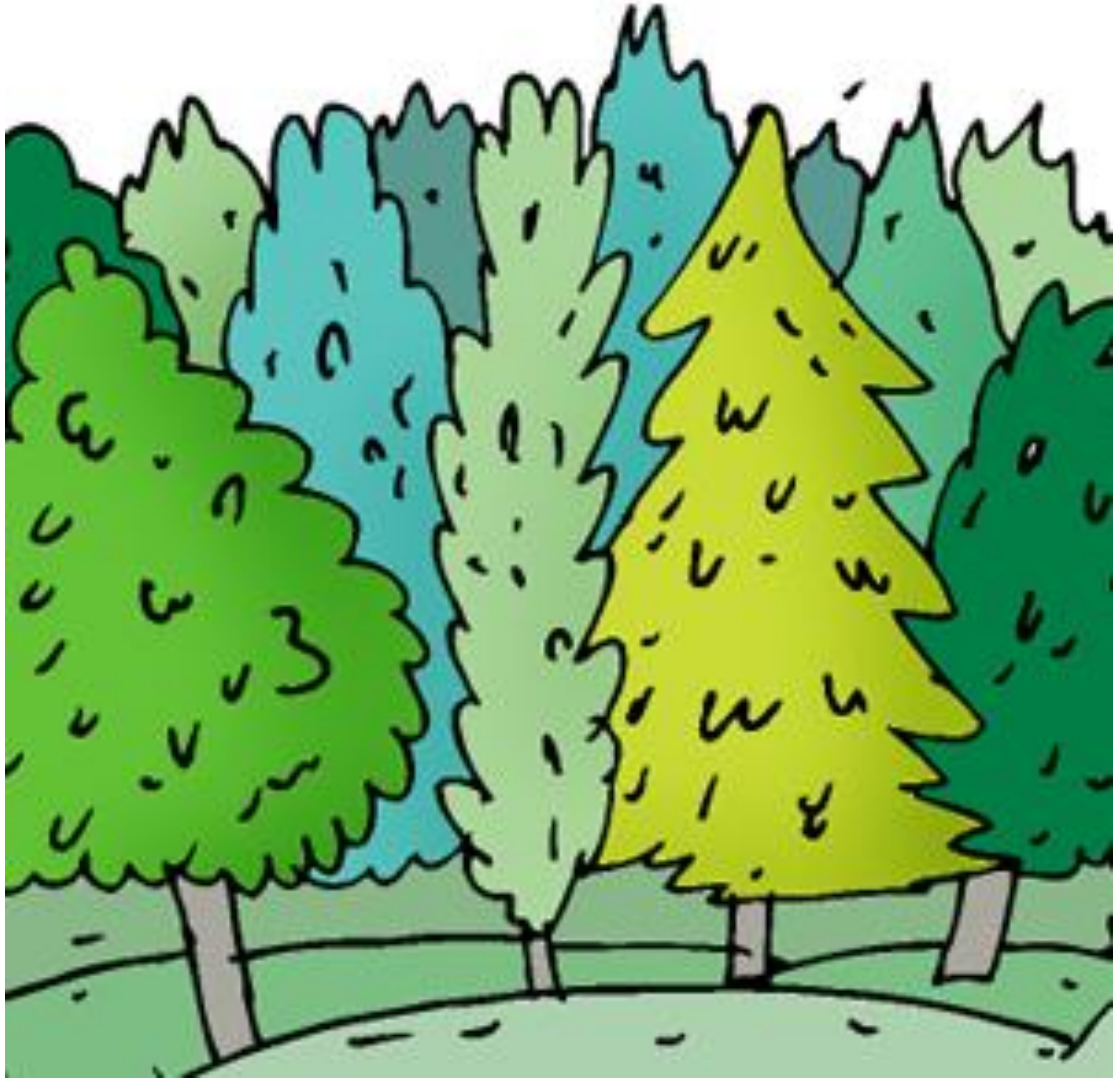

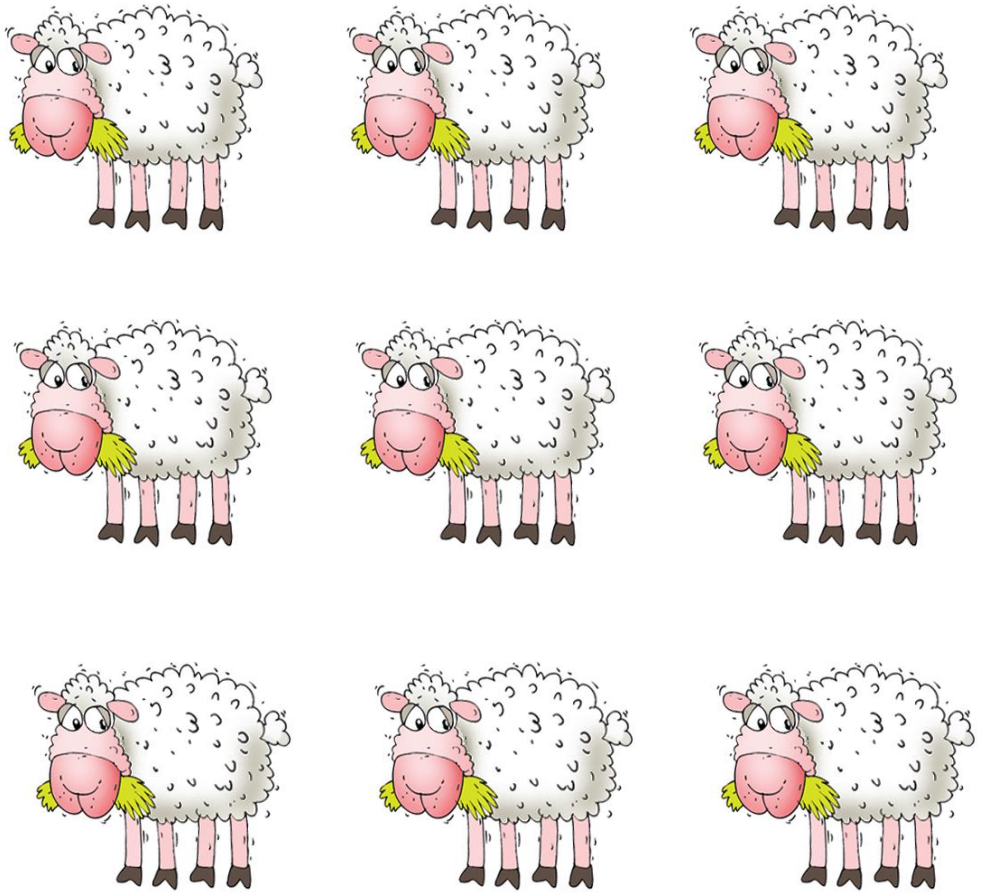

Téléchargé gratuitement sur www.maitresseautableau.eklablog.com