Prénom : _____

Je connais les nombres jusqu'à 100

Dossier 2

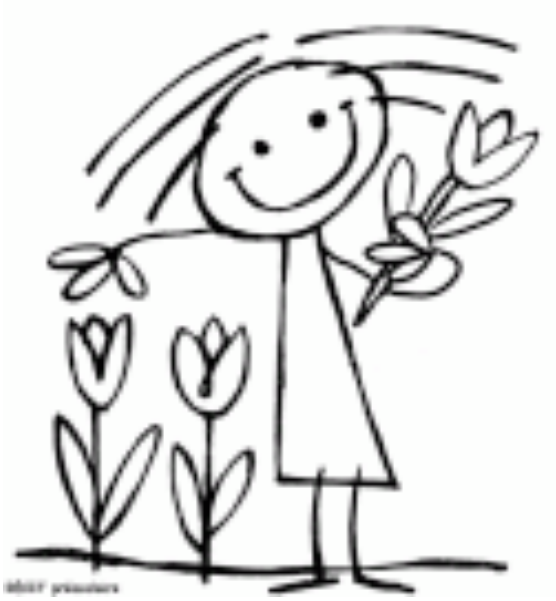

Dans chaque rangée, les places de parc portent des numéros qui se suivent.

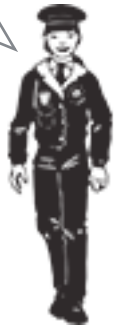

Mais certains numéros se sont effacés!

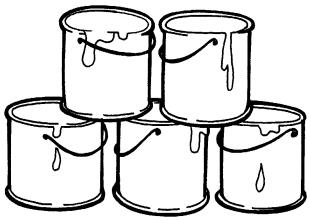

Aide le peintre à les reconstituer, en écrivant sur les places libres les numéros qui conviennent!

32	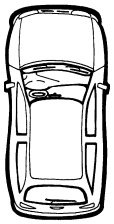			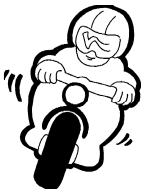		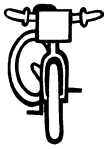	
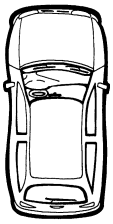		26	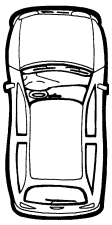		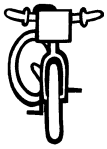		

		18		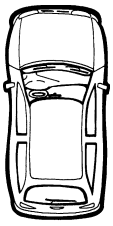	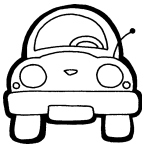	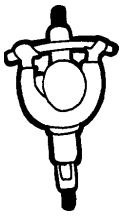	

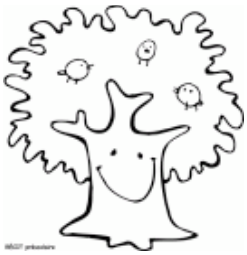

Complète

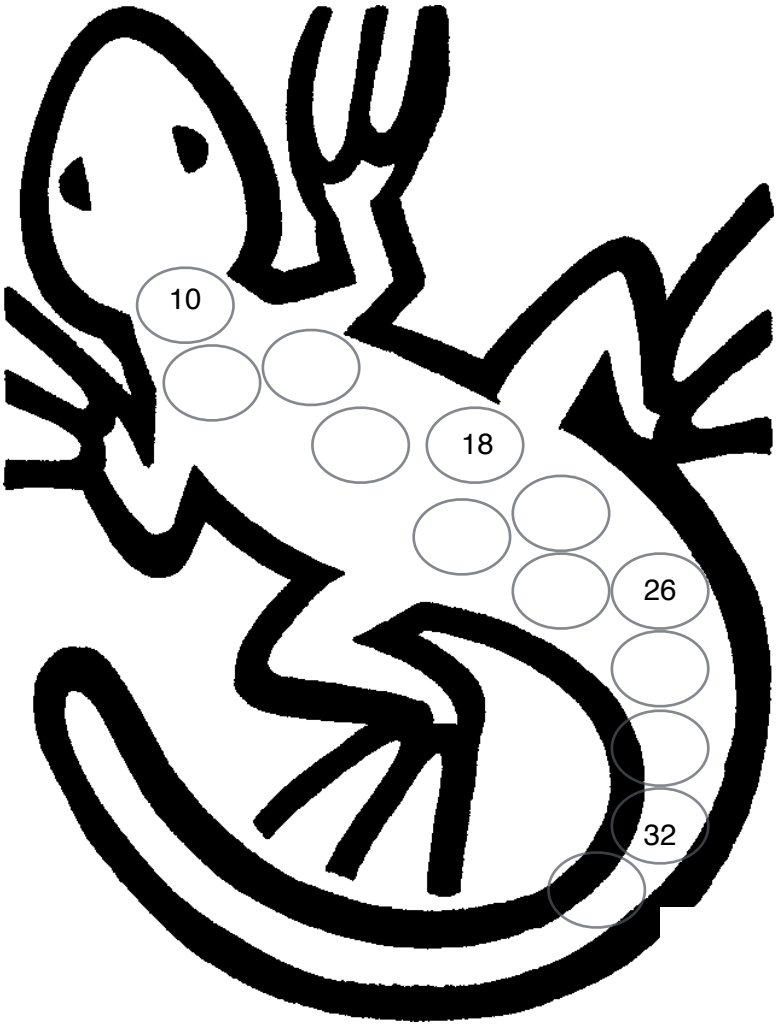

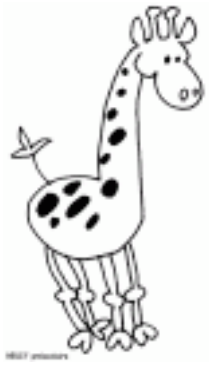

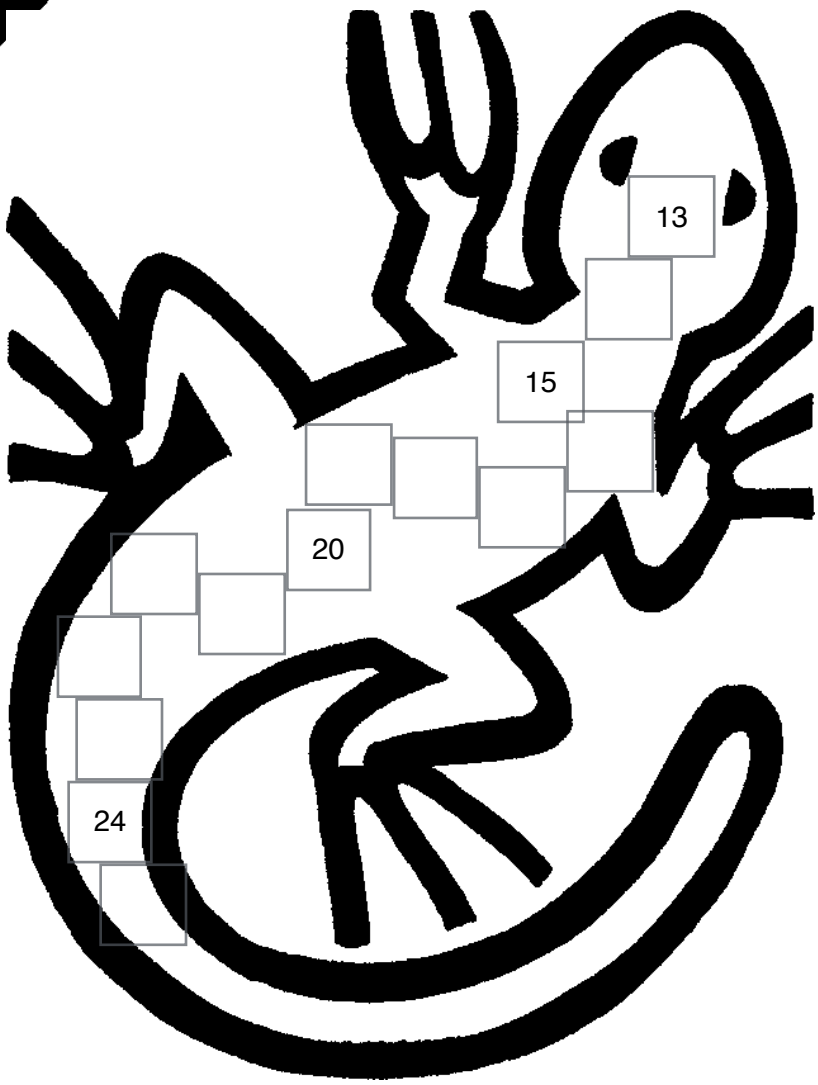

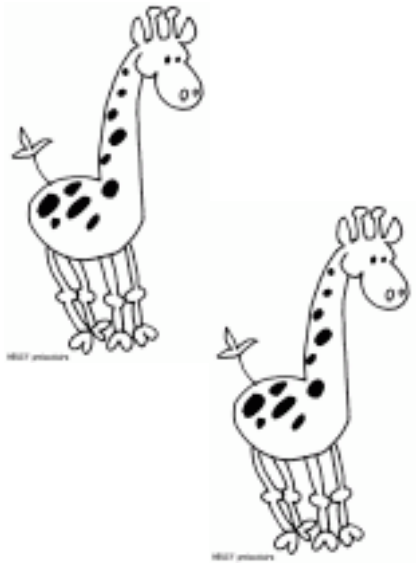

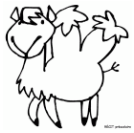

Lis les mots et entoure le nombre qui correspond.

vingt et un	11	21	31
trente-huit	38	36	83
quarante-trois	34	43	44
trente-trois	30	33	13
huitante	80	81	40
cinquante et un	50	51	15
quarante-huit	40	84	48
huitante-quatre	48	84	80
cent	100	10	1000
trente et un	91	81	31
vingt-six	62	16	26
dix-huit	81	48	18

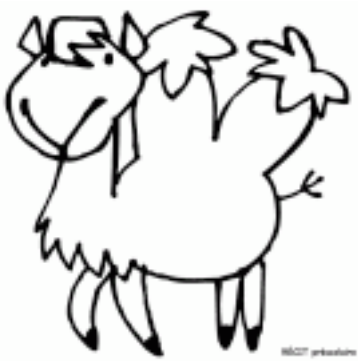

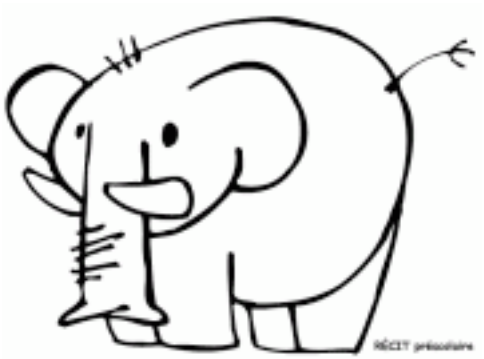

Complète les différentes séries.

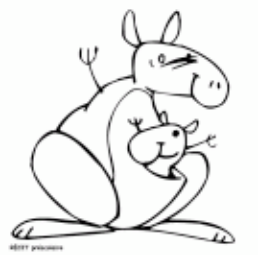

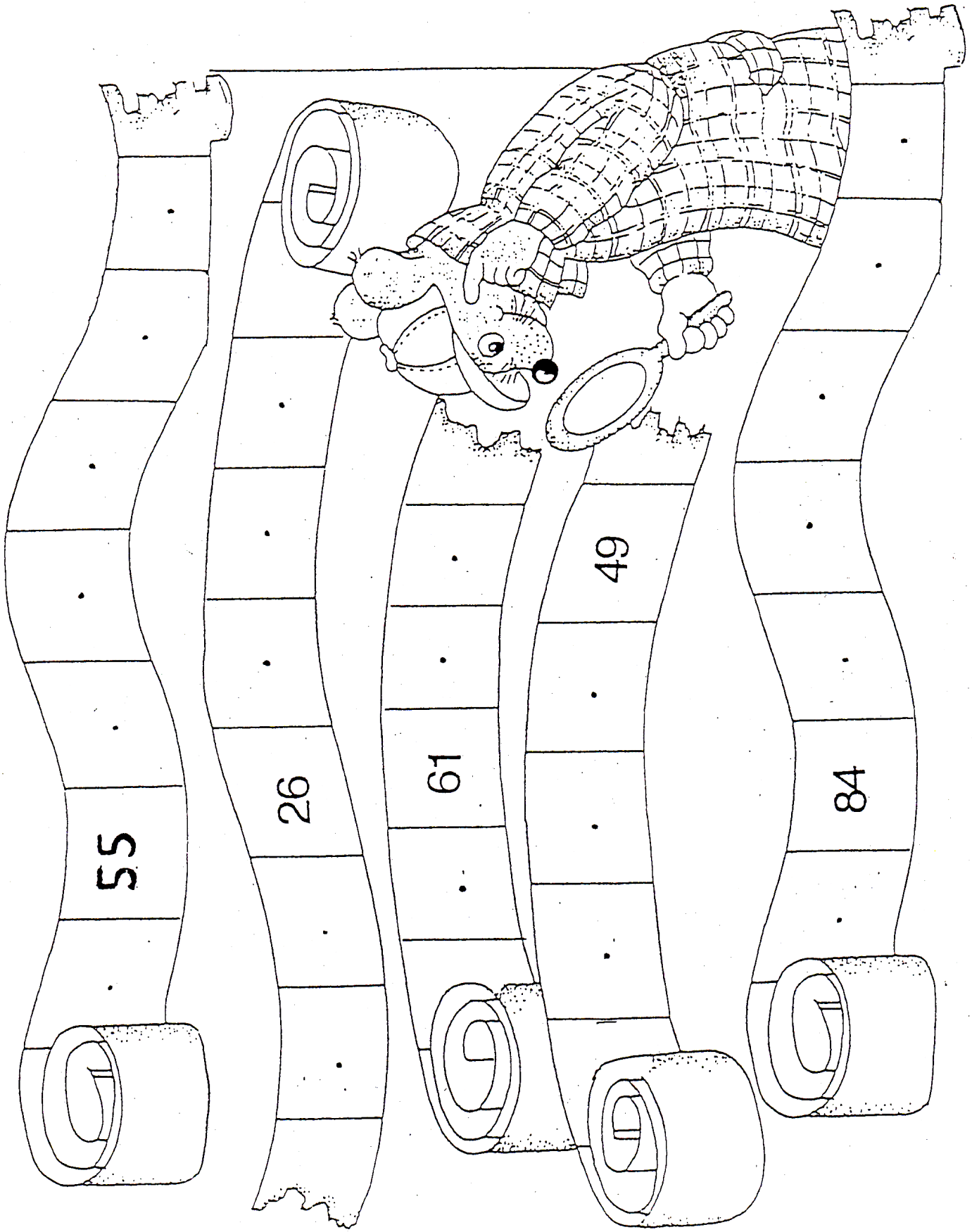

Complète

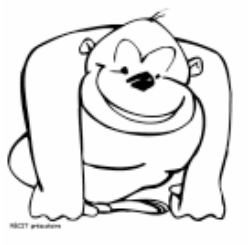

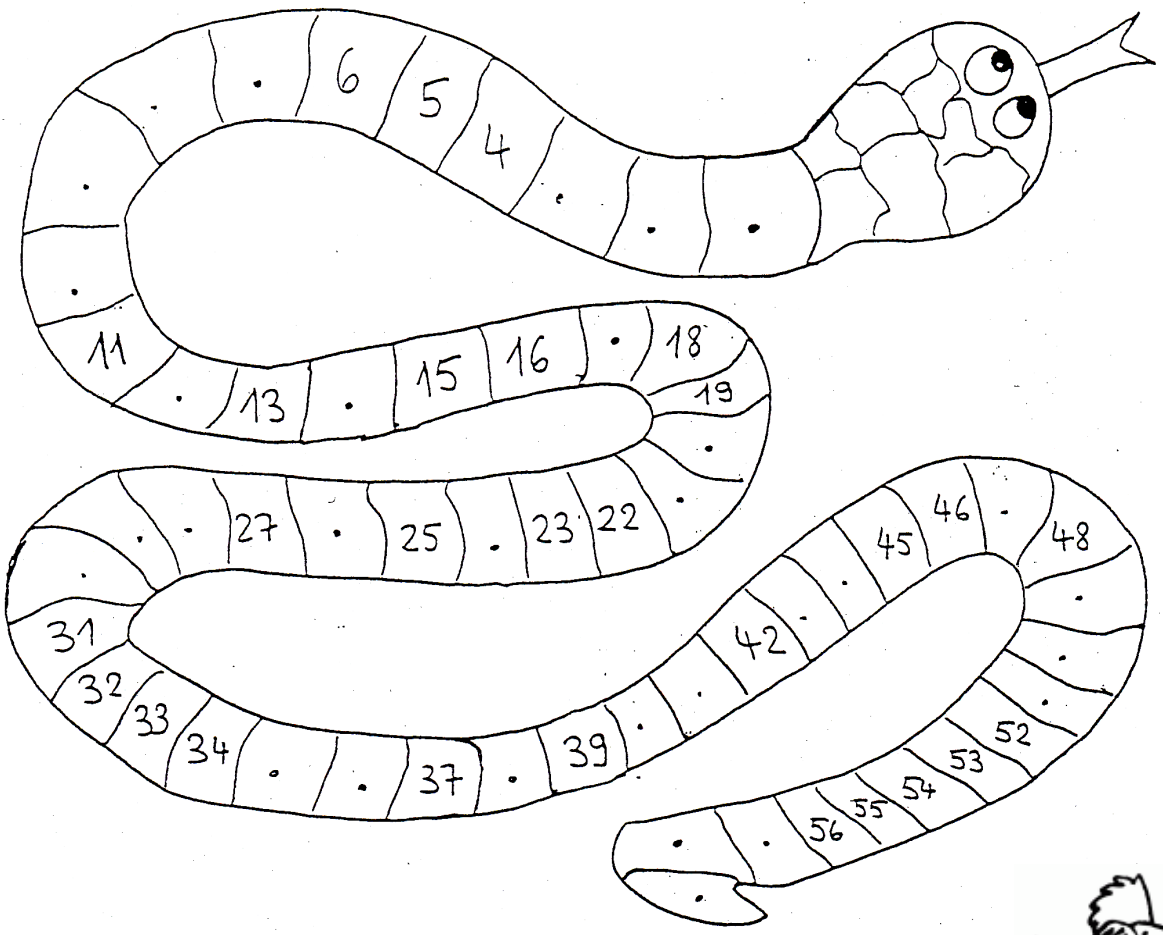

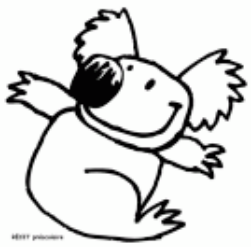

Ecris le nombre qui vient avant et celui qui vient après.

_____ 60 _____	_____ 78 _____	_____ 40 _____
_____ 69 _____	_____ 99 _____	_____ 93 _____
_____ 64 _____	_____ 86 _____	_____ 80 _____