G.S.

Evaluation début d'année

DDM- Approche des quantités et des nombres

Prénom :

Date :

http://abcfacile.eklablog.fr

Exercice 1

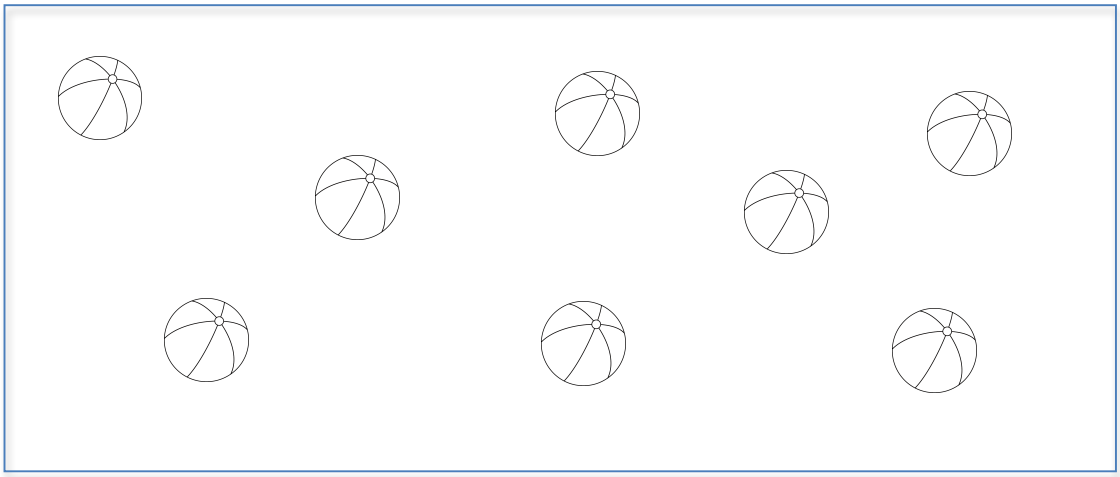

: Entoure 3 ballons :

Exercice 2 : Dessine 4 ronds dans le rectangle :

Exercice 3 :

1	6	8	2	4	0	7	3	5

Entoure le chiffre 5.
Mets une croix sous le chiffre 7.

Exercice 4 : Entoure la quantité demandée :

4	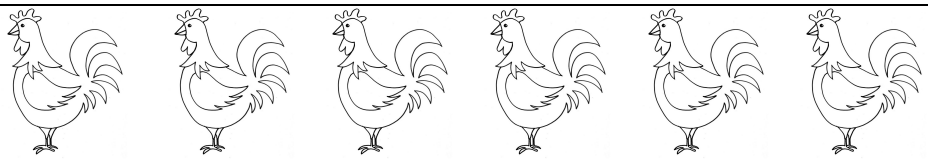
6	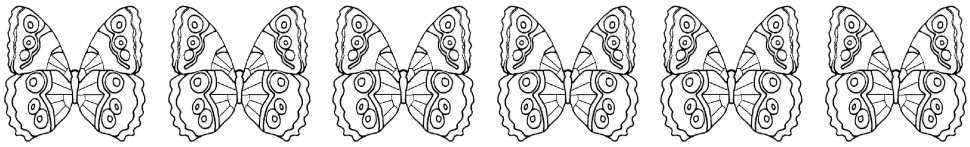
3	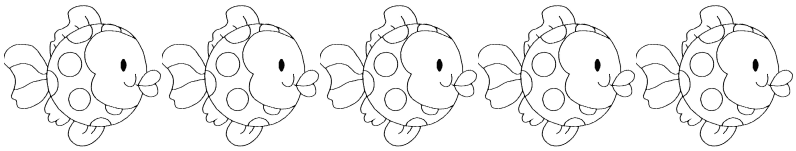
5	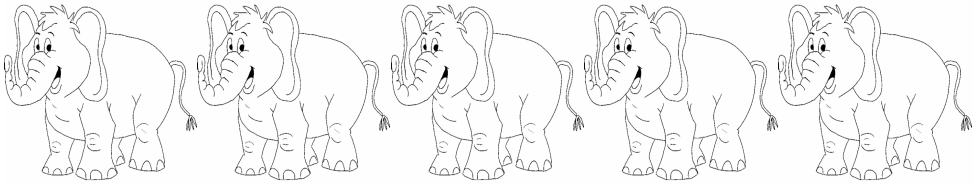
2	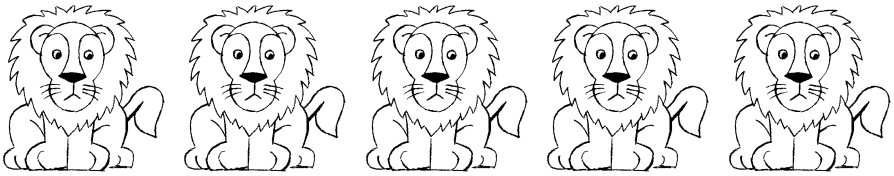

Exercice 5

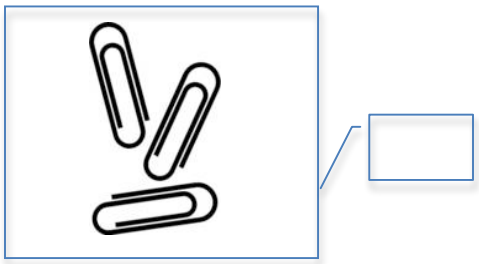

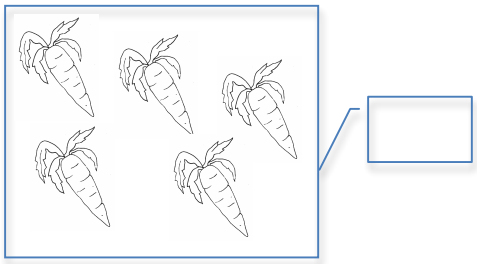

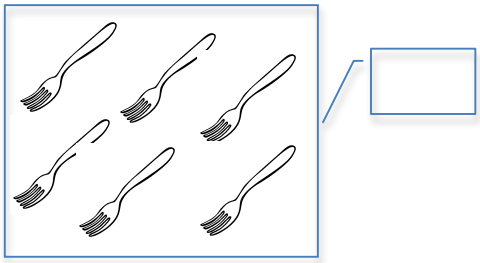

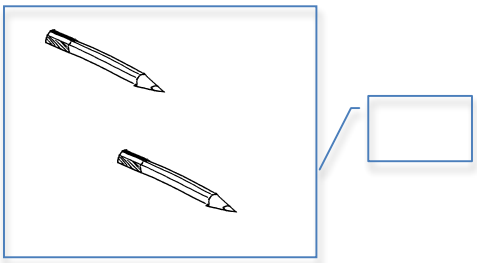

: Ecris le nombre d'objets dans chaque rectangle :