CPc

Evaluation géométrie

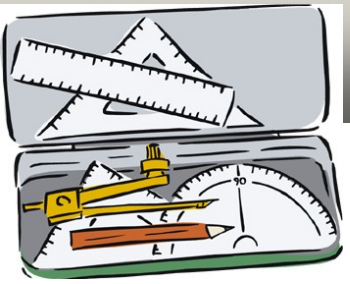

Prénom_____ date: ____/____/____

	A	B	C	D	E
1					
2					
3					
4					
5					
6					

1 *Indique* la position des têtes dans le tableau.

(....., ...) (....., ...)

(....., ...) (....., ...)

(....., ...)

2 *Dessine* au bon endroit.

(B ; 4)	(E ; 5)	(C ; 6)

http://laclassedecvodul.eklablog.com

CPc

Evaluation géométrie

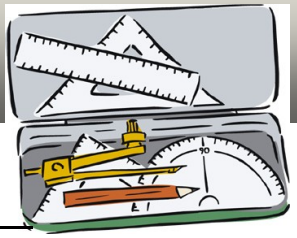

1 *Mesure* chaque segment et indique sa longueur.

	A: _____cm
	B: _____cm
	C: _____cm
	D: _____cm

2 *Trace* un segment de longueur donnée.

	E: 7 cm
	F: 2 cm
	G: 10 cm
	H: 5 cm

3 *Ecris* les noms des figures dans les bonnes cases.

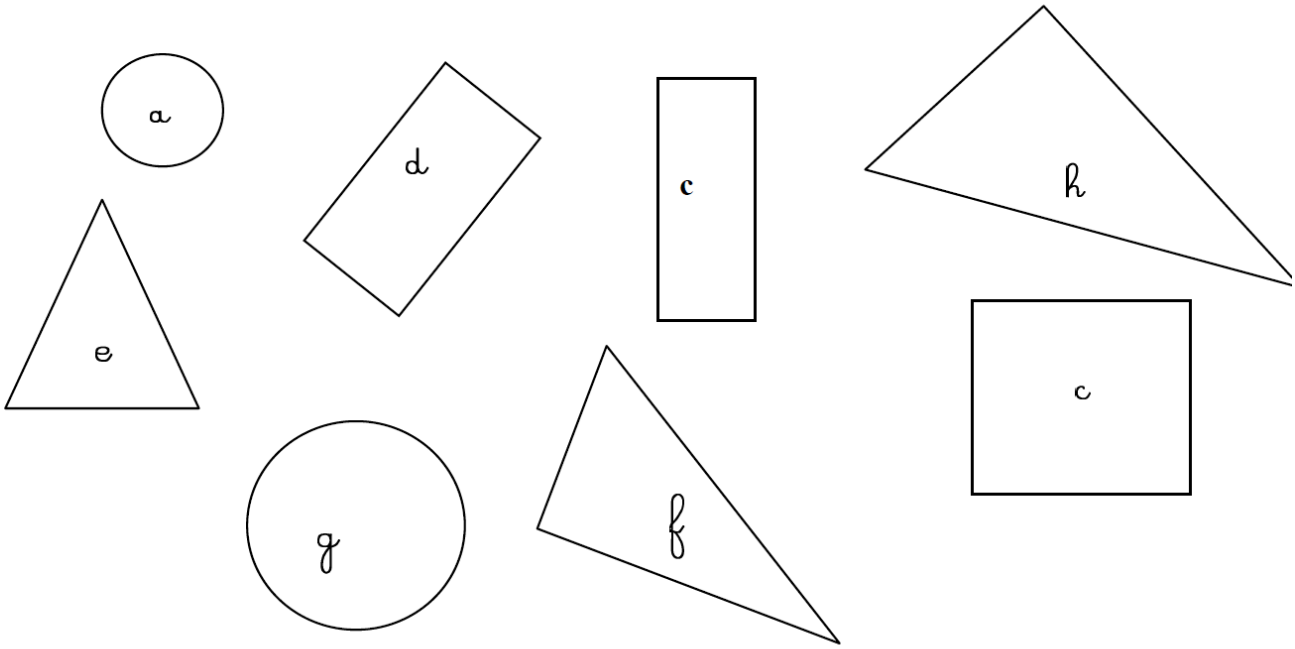

Les rectangles	Les triangles	Les cercles

http://laclassedecvodul.eklablog.com

CPc

Evaluation géométrie

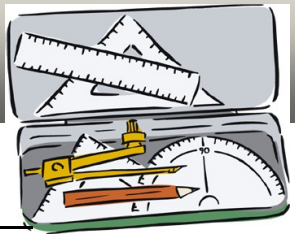

1 ***Reproduis*** les figures dans les quadrillages.

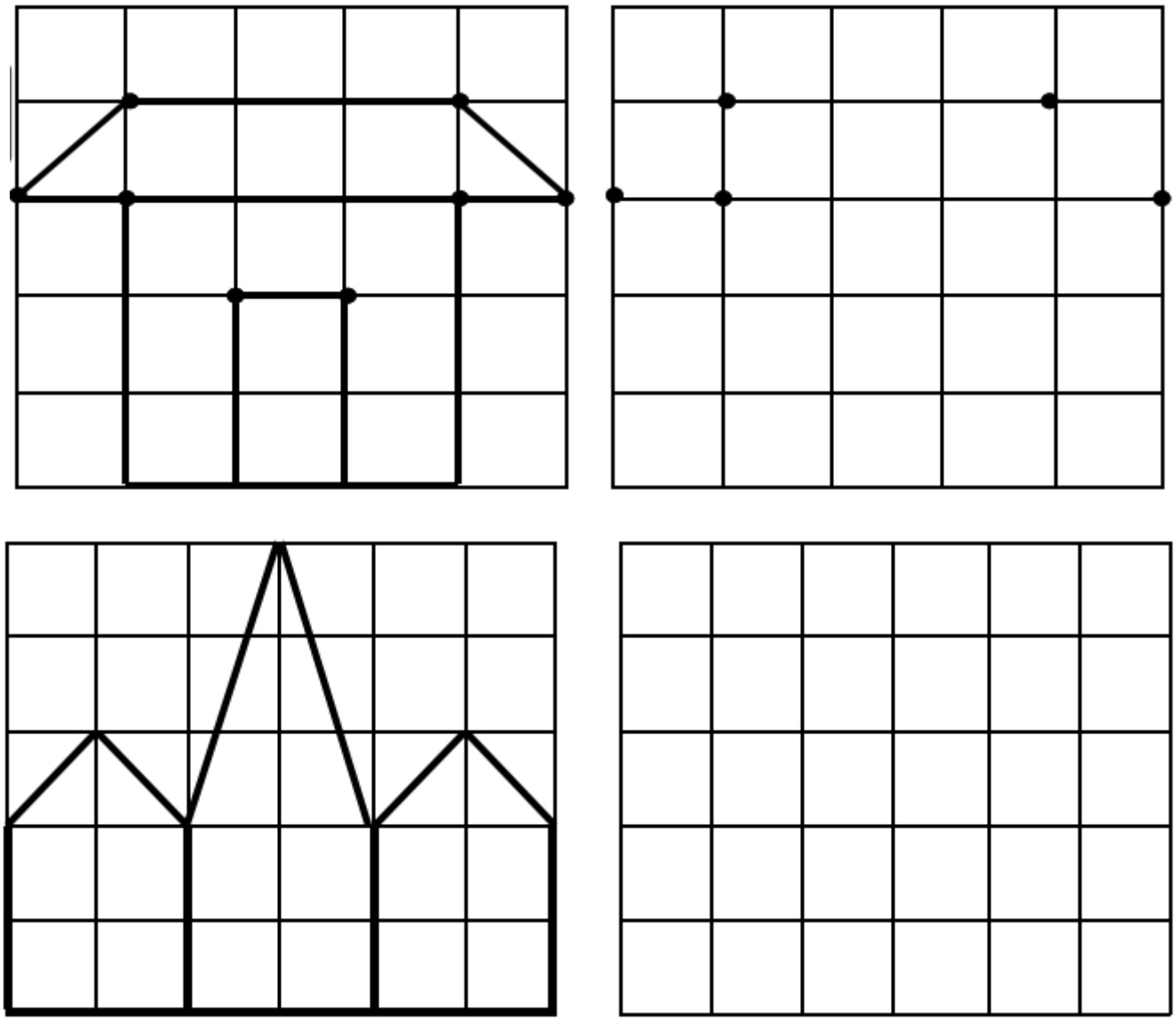

2 ***Numérote*** les bandes de la plus courte à la plus longue.

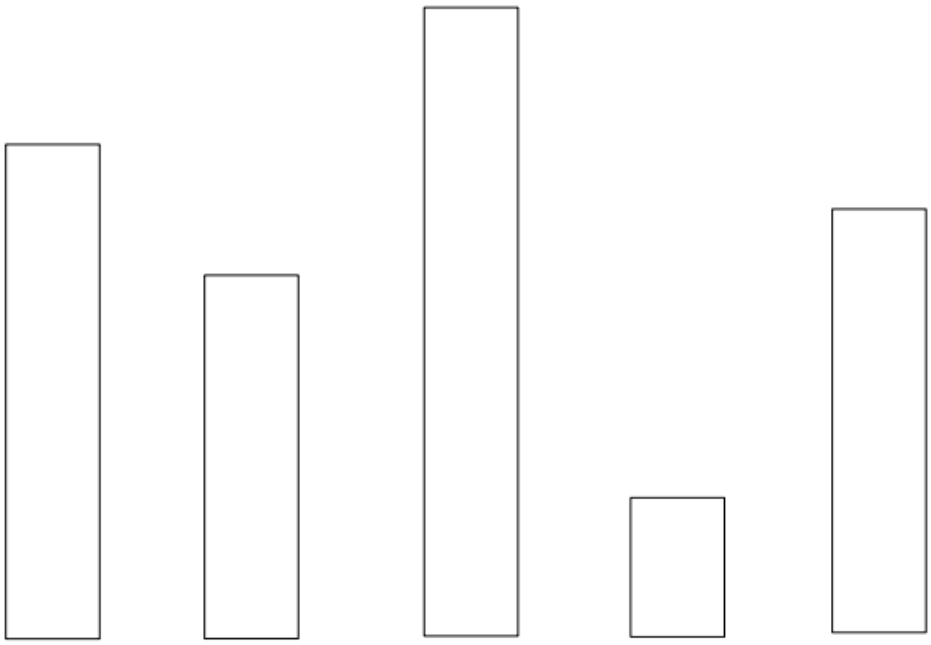

http://laclassedecvodui.eklablog.com