Drawing the Time

Name: _____ **Date:** _____

Draw the hands of each clock to show the correct time.

(1)

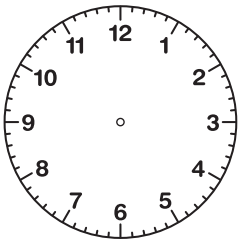

The time is 10:00.

(2)

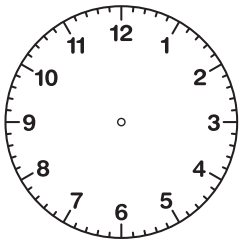

The time is 7:00.

(3)

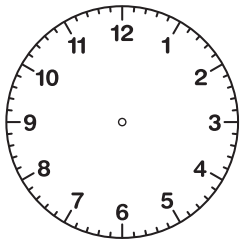

The time is 2:00.

(4)

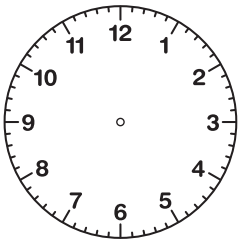

The time is 1:00.

(5)

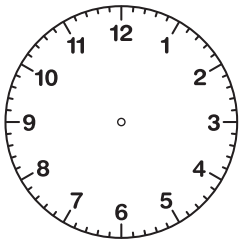

The time is 4:00.

(6)

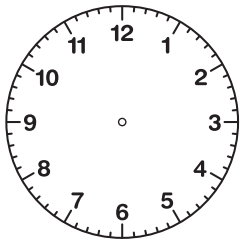

The time is 9:00.

(7)

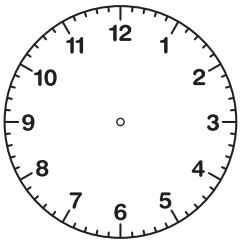

The time is 11:00.

(8)

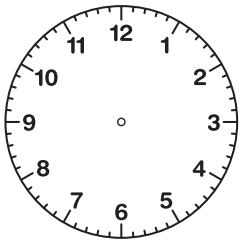

The time is 12:00.

(9)

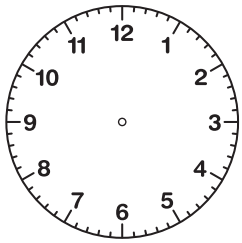

The time is 3:00.

(10)

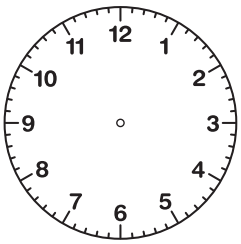

The time is 5:00.

(11)

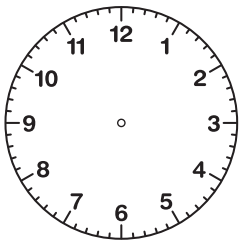

The time is 8:00.

(12)

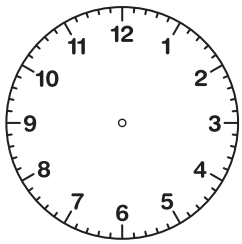

The time is 3:00.

Copyright ©2020 WorksheetWorks.com

Drawing the Time
ANSWER KEY

Draw the hands of each clock to show the correct time.

(1)

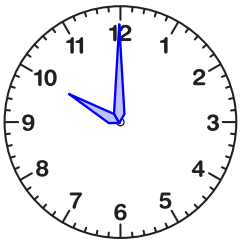

The time is 10:00.

(2)

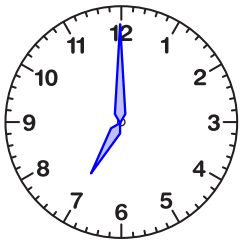

The time is 7:00.

(3)

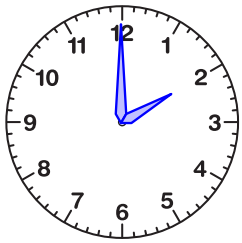

The time is 2:00.

(4)

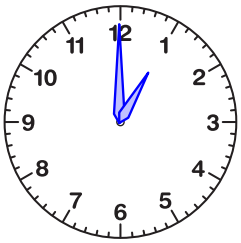

The time is 1:00.

(5)

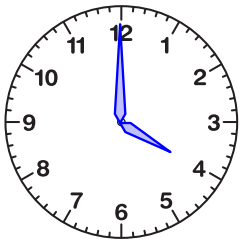

The time is 4:00.

(6)

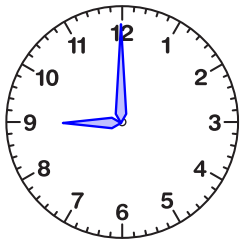

The time is 9:00.

(7)

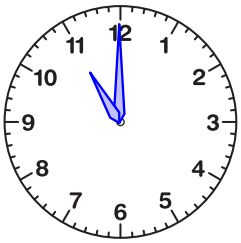

The time is 11:00.

(8)

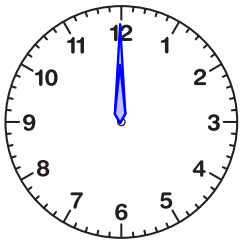

The time is 12:00.

(9)

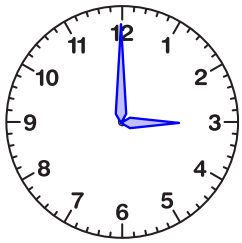

The time is 3:00.

(10)

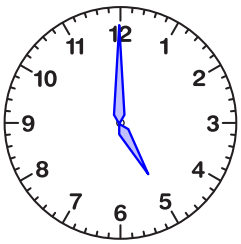

The time is 5:00.

(11)

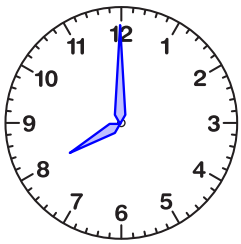

The time is 8:00.

(12)

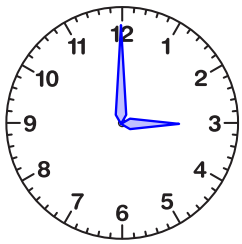

The time is 3:00.

Copyright ©2020 WorksheetWorks.com