Combien de Flaubert?

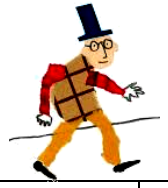

1	2	3	4	5	6	7	8	9	10

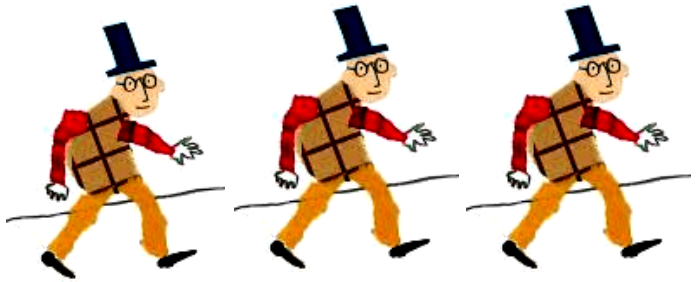

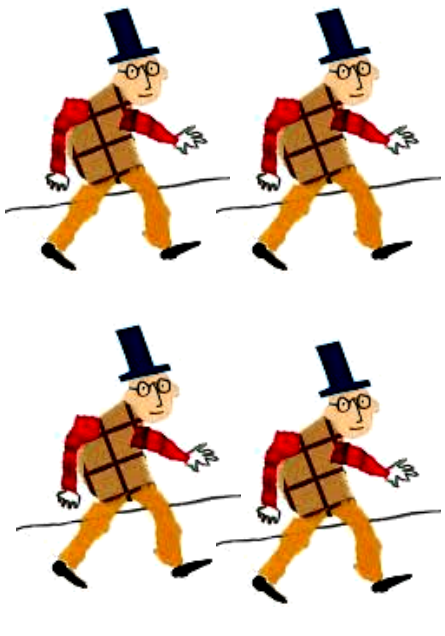

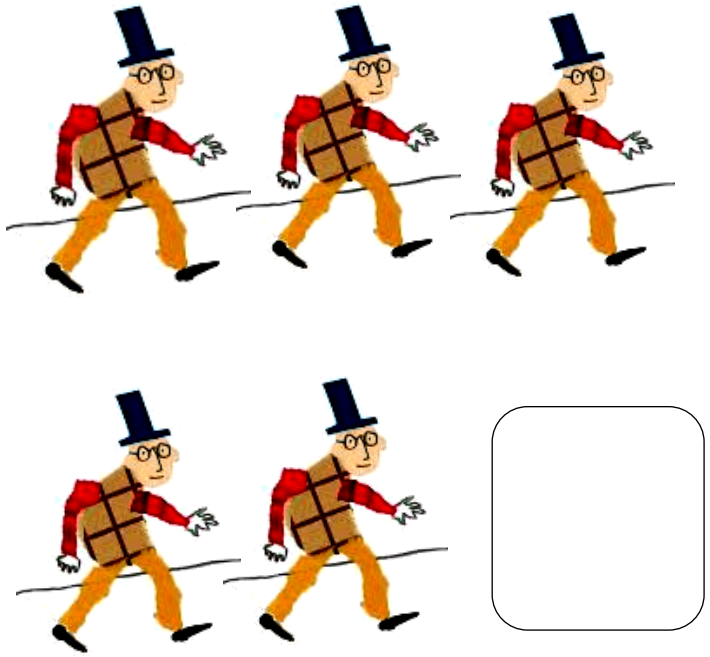

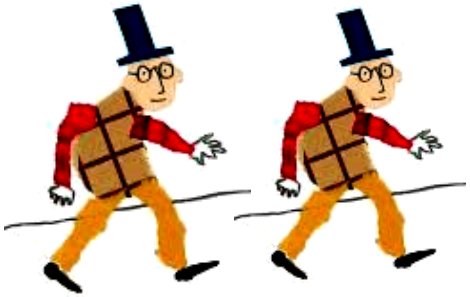

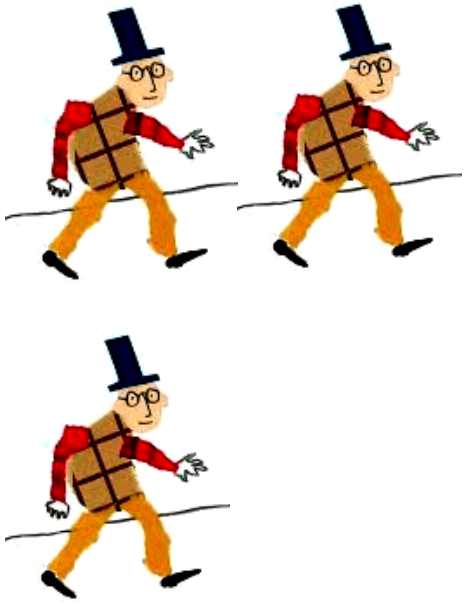

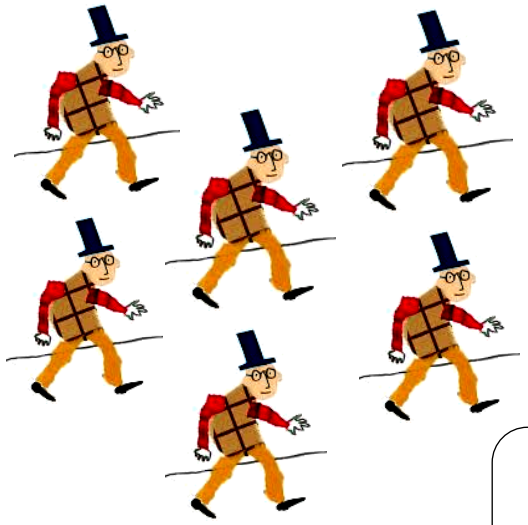

La Domrod Classe Mat.

Complète pour obtenir 3 Flaubert?

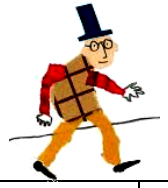

1	2	3	4	5	6	7	8	9	10

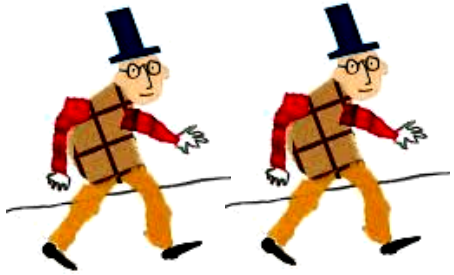

3

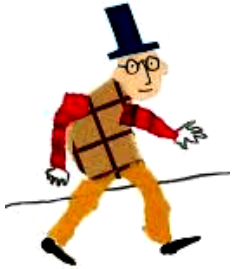

3

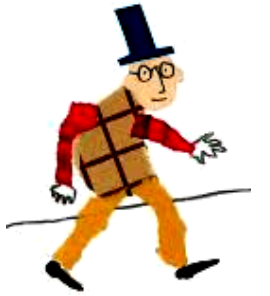

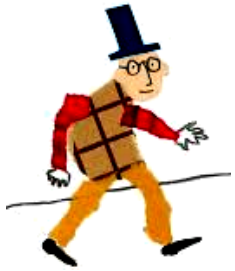

3

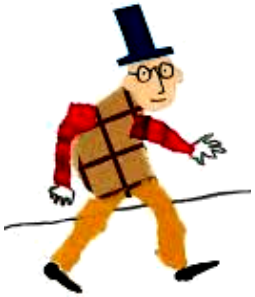

3

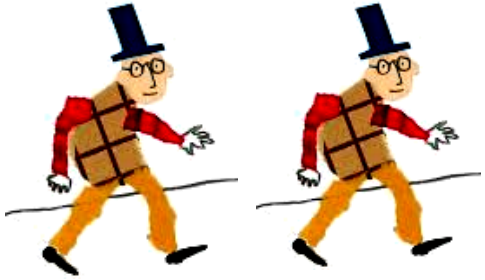

3

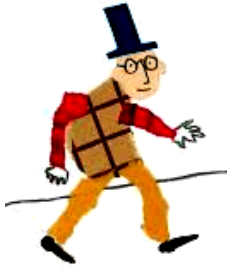

3

La Domrod Classe Mat.

Complète pour obtenir 5 Flaubert?

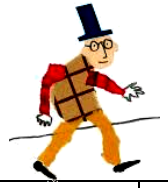

1	2	3	4	5	6	7	8	9	10

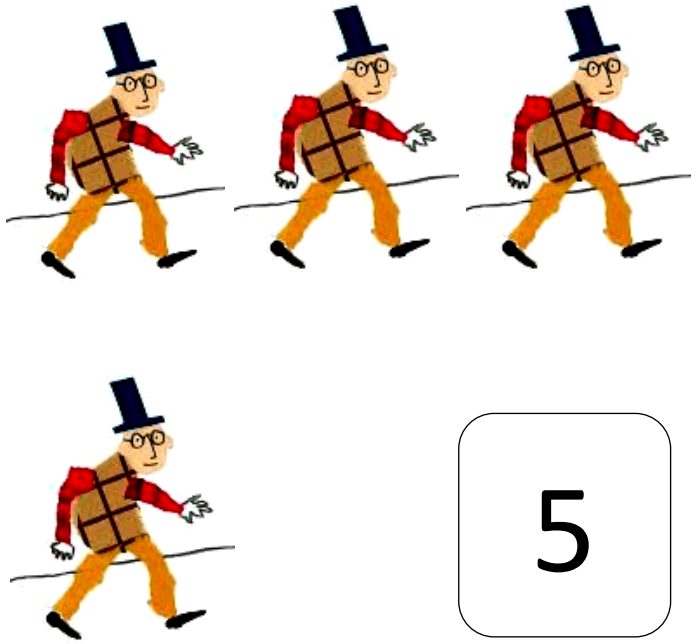

5

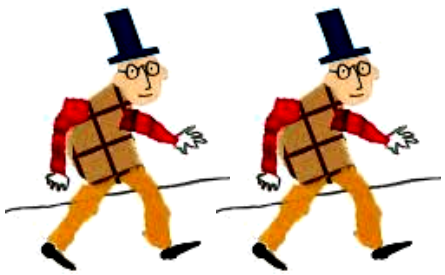

5

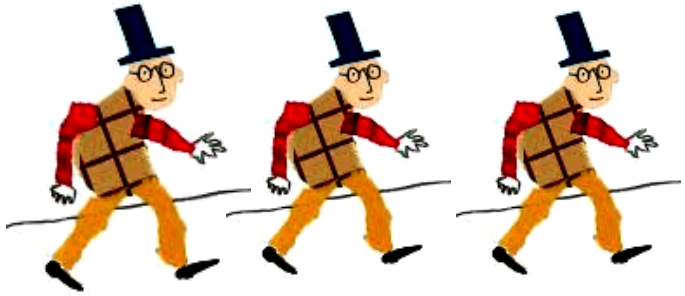

5

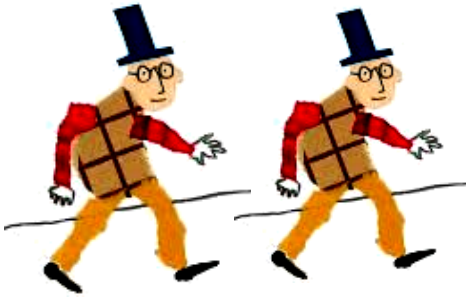

5

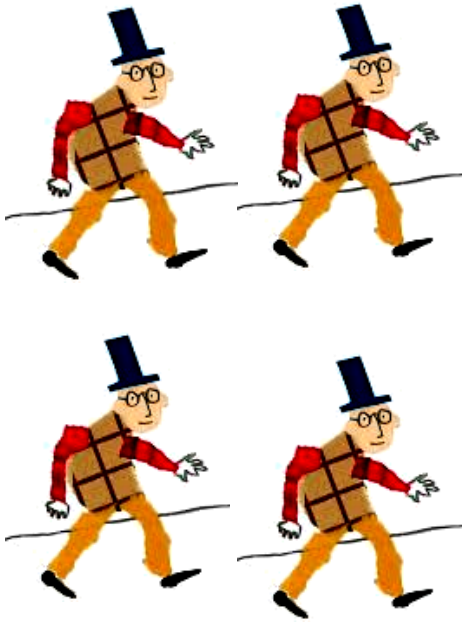

5

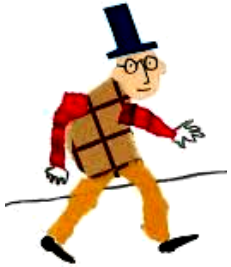

5

La Domrod Classe Mat.

Complète pour obtenir 6 Flaubert?

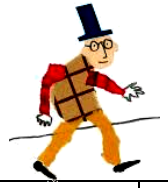

1	2	3	4	5	6	~~7~~	8	9	10

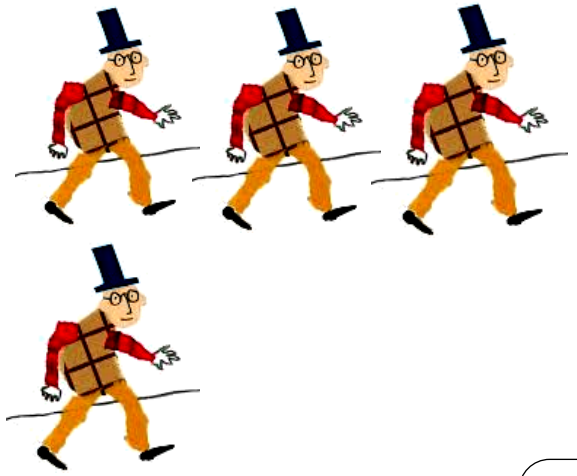

6

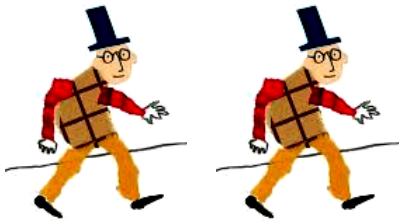

6

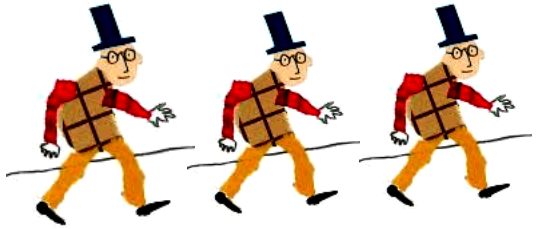

6

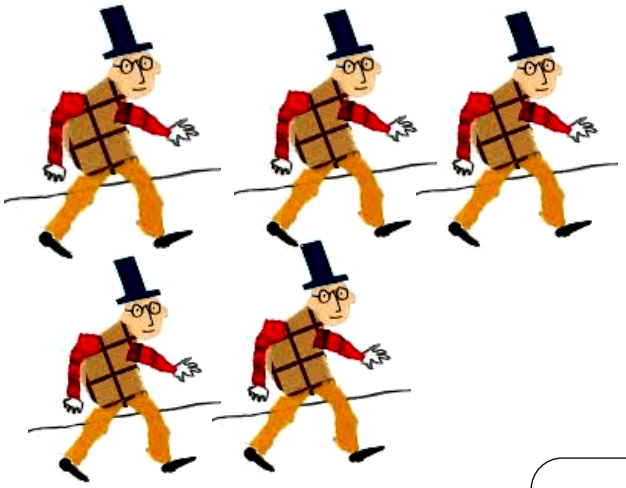

6

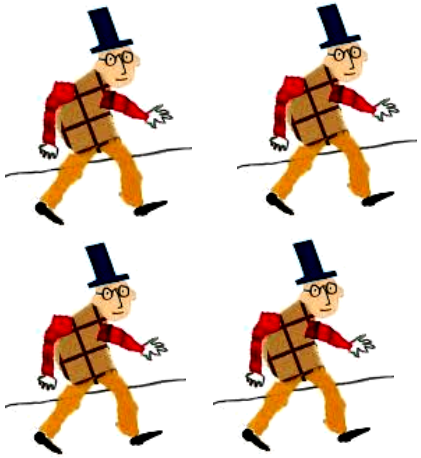

6

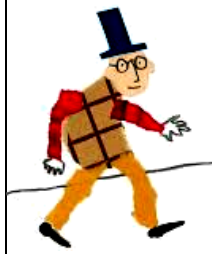

6

La Domrod Classe Mat.

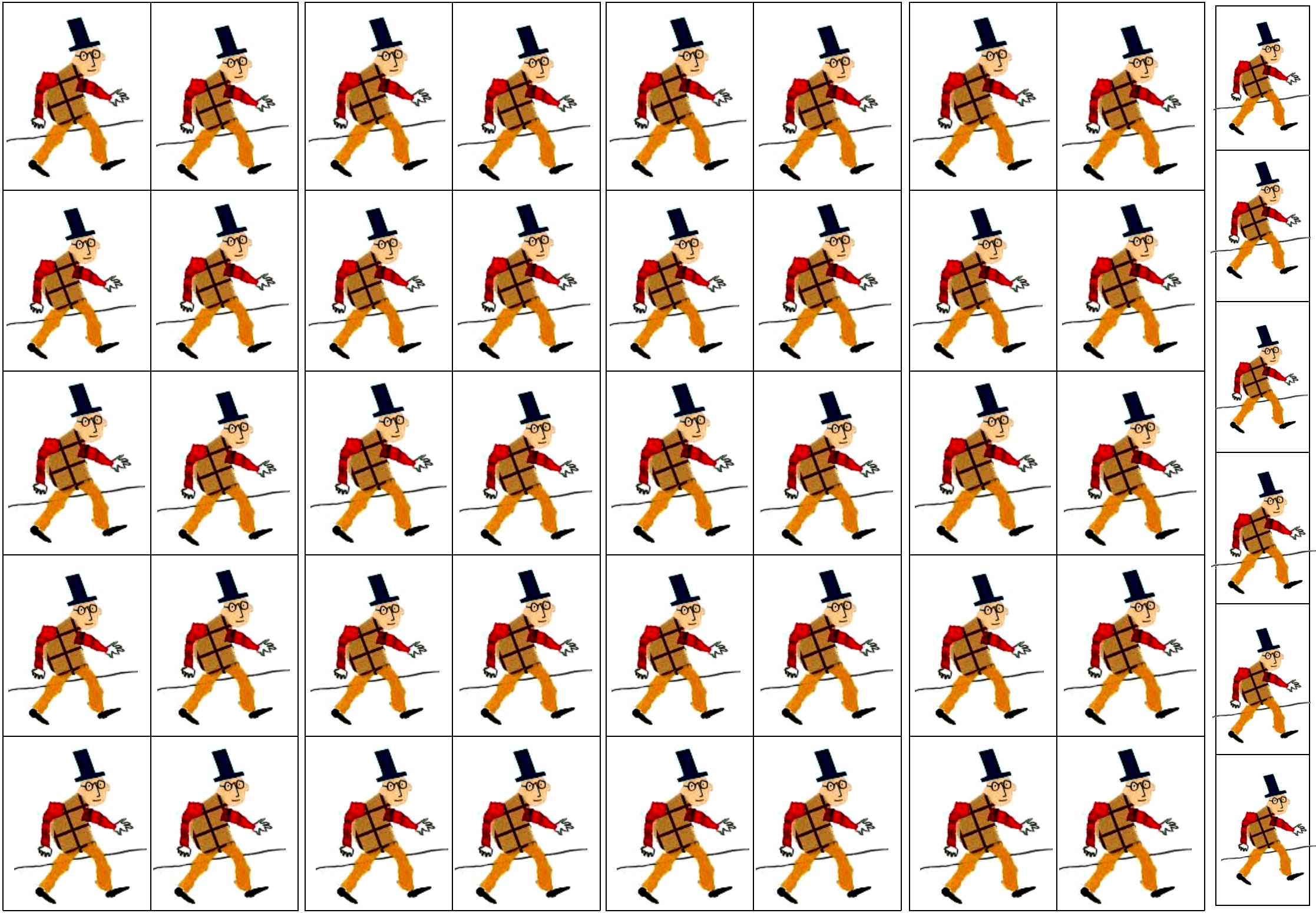