Prénom : …… Date : ……..

Mathématiques	Exercices d'entrainement Séquence 9 Picbille

1.

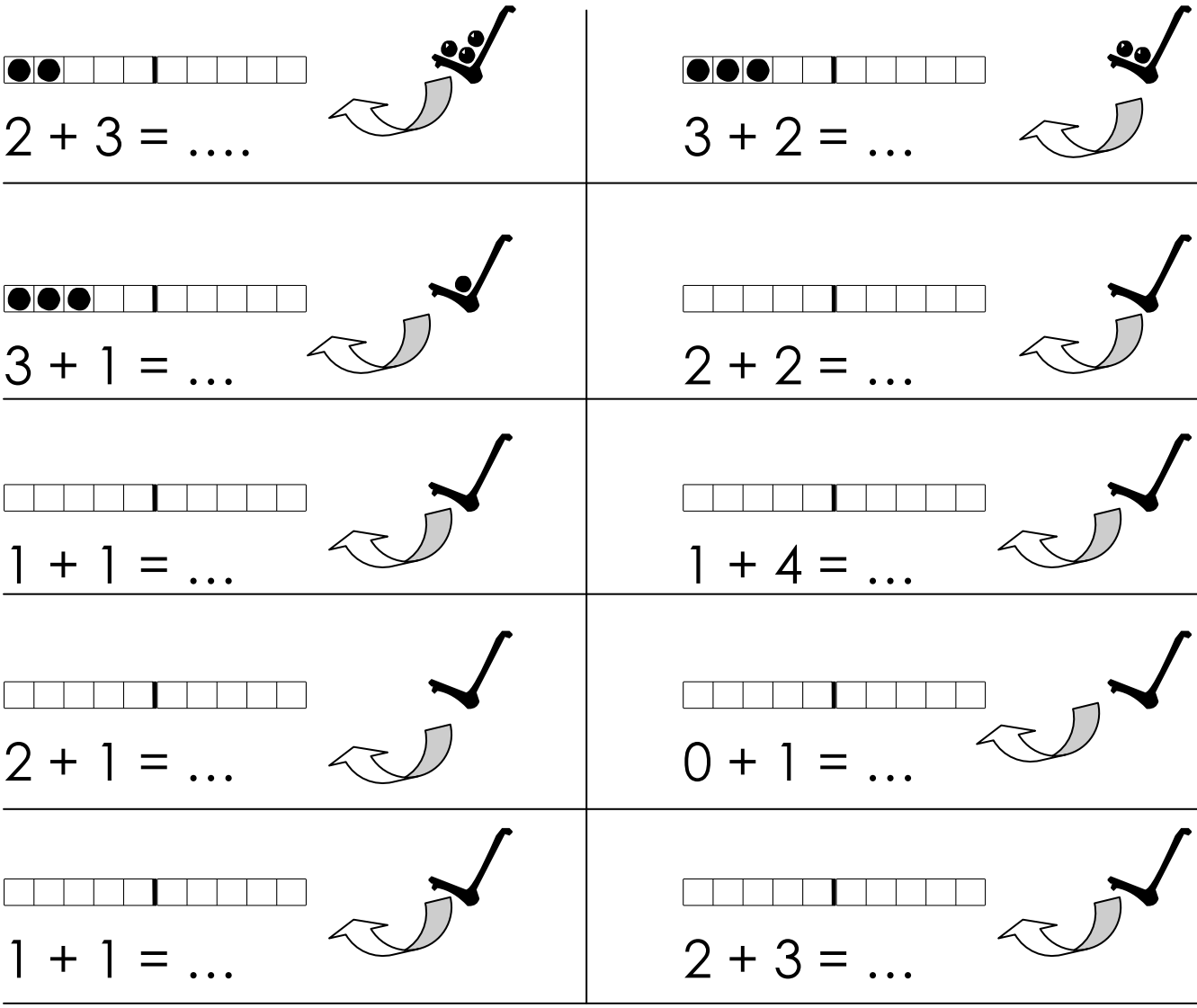

Dessine les jetons dans la boite et dans le chariot comme dans picbille.

2.

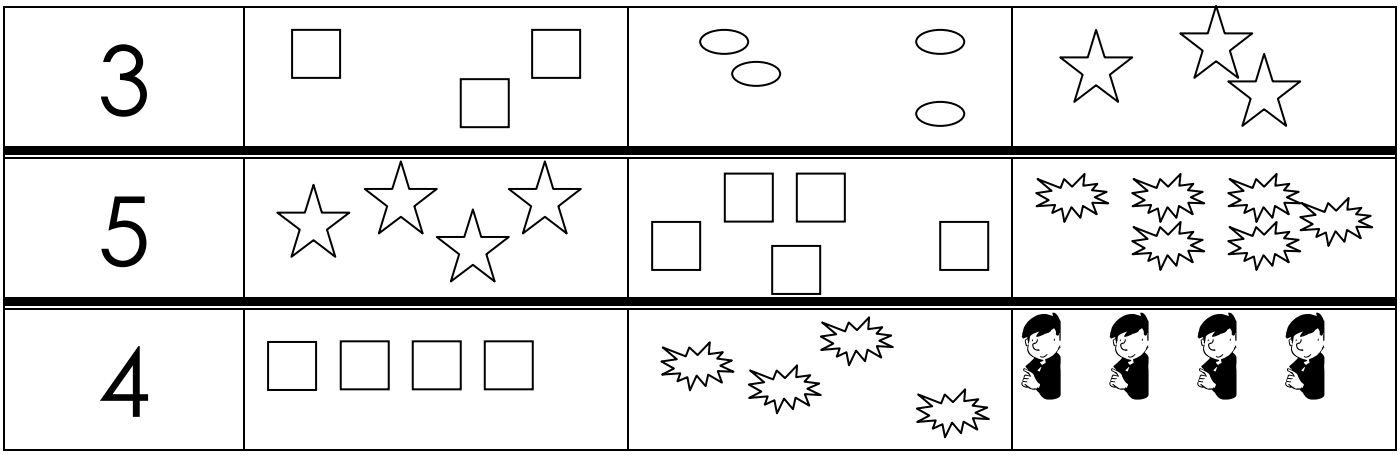

Entoure quand il c'est le nombre demandé. Sinon, **barre**.