Chaque jour compte

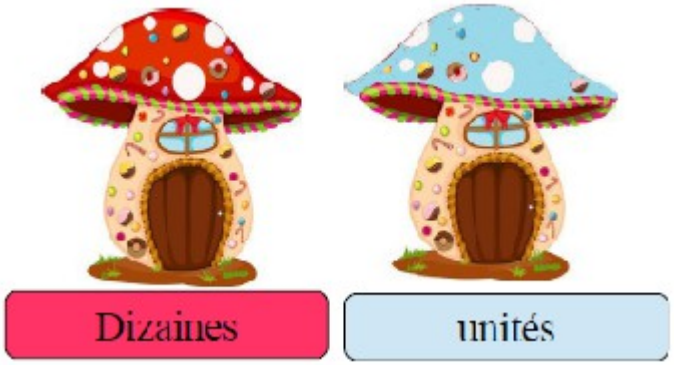

= +

décompose

Chaque jour je compte

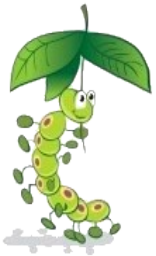

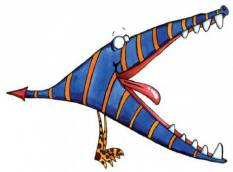

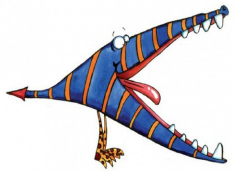

+ 1 =

- 1 =

+ 10 =

- 10 =