# LES FRACTIONS

Nom :

Date :

LaClasse de MARYBOP

Colorie $\frac{3}{6}$

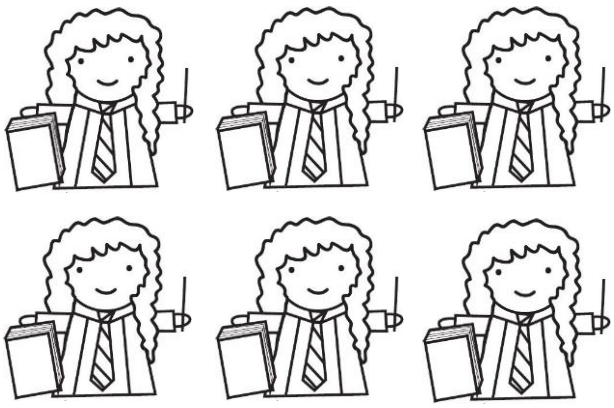

Colorie $\frac{7}{9}$

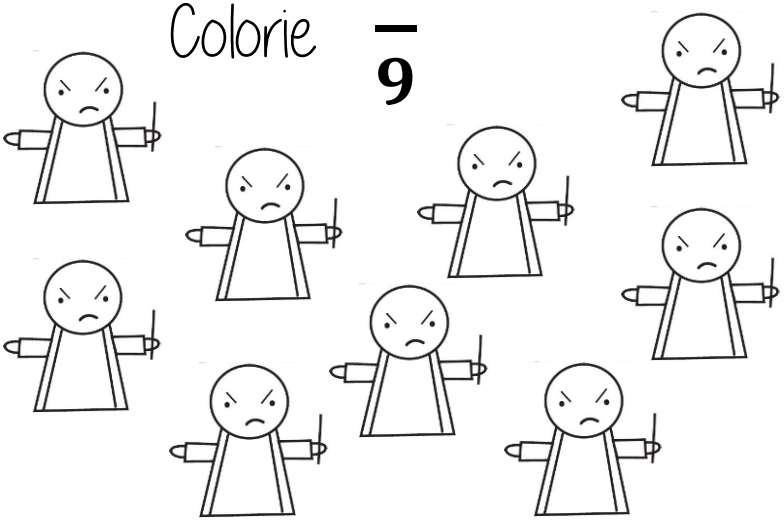

Colorie $\frac{1}{4}$

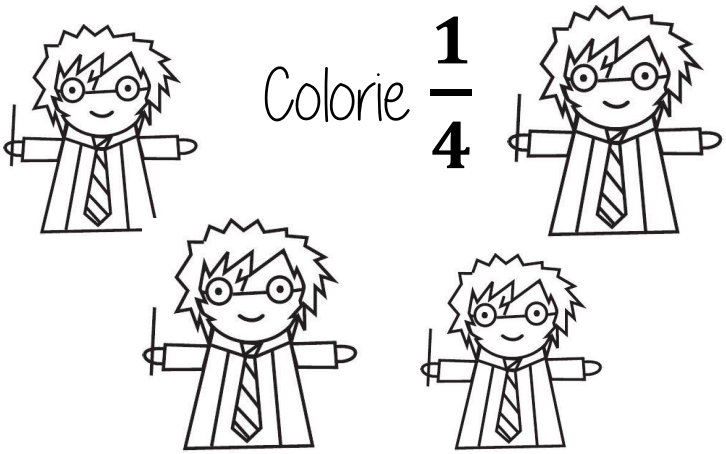

Colorie $\frac{2}{3}$

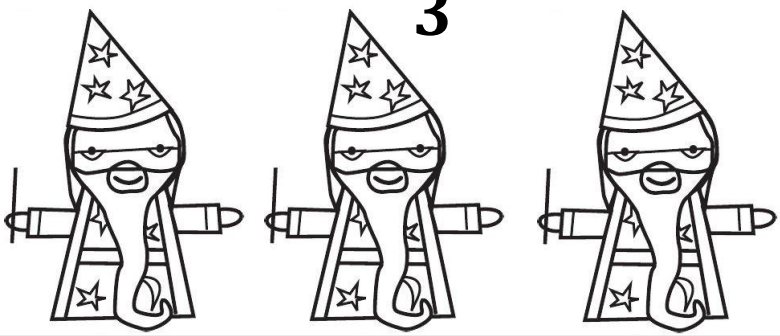

Colorie $\frac{1}{2}$

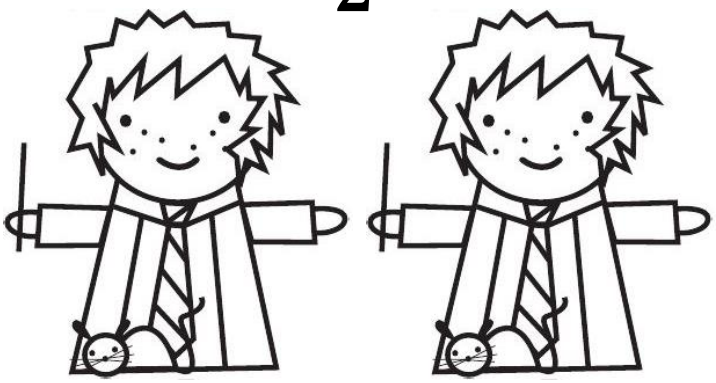

Colorie $\frac{6}{10}$

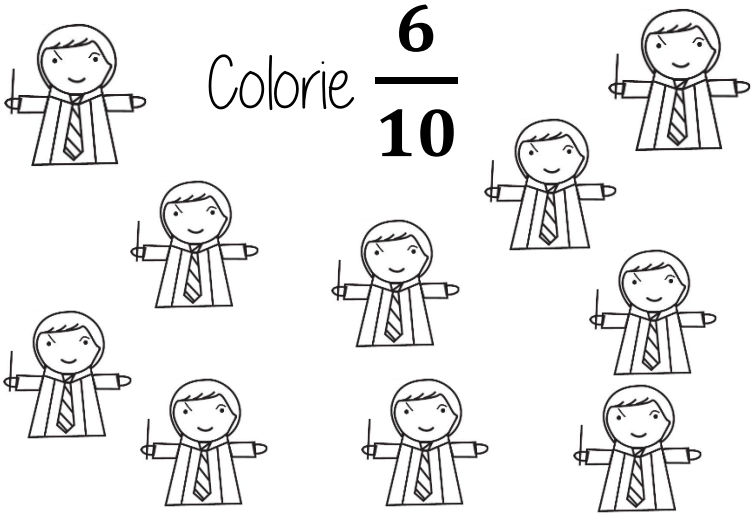

LaClasse de MARYBOP LaClasse de MARYBOP LaClasse de MARYBOP