Prénom : _____

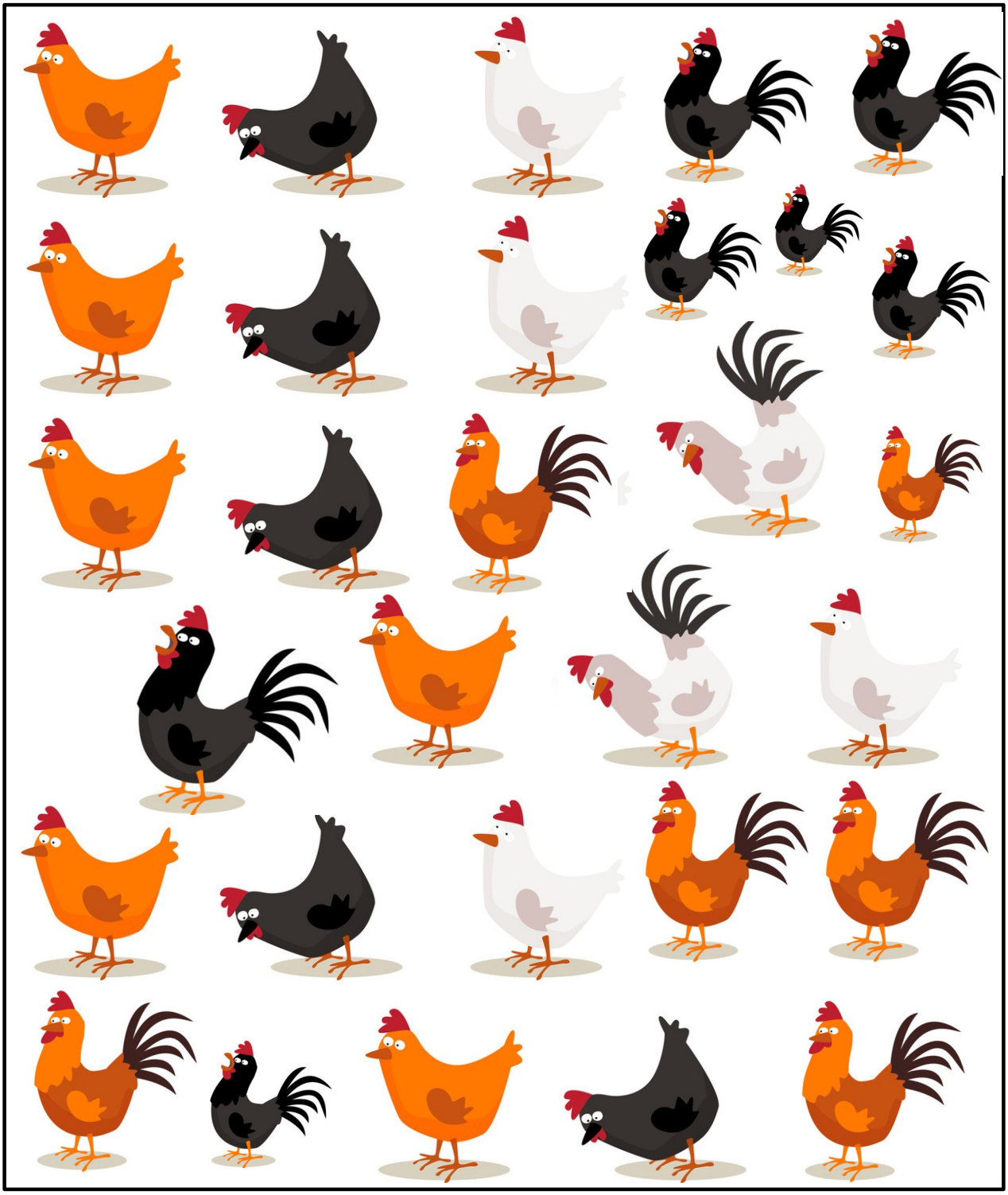

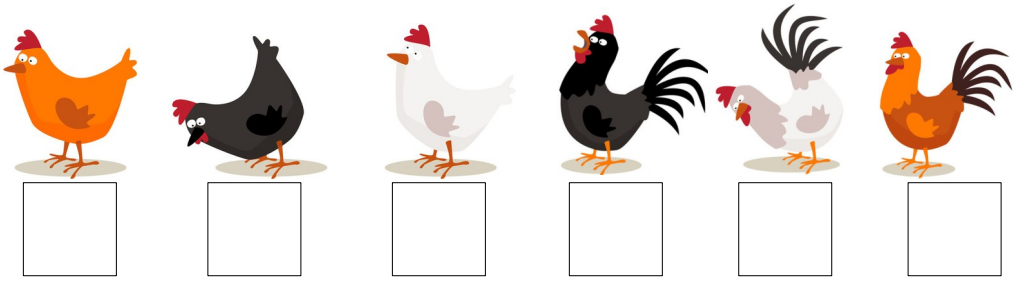

Combien y a-t-il de poules et de coqs de chaque sorte ?

© Helgé 2024 sur helgeblog.eklablog.com

Solution :

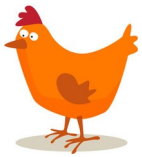

6

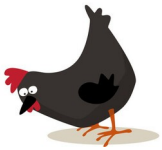

5

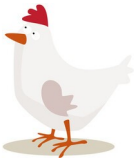

4

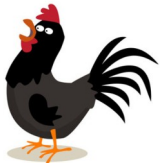

7

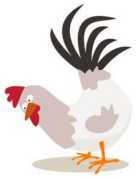

2

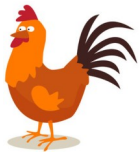

6