Les fractions

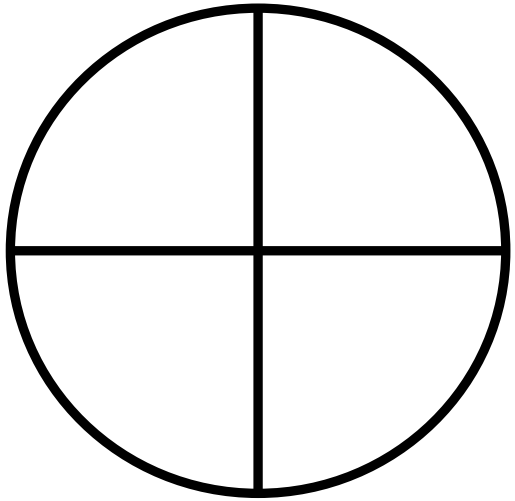

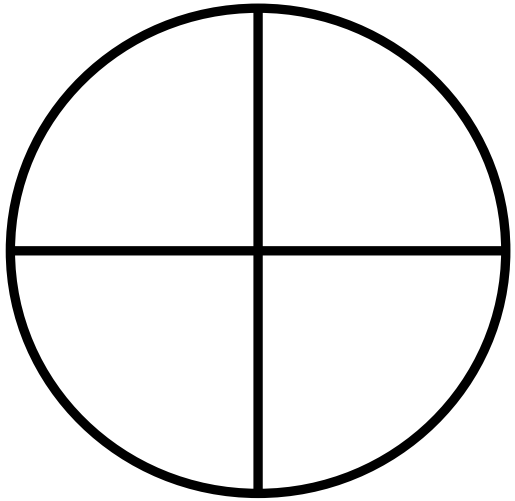

$$\frac{1}{4}$$

un quart

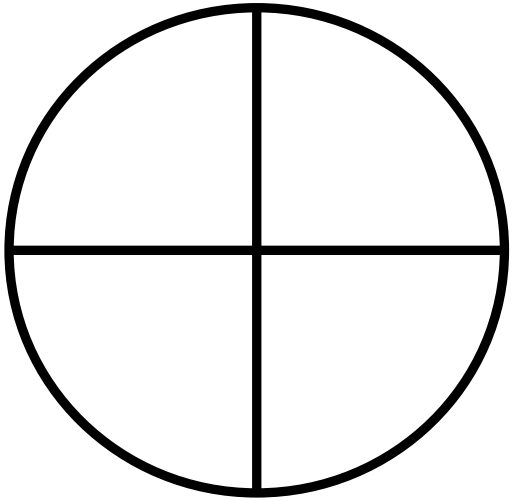

$$\frac{1}{2}$$

un demi

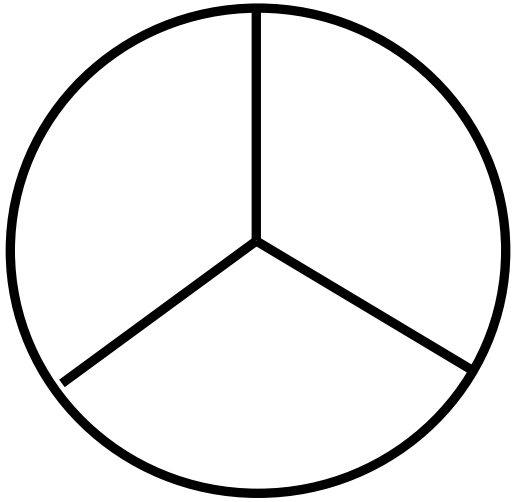

$$\frac{3}{4}$$

trois quarts

$$\frac{1}{3}$$

un tiers

Les fractions

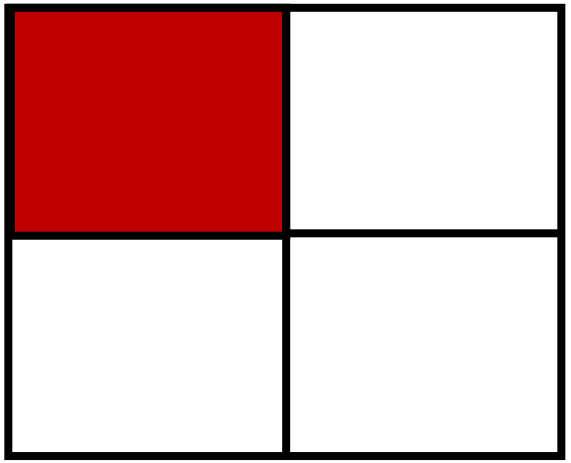

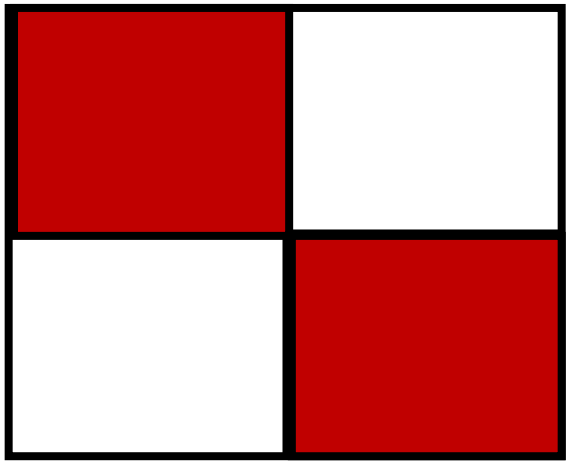

$$\frac{1}{4}$$

un quart

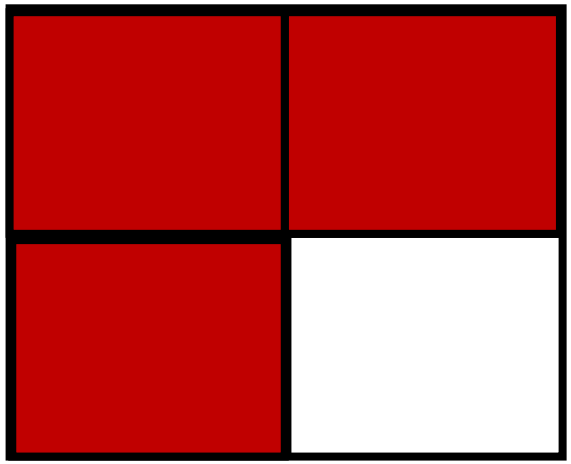

$$\frac{1}{2}$$

un demi

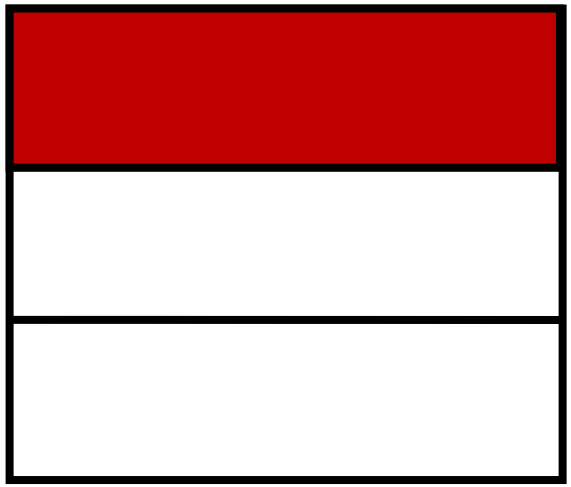

$$\frac{3}{4}$$

trois quarts

$$\frac{1}{3}$$

un tiers