Maths	Géom 2 - Fiche A	CE2	Mémo 16

Date : ___ / ___ / ___ Correction : ○

A	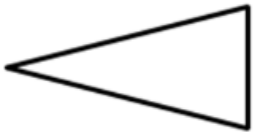	_____ côtés, _____ sommets, _____ angles droits
B	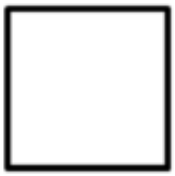	_____ côtés, _____ sommets, _____ angles droits
C	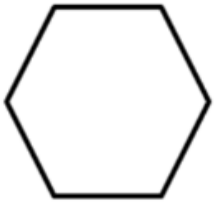	_____ côtés, _____ sommets, _____ angles droits
D	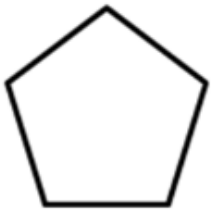	_____ côtés, _____ sommets, _____ angles droits

Ecris sur ton cahier quels sont les polygones.

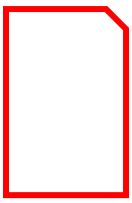	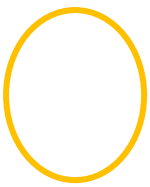	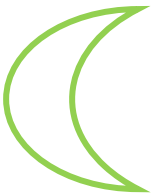	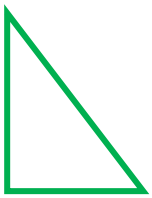	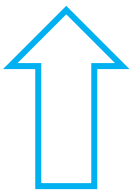	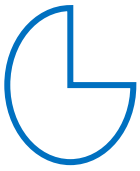	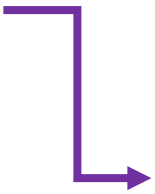	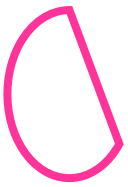
A	B	C	D	E	F	G	H

Ecris sur ton cahier quels sont les quadrilatères.

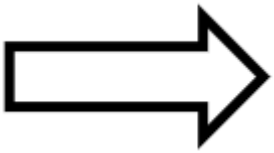	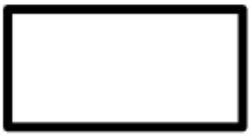	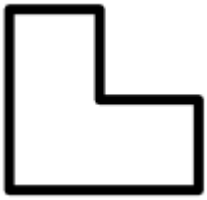	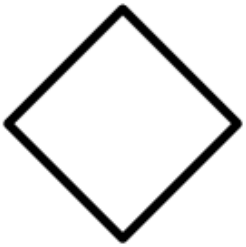	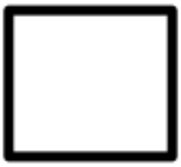
A	B	C	D	E

Maths	Géom 2 - Fiche B	CE2	Mémo 16

Date : ___ / ___ / ___ Correction : ○

A	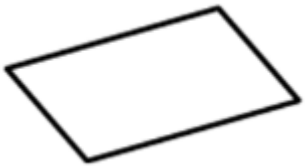	_____ côtés, _____ sommets, _____ angles droits
B	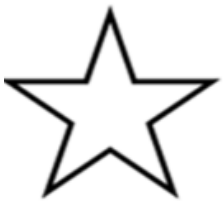	_____ côtés, _____ sommets, _____ angles droits
C	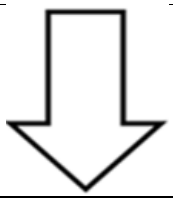	_____ côtés, _____ sommets, _____ angles droits
D	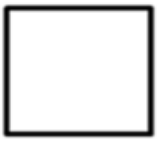	_____ côtés, _____ sommets, _____ angles droits

Ecris sur ton cahier quels sont les polygones.

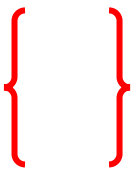		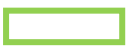	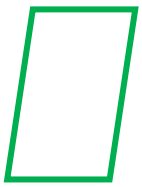	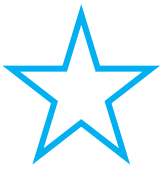	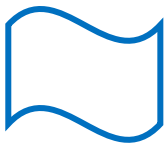	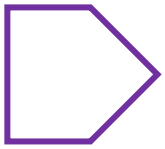	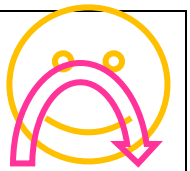
A	B	C	D	E	F	G	H

Ecris sur ton cahier quels sont les quadrilatères.

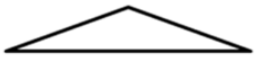	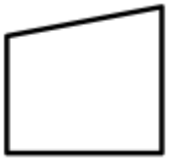	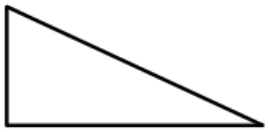	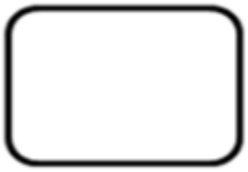	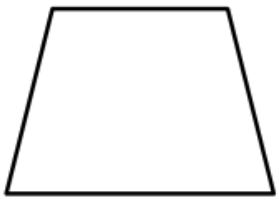
A	B	C	D	E

Maths	Géom 2 - Fiche C	CE2	Mémo 16

Date : ___ / ___ / ___ Correction : ○

A	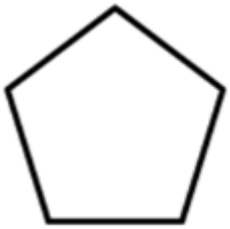	_____ côtés, _____ sommets, _____ angles droits
B	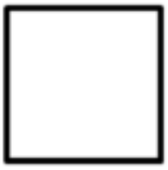	_____ côtés, _____ sommets, _____ angles droits
C	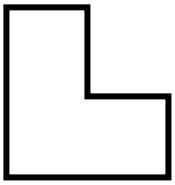	_____ côtés, _____ sommets, _____ angles droits
D	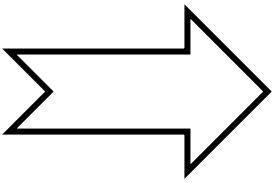	_____ côtés, _____ sommets, _____ angles droits

Ecris sur ton cahier quels sont les polygones.

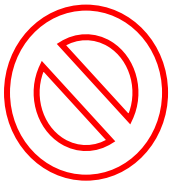	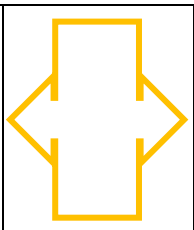	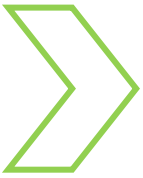	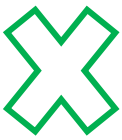	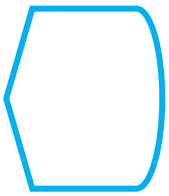	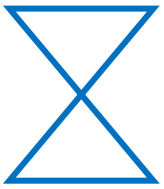	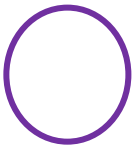	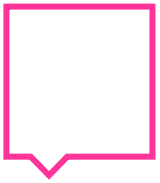
A	B	C	D	E	F	G	H

Ecris sur ton cahier quels sont les quadrilatères.

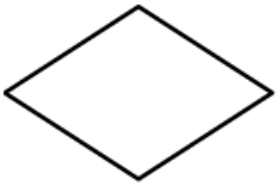	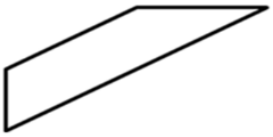	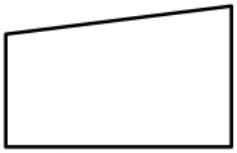	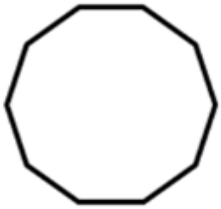	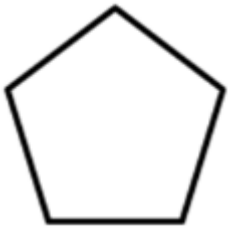
A	B	C	D	E

Maths	Géom 2 - Fiche D	CE2	Mémo 16

Date : ___ / ___ / ___ Correction : ○

A	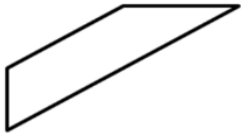	_____ côtés, _____ sommets, _____ angles droits
B	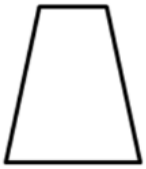	_____ côtés, _____ sommets, _____ angles droits
C	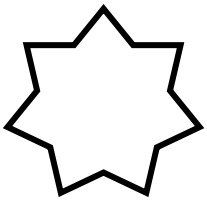	_____ côtés, _____ sommets, _____ angles droits
D	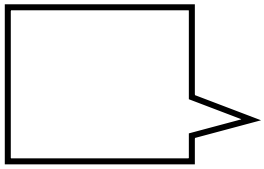	_____ côtés, _____ sommets, _____ angles droits

Ecris sur ton cahier quels sont les polygones.

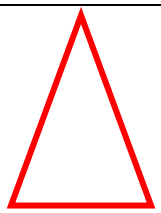	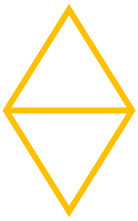	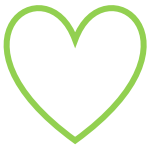	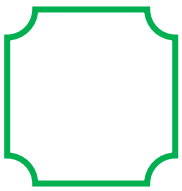	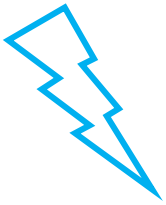	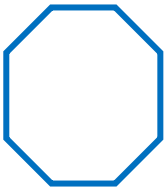	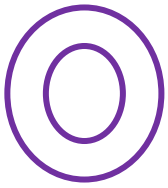	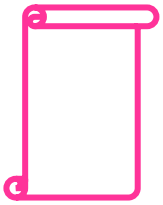
A	B	C	D	E	F	G	H

Ecris sur ton cahier quels sont les quadrilatères.

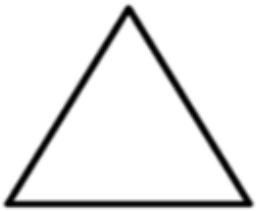	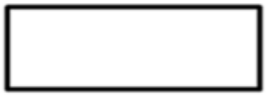	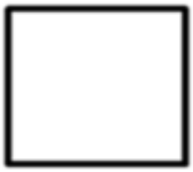	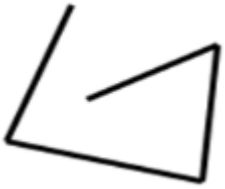	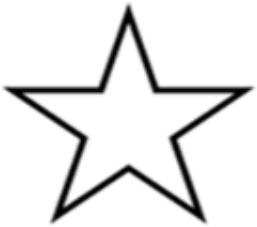
A	B	C	D	E

Pas dévaluation pour cette notion. Tous les exercices sont à faire.