Combien de cachés
dans ma boîte à sardines ?

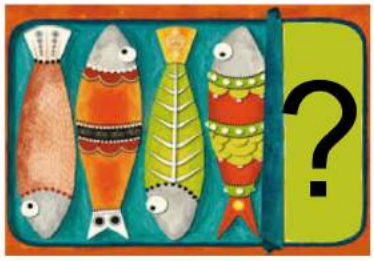

Nurvero

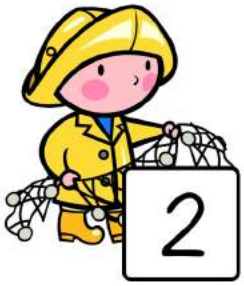

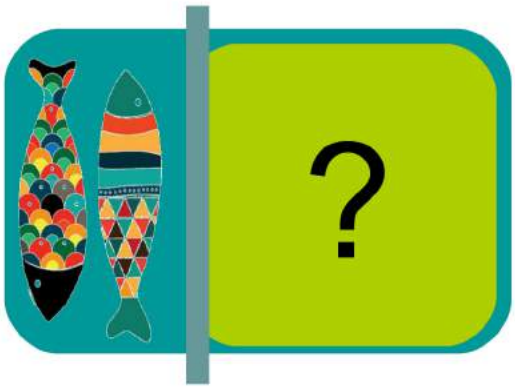

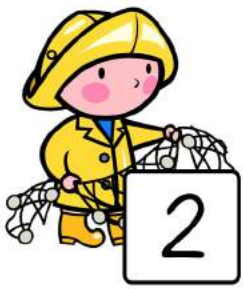

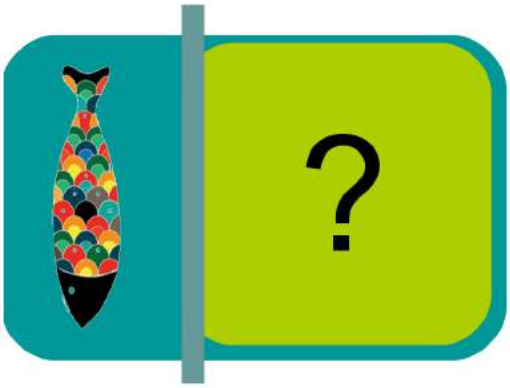

*

Nurvero

2
0
1

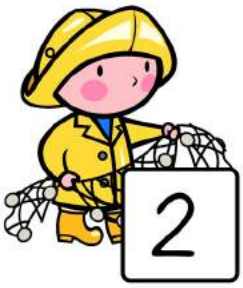

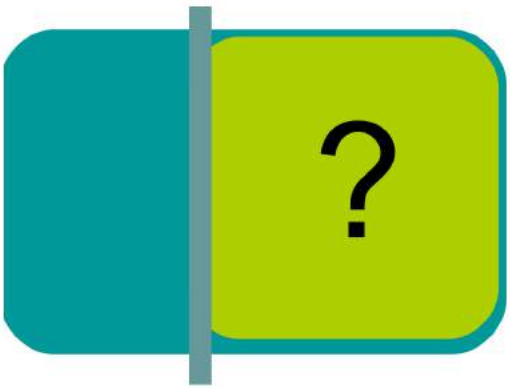

*

Nurvero

1
3
2

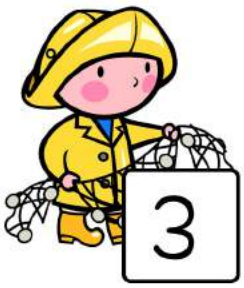

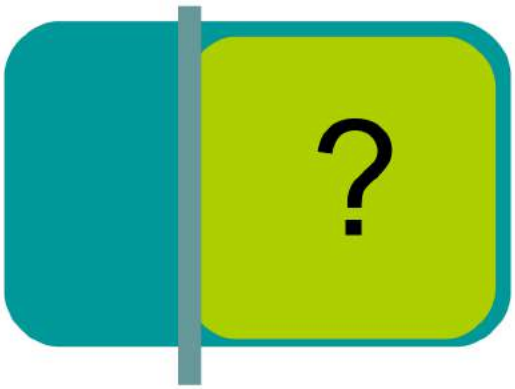

*

Nurvero

4
1
2

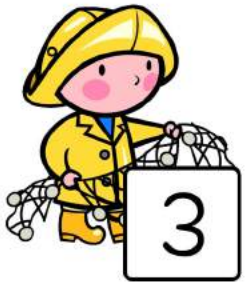

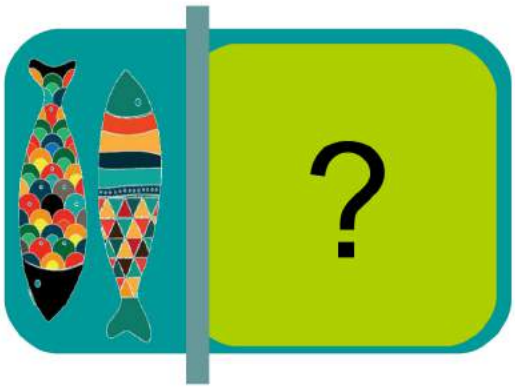

*

Nurvero

3
2
1

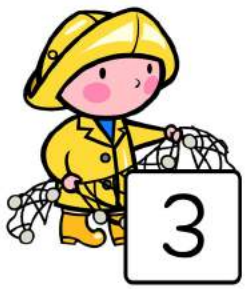

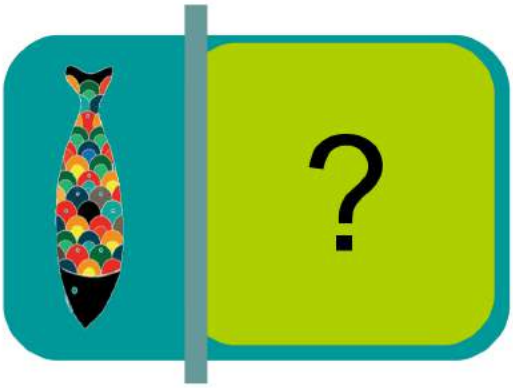

*

Nurvero

2
0
1

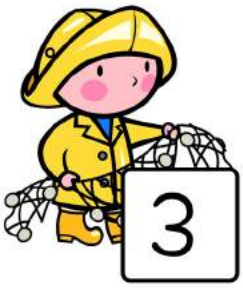

*

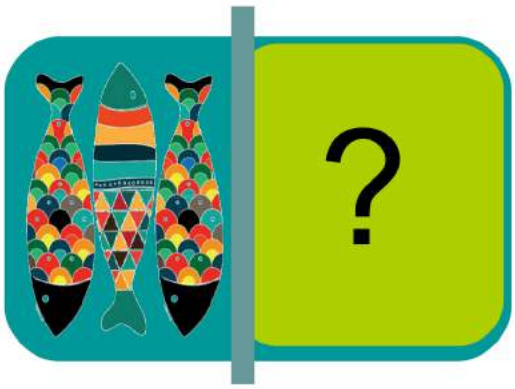

Nurvero

1
3
2

*

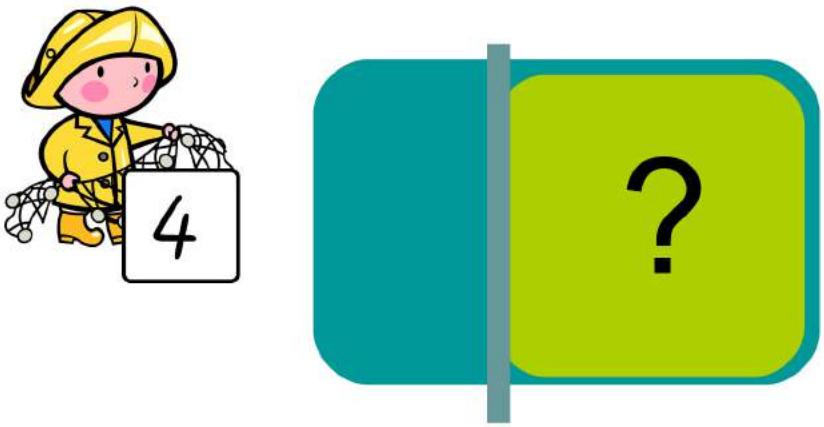

Nurvero

0
3
2

*

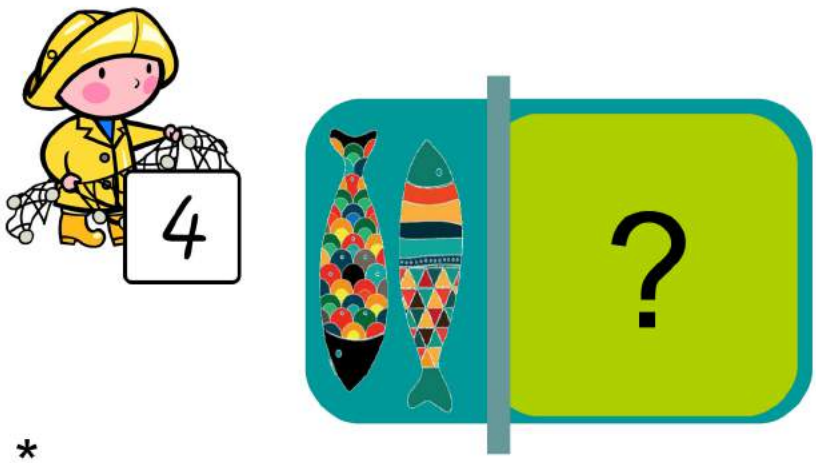

Nurvero

3
4
0

*

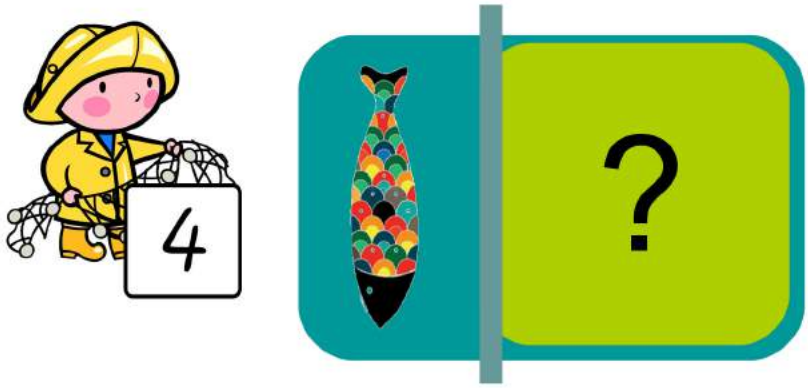

Nurvero

2
4
1

*

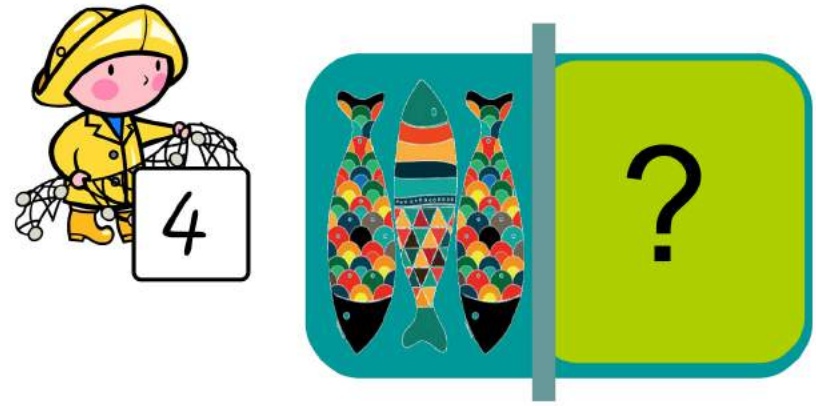

Nurvero

1
3
2

*

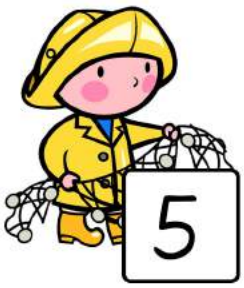

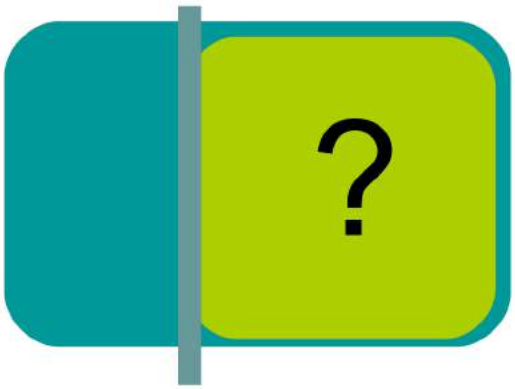

Nurvero

1
3
2

**

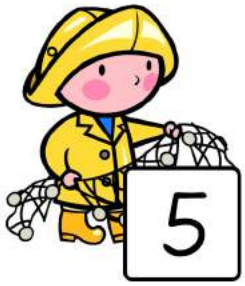

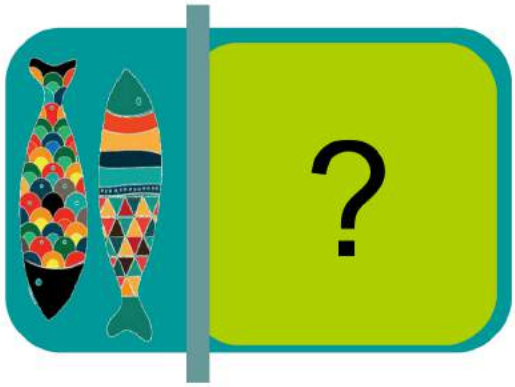

Nurvero

3
5
0

**

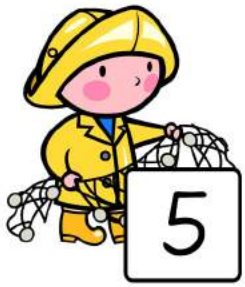

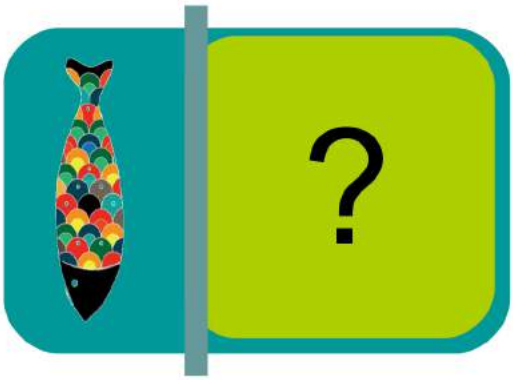

Nurvero

2
4
3

**

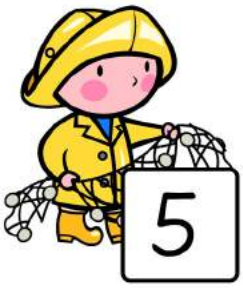

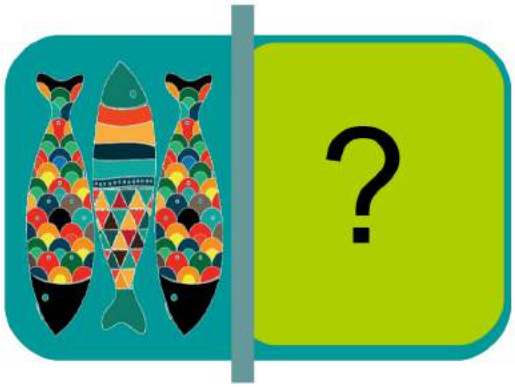

Nurvero

4
3
2

**

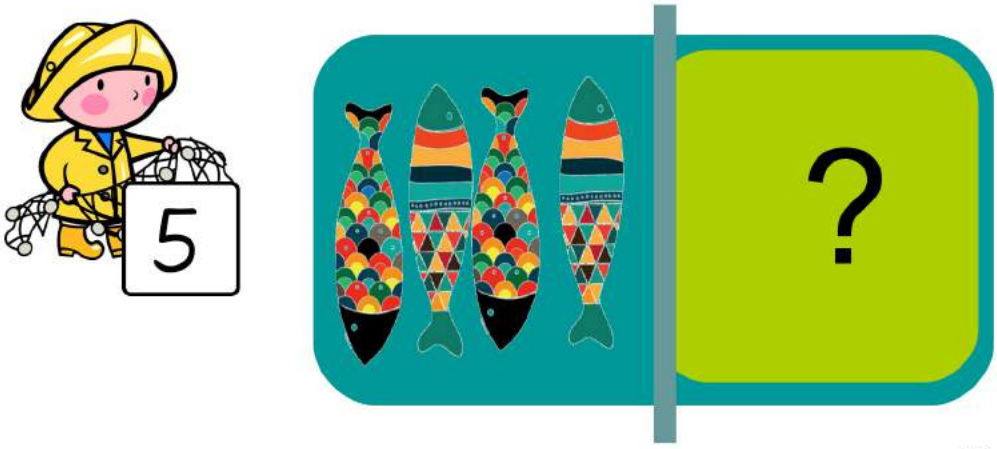

Nurvero

1
3
2

2
5
1

**

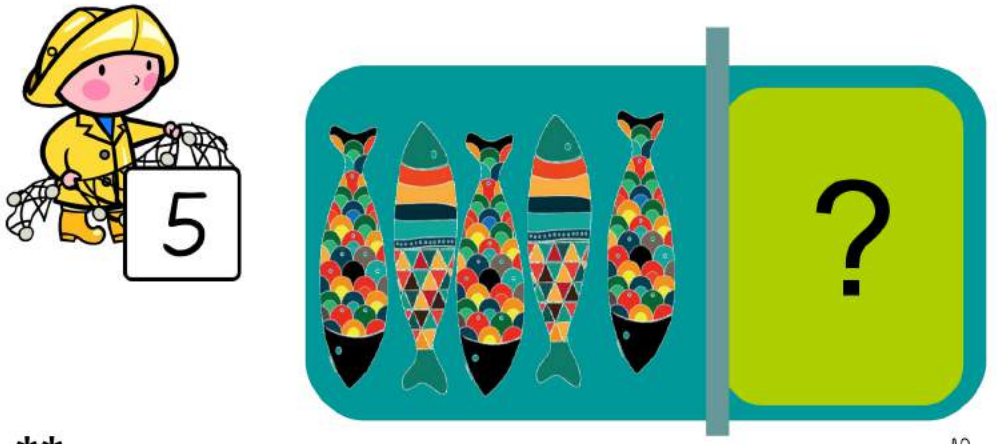

Nurvero

2
4
0

**

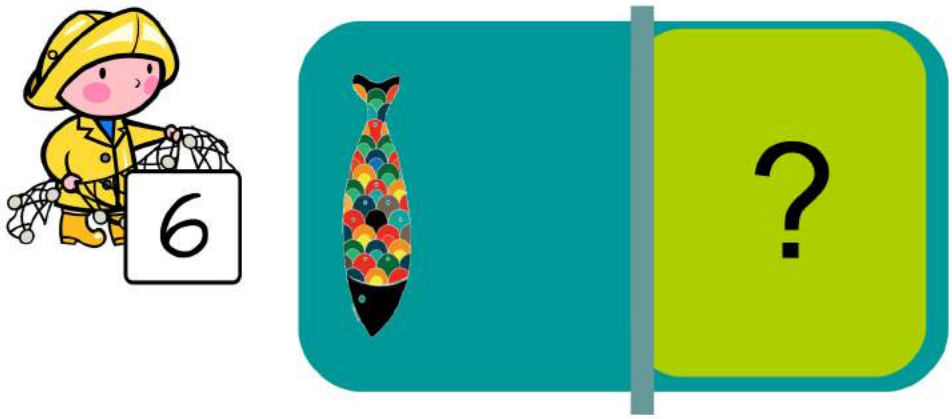

Nurvero

4
3
5

**

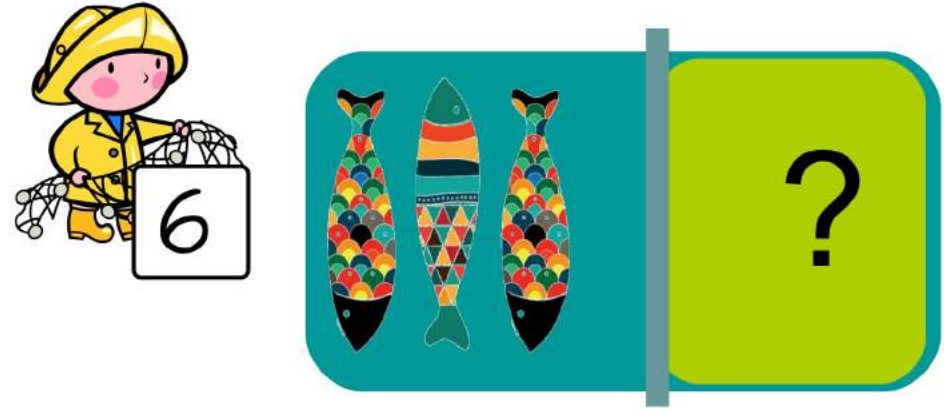

Nurvero

1
3
2

**

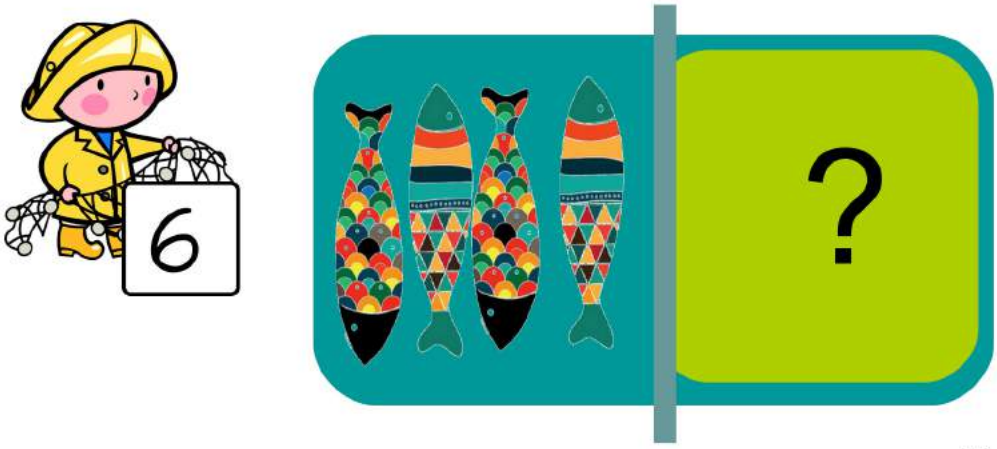

Nurvero

2
5
1

**

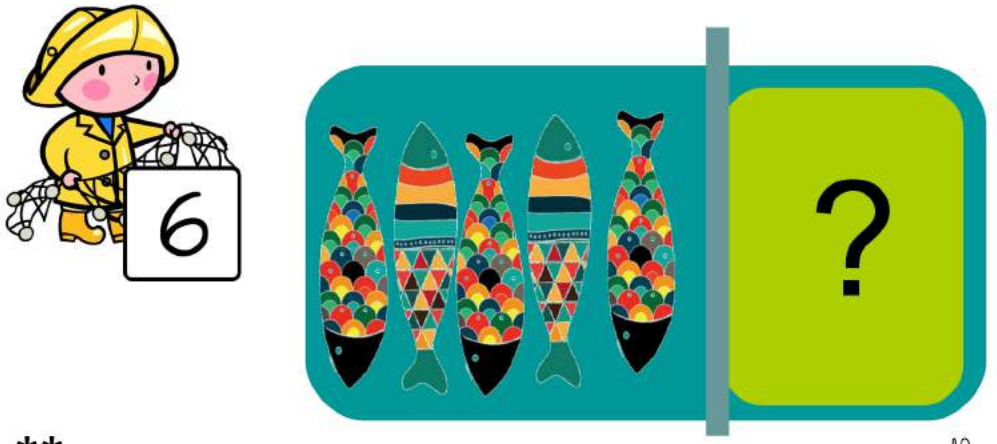

Nurvero

2
1
5

**

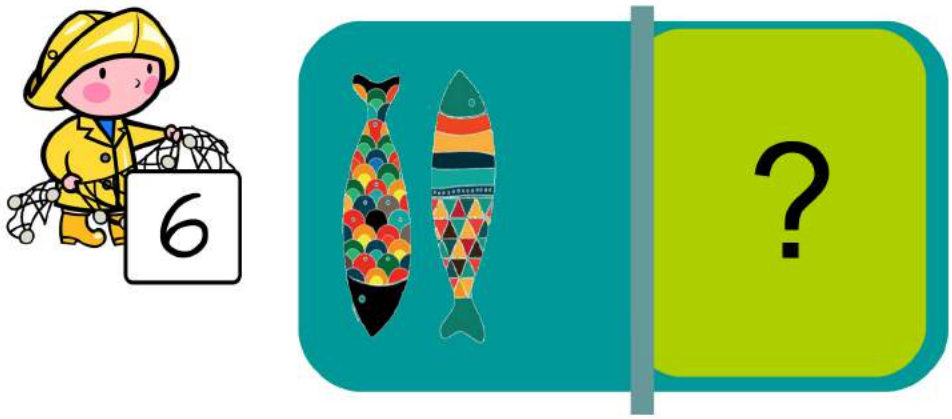

Nurvero

4
3
5

**

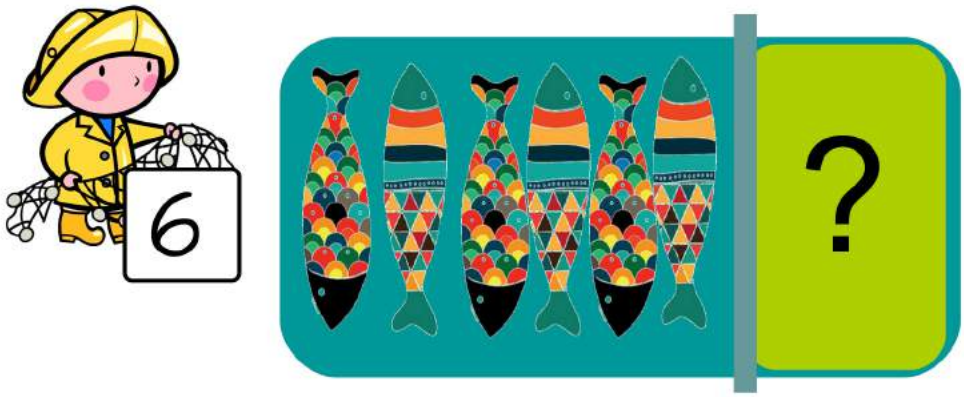

Nurvero

6
0
2

**

Nurvero