TRACER LES CHIFFRES

PRÉNOM : _____

Ecris.

1

2

3

4

5

6

7

8

9

0

COMPARER DES QUANTITÉS SOUS DIFFÉRENTES REPRÉSENTATIONS

Entoure la plus grande quantité.

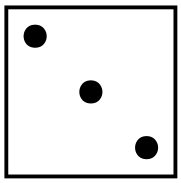	1
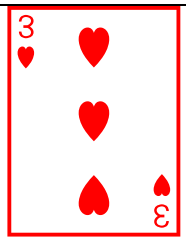	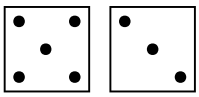
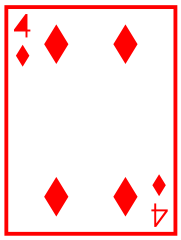	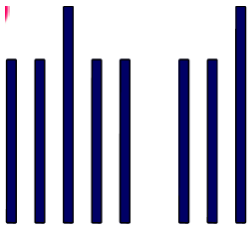

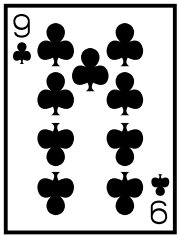	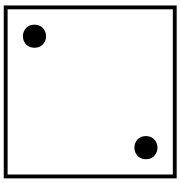
5	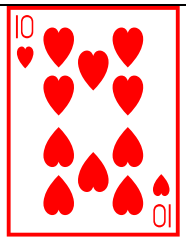
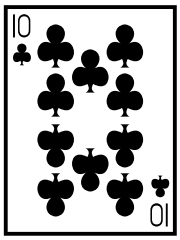	2

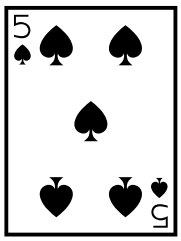
5
5

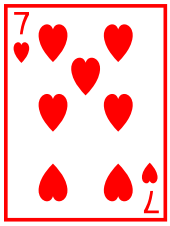
7
7

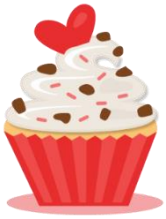

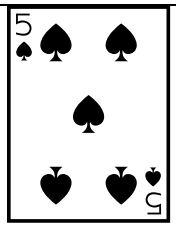
5
5

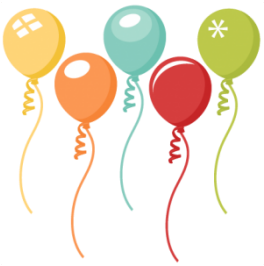

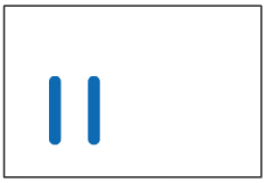

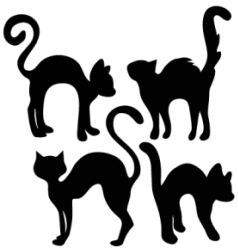

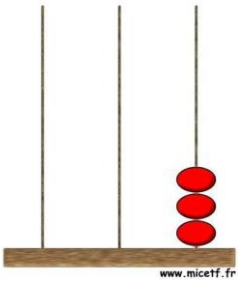
www.micetf.fr

6

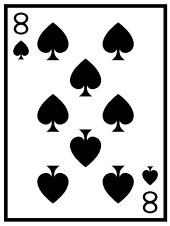
8
8

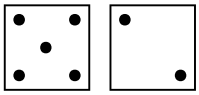

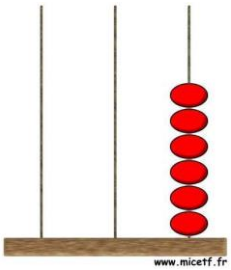
www.micetf.fr

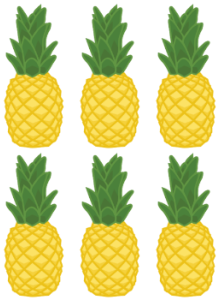

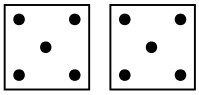

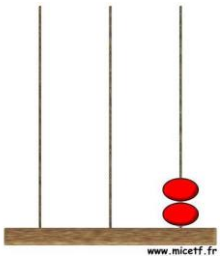
www.micetf.fr

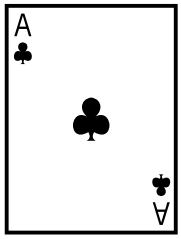
A
A

10

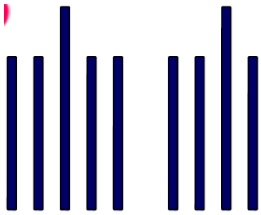

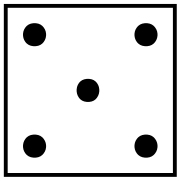

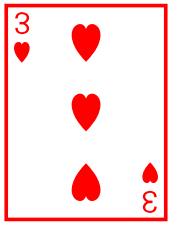
3
3

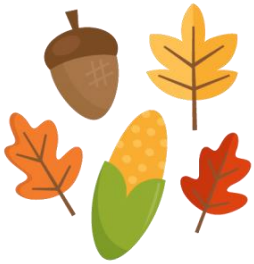

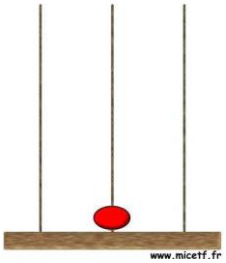
www.micetf.fr

7

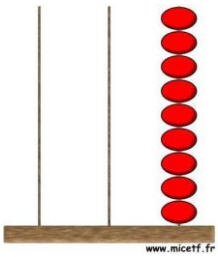
www.micetf.fr

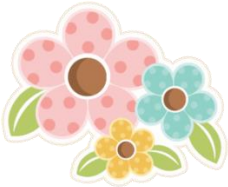

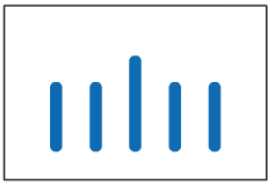

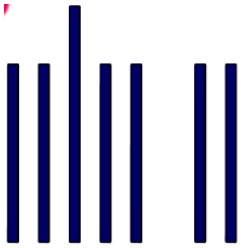

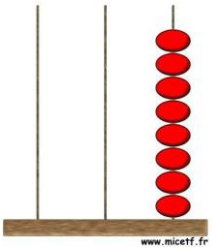
www.micetf.fr