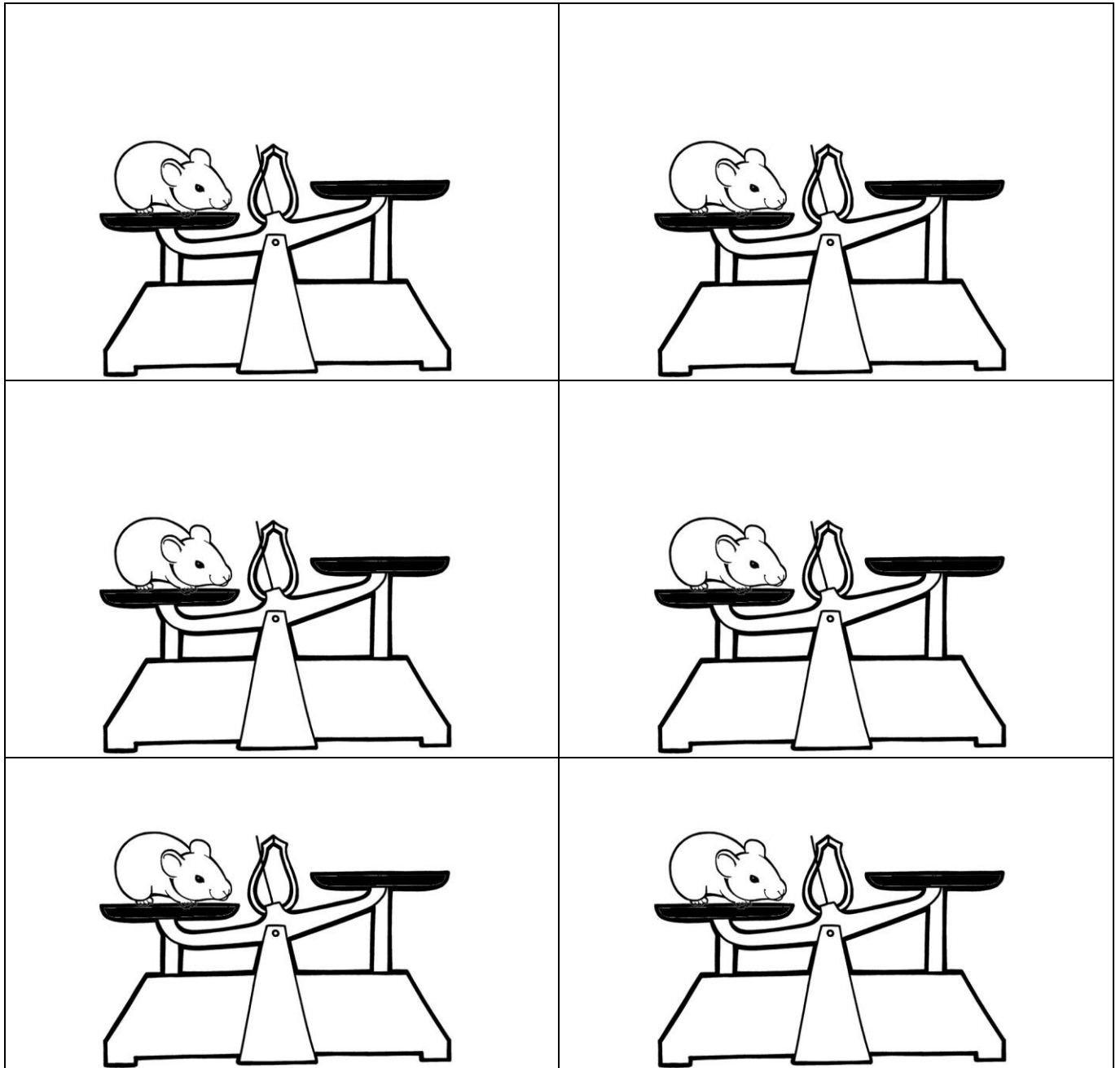


Pesons et mesurons Craquotte notre Hamster.

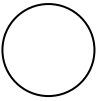
NOUS PESONS CRAQUOTTE

1) Craquotte est plus lourde que...




Date : _____
Grandeurs

Prénom : _____

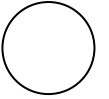


2) Craquette est plus légère que...

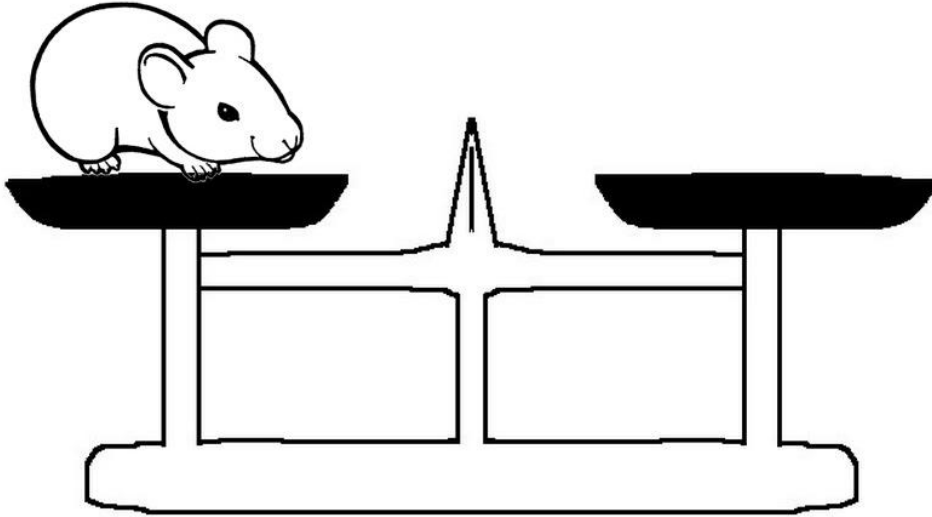


Date : _____
Grandeurs

Prénom : _____



3) Combien de sucres vas-tu mettre dans la balance pour qu'elle soit en équilibre ?



Craquotte = sucres.


4) Colorie le dessin correct.



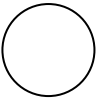
Craquotte est plus légère que le kilo.











Craquotte est plus lourde que le kilo.

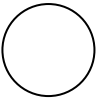


Craquotte pèse un kilo.



5) Colorie les animaux qui sont plus lourds que moi.





NOUS MESURONS CRAQUOTTE.




1. Avec une gomme.

Craquette = _____



2. Avec 1 crayon.

Craquette = _____



3. Avec 1 capuchon de tube de colle.

Craquette = _____



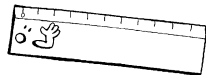
4. Avec un taille-crayons.

Craquette = _____



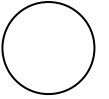
5. Avec une latte.

Craquette = _____ centimètres



Date : _____
Grandeurs

Prénom : _____



2. Cherche dans la classe et dessine.

5 objets plus grands que Craquotte.

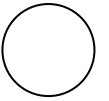


5 objets plus petits que Craquotte.



Date : _____
Grandeurs

Prénom : _____



ANNEXE

