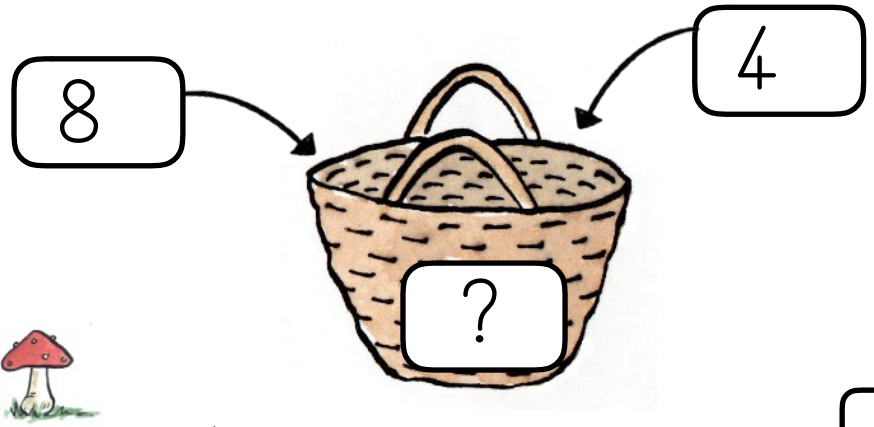

Résous cette situation

Nurvero - illustration V Hurtrelle

1

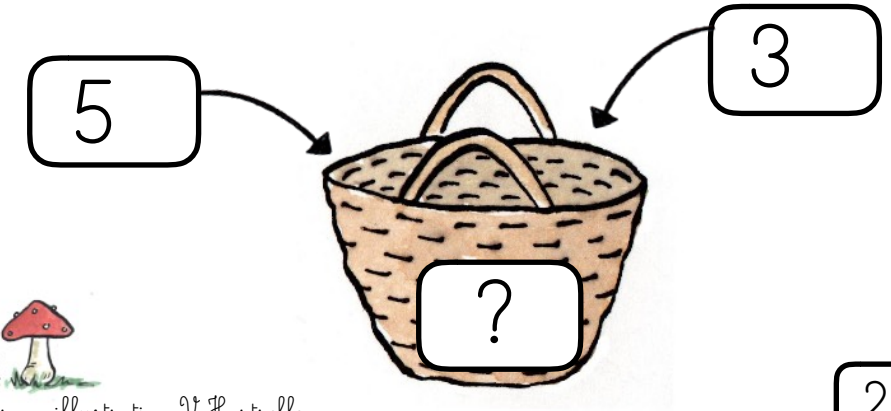

Résous cette situation

Nurvero - illustration V Hurtrelle

2

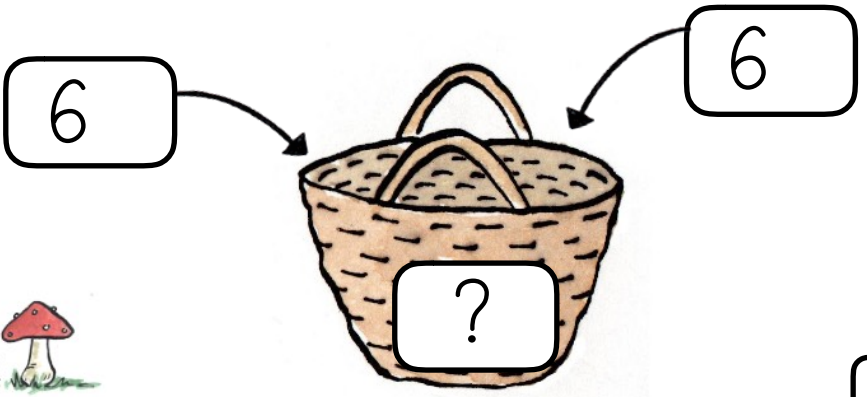

Résous cette situation

Nurvero - illustration V Hurtrelle

3

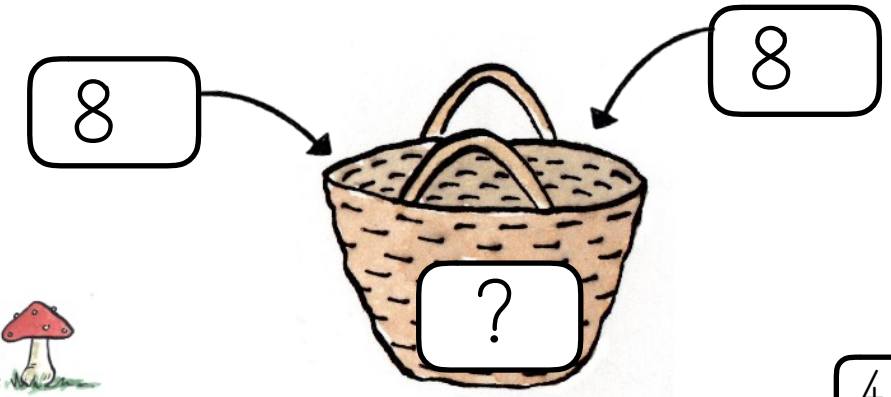

Résous cette situation

Nurvero - illustration V Hurtrelle

4

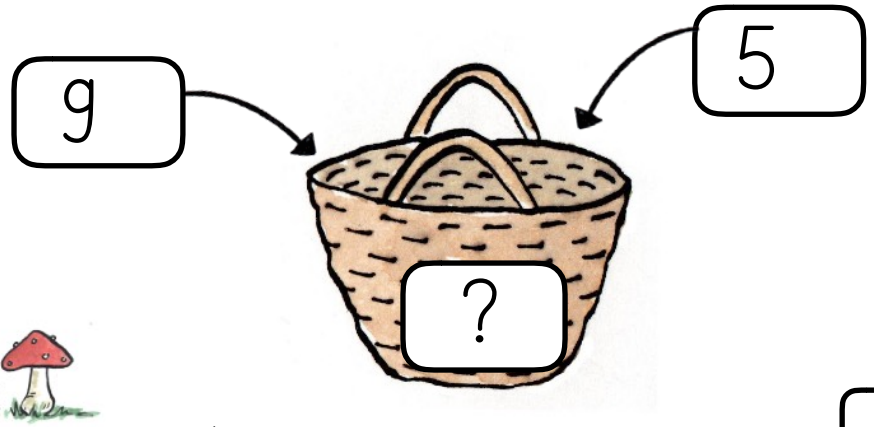

Résous cette situation

Nurvero - illustration V Hurtrelle

5

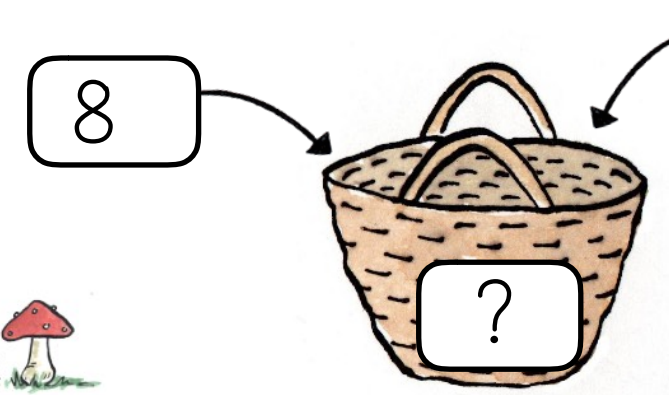

Résous cette situation

Nurvero - illustration V Hurtrelle

6

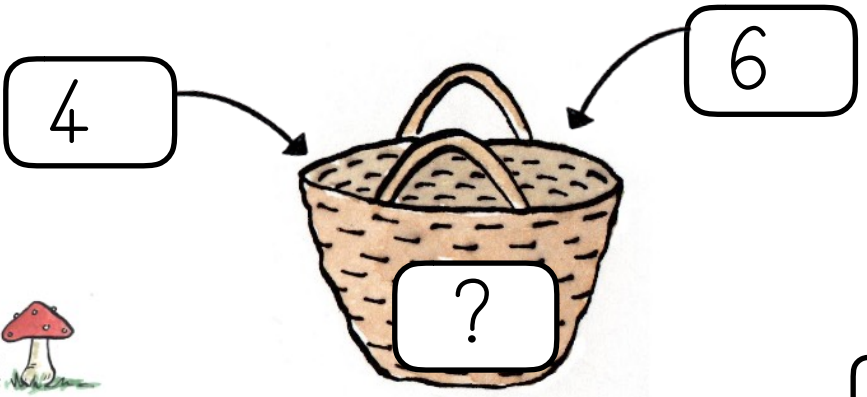

Résous cette situation

Nurvero - illustration V Hurtrelle

6

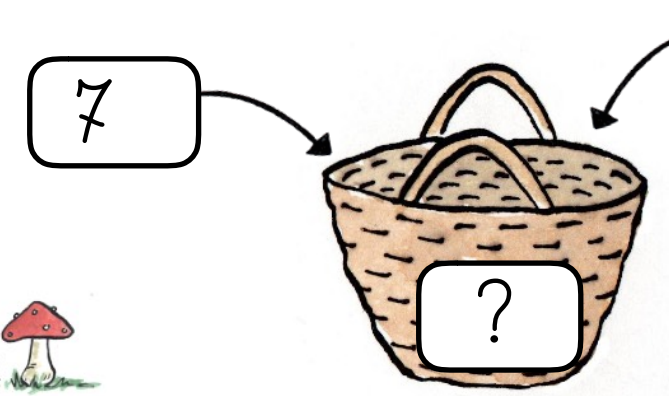

Résous cette situation

Nurvero - illustration V Hurtrelle

8

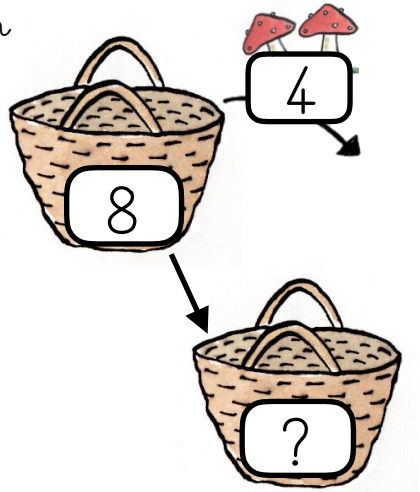

Résous cette situation

Nurvero - illustration V Hurtrelle

9

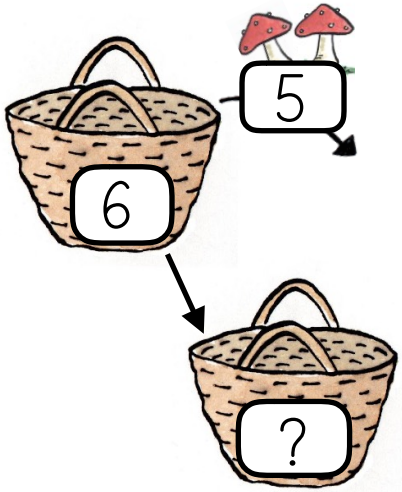

Résous cette situation

Nurvero - illustration V Hurtrelle

10

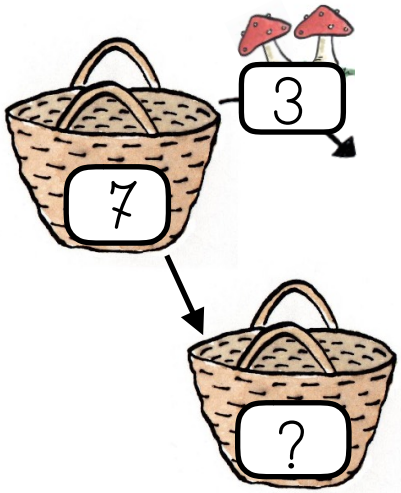

Résous cette situation

Nurvero - illustration V Hurtrelle

11

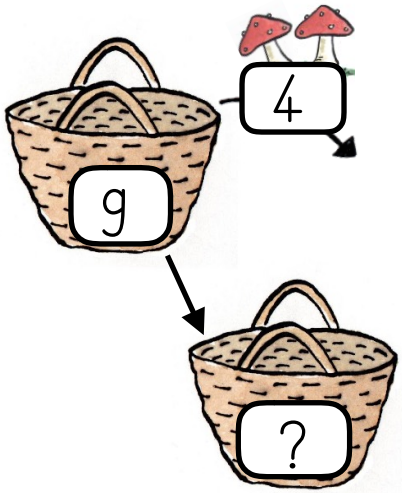

Résous cette situation

Nurvero - illustration V Hurtrelle

12

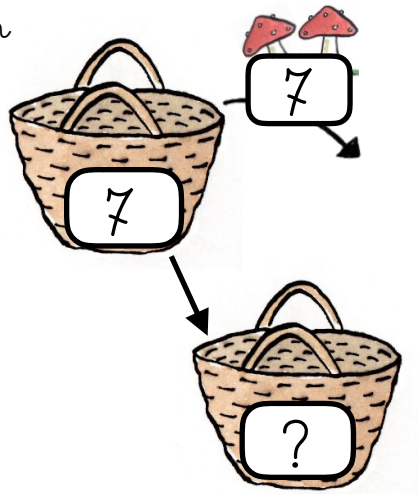

Résous cette situation

Nurvero - illustration V Hurtrelle

13

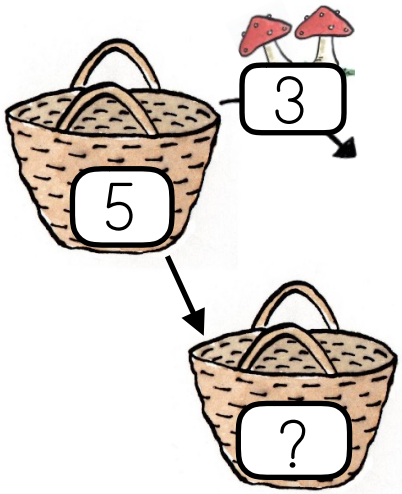

Résous cette situation

Nurvero - illustration V Hurtrelle

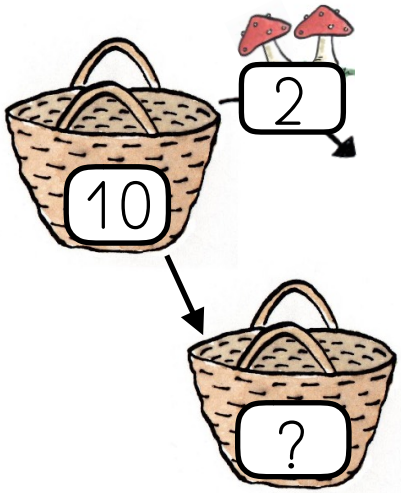

14

Résous cette situation

Nurvero - illustration V Hurtrelle

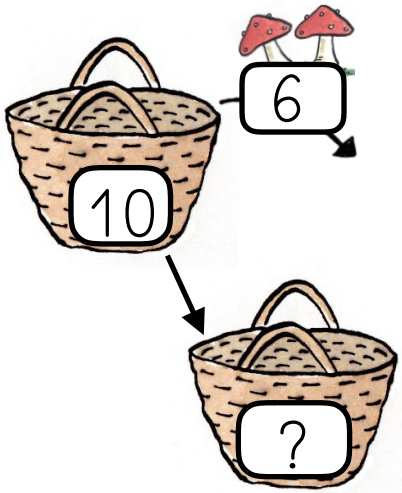

15

Résous cette situation

Nurvero - illustration V Hurtrelle

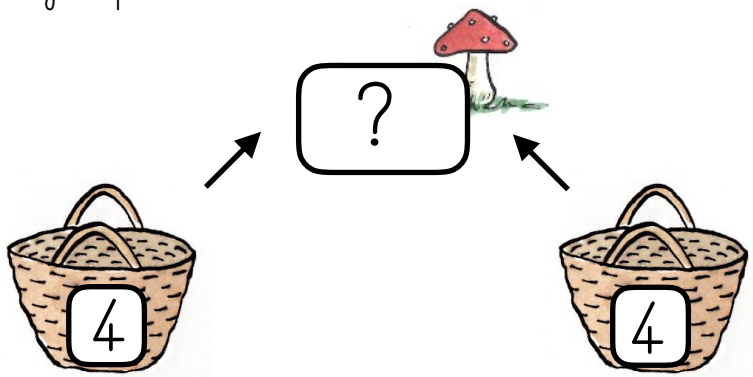

16

Partage équitablement

Nurvero - illustration V Hurtrelle

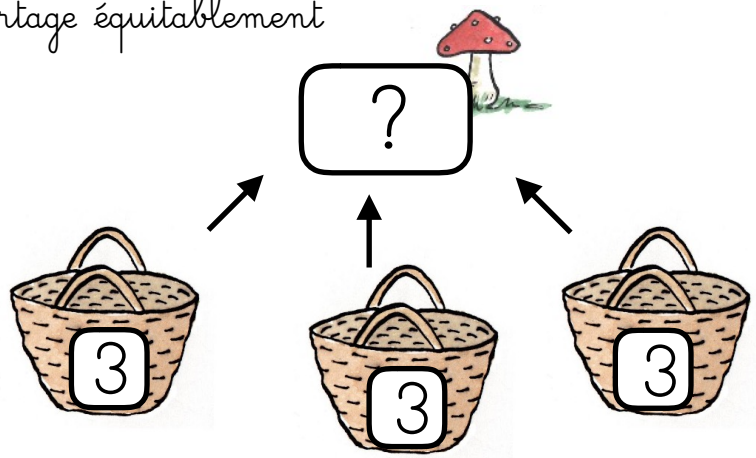

17

Partage équitablement

Nurvero - illustration V Hurtrelle

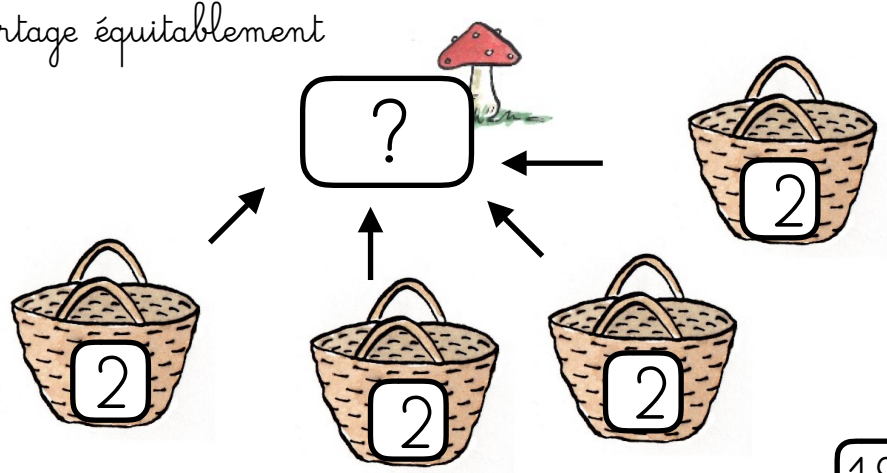

18

Partage équitablement

Nurvero - illustration V Hurtrelle

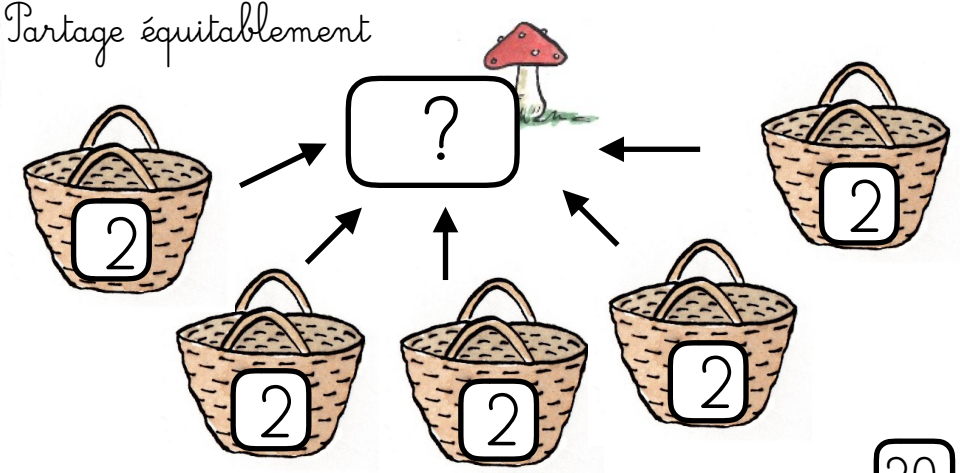

19

Partage équitablement

Nurvero - illustration V Hurtrelle

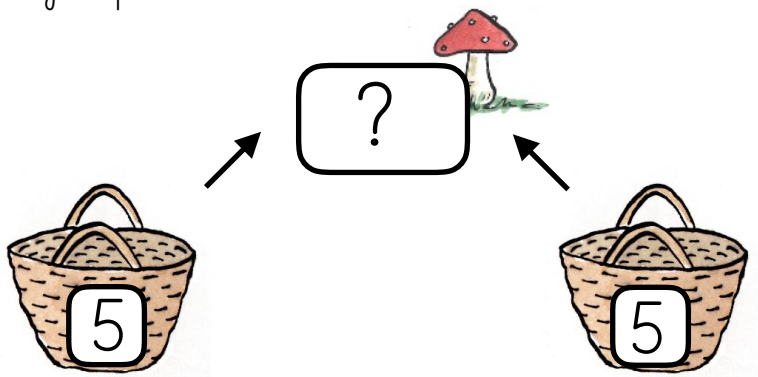

20

Partage équitablement

Nurvero - illustration V Hurtrelle

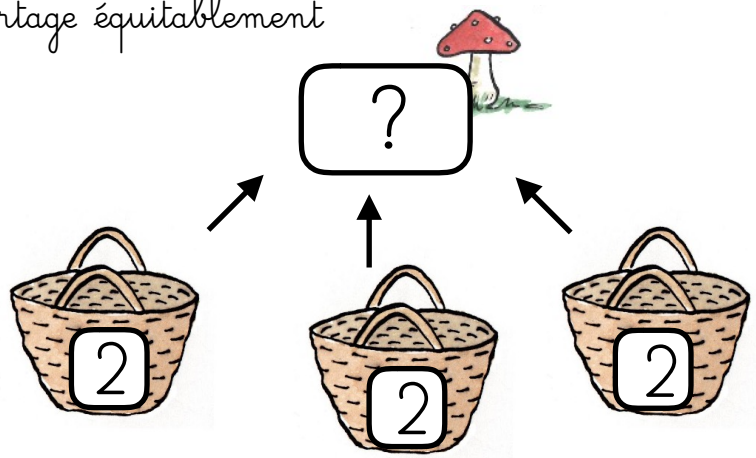

21

Partage équitablement

Nurvero - illustration V Hurtrelle

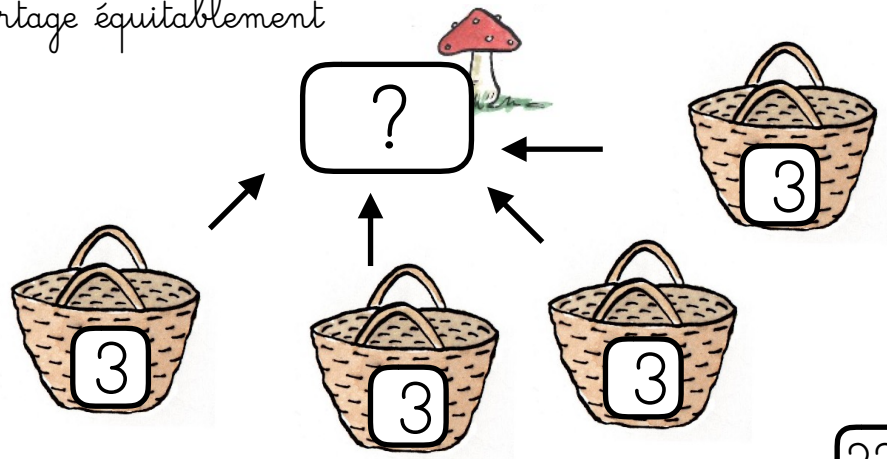

22

Partage équitablement

Nurvero - illustration V Hurtrelle

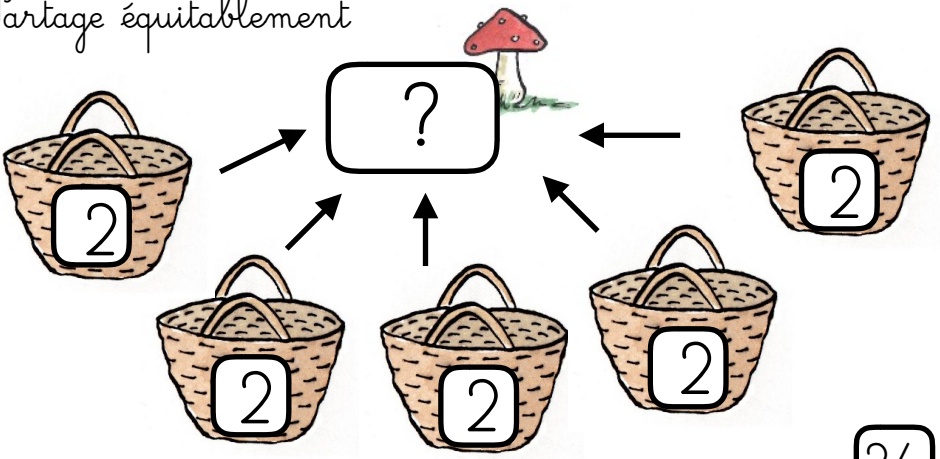

23

Partage équitablement

Nurvero - illustration V Hurtrelle

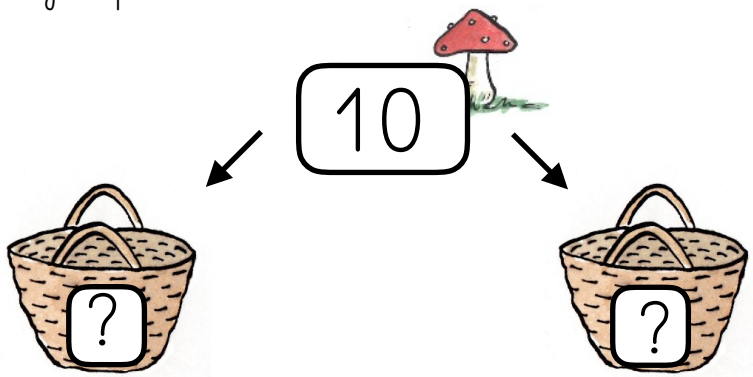

24

Partage équitablement

Nurvero - illustration V Hurtrelle

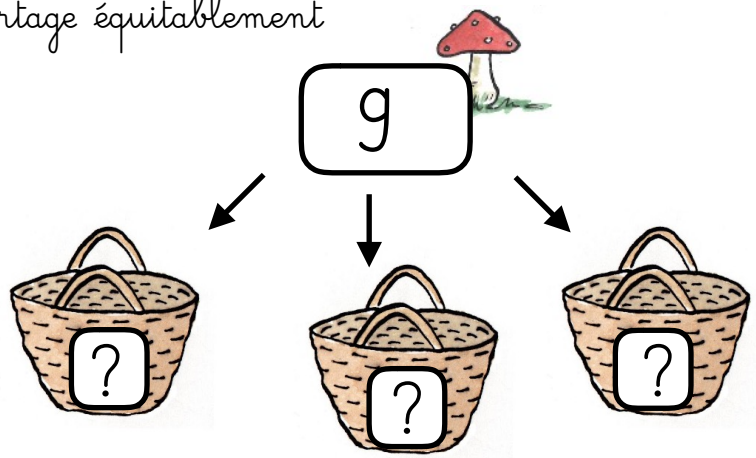

25

Partage équitablement

Nurvero - illustration V Hurtrelle

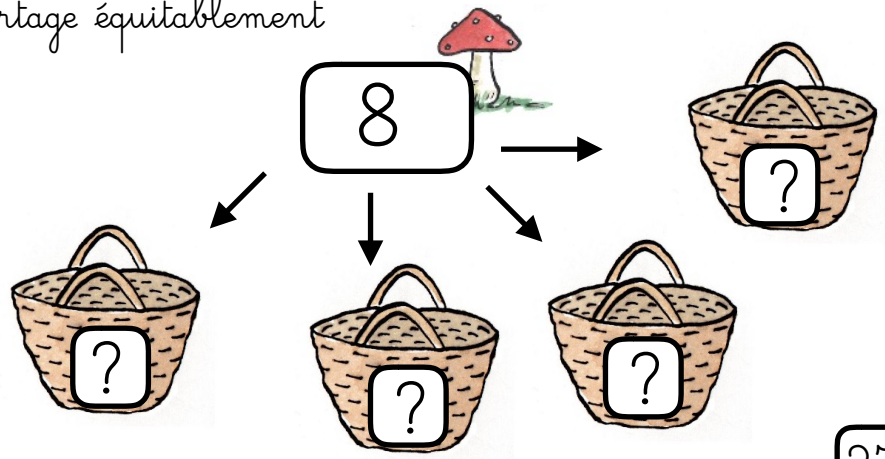

26

Partage équitablement

Nurvero - illustration V Hurtrelle

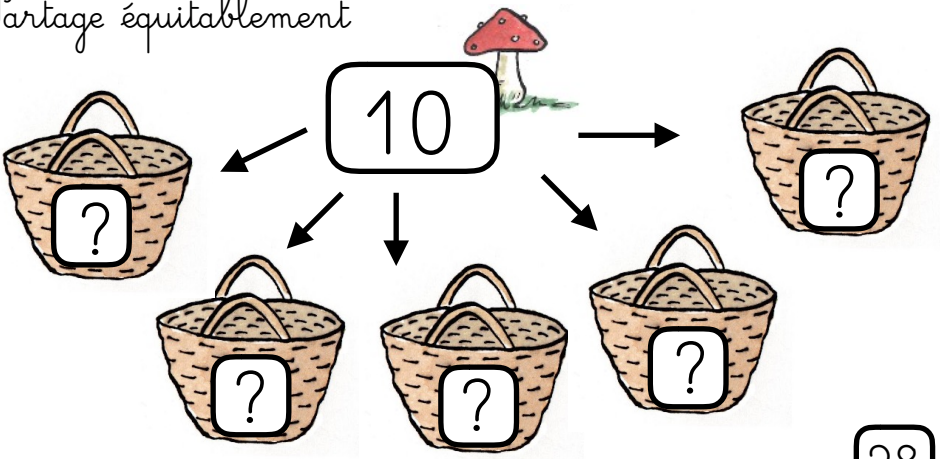

27

Partage équitablement

Nurvero - illustration V Hurtrelle

28

Partage équitablement

8

? ?

Nurvero - illustration V Hurtrelle

29

Partage équitablement

6

? ? ?

Nurvero - illustration V Hurtrelle

30

Partage équitablement

16

? ? ? ? ?

Nurvero - illustration V Hurtrelle

31

Partage équitablement

15

? ? ? ? ? ?

Nurvero - illustration V Hurtrelle

32

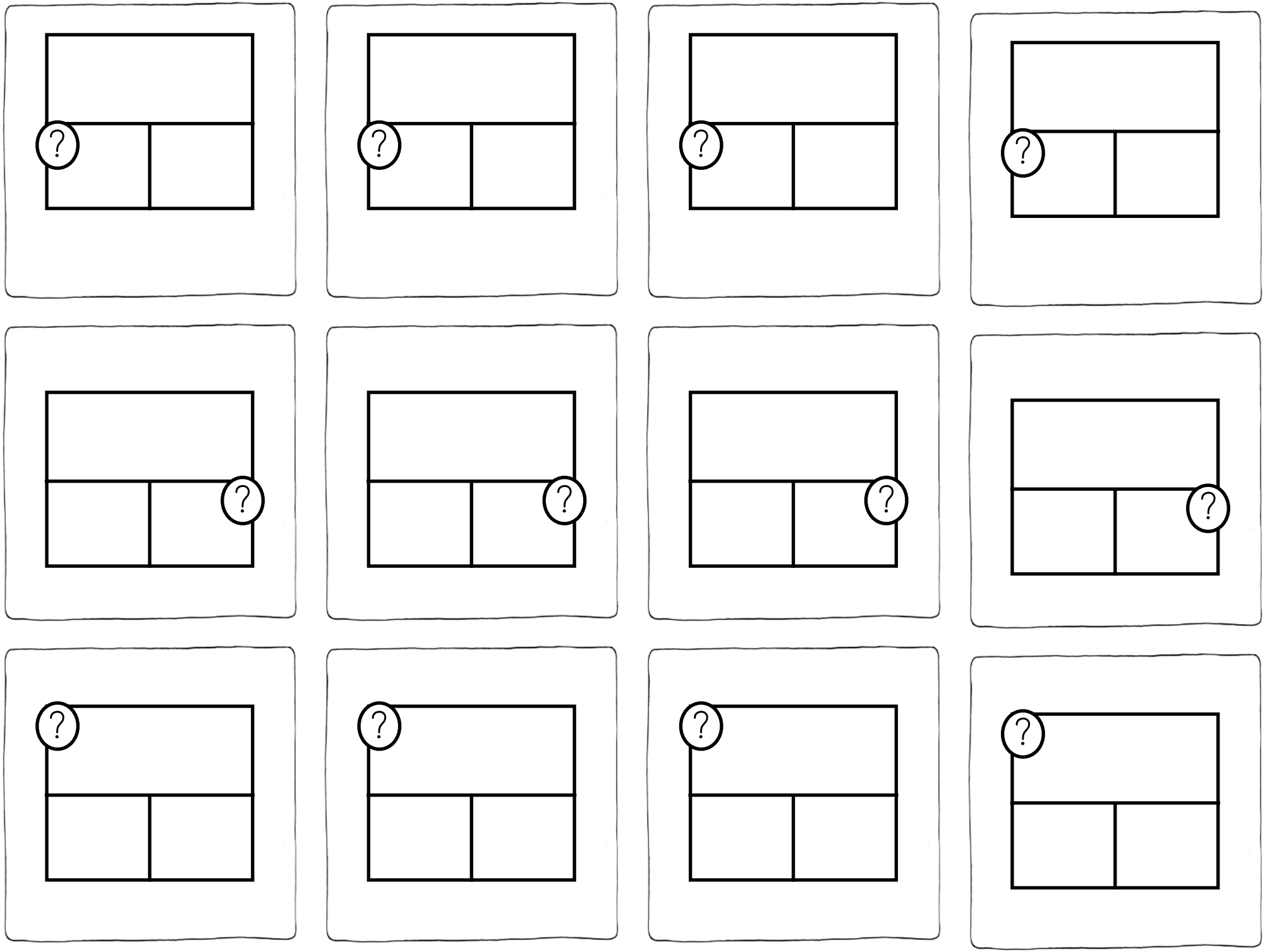

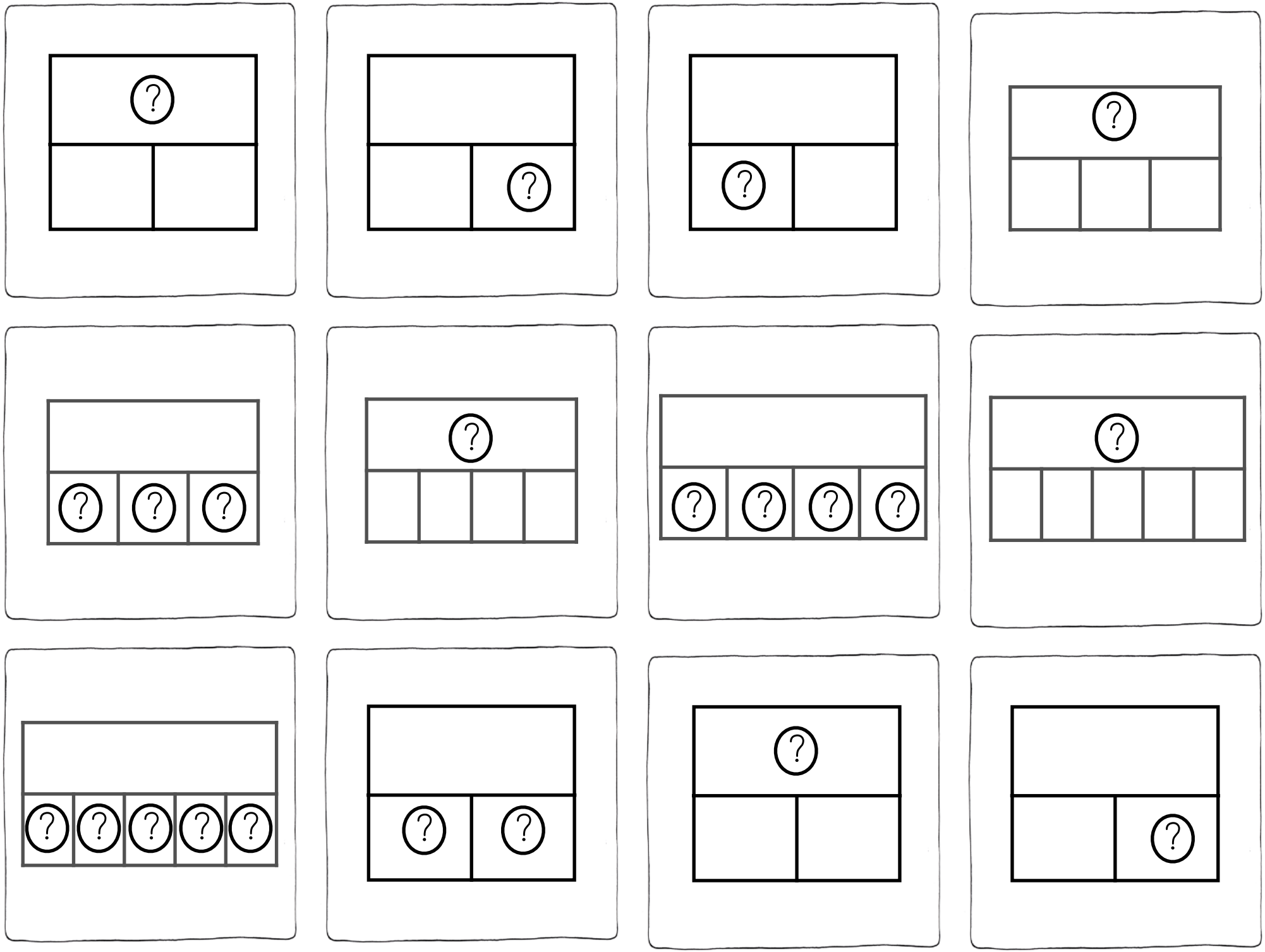

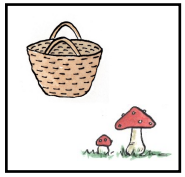

Résolution de problèmes
De l'image à la représentation mathématique

P 1

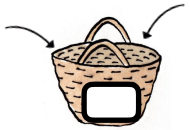

Résoudre une situation additive

1	2	3	4
5	6	7	8

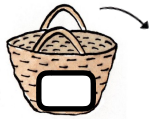

Résoudre une situation soustractive

9	10	11	12
13	14	15	16

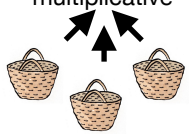

Résoudre une situation multiplicative

17	18	19	20
21	22	23	24

Résoudre une situation de partage

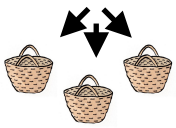

25	26	27	28
29	30	31	32

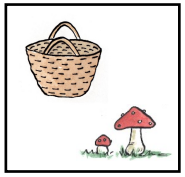

Résolution de problèmes
De l'image à la représentation mathématique

P 1

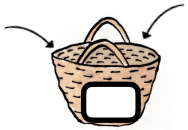

Résoudre une situation additive

1	2	3	4
5	6	7	8

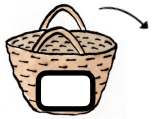

Résoudre une situation soustractive

9	10	11	12
13	14	15	16

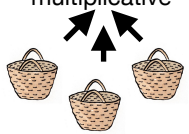

Résoudre une situation multiplicative

17	18	19	20
21	22	23	24

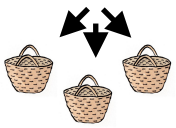

Résoudre une situation de partage

25	26	27	28
29	30	31	32