LES FRACTIONS CM2

	Colorie la fraction indiquée	Nombre entier + fraction < 1	Encadre entre deux nombres entiers qui se suivent
$\frac{18}{8}$	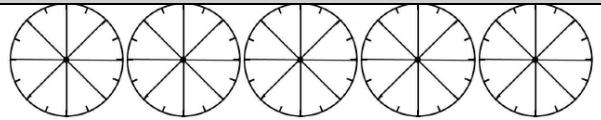	….. + ___	…… < $\frac{18}{8}$ < ……
$\frac{25}{6}$	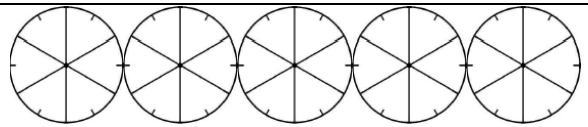		
$\frac{32}{10}$	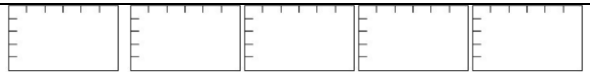		
$\frac{49}{10}$	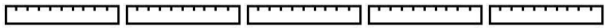		
$\frac{21}{5}$	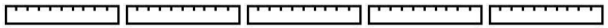		
$\frac{18}{4}$	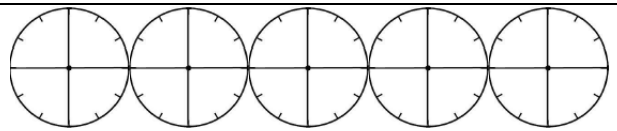		
$\frac{18}{4}$	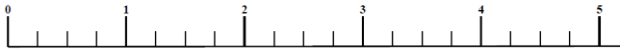		
$\frac{6}{4}$	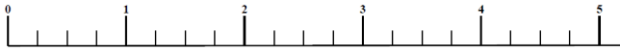		
$\frac{7}{3}$	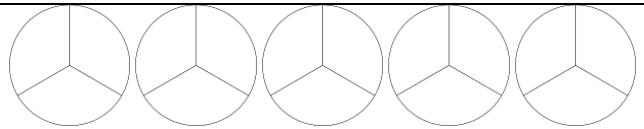		
$\frac{19}{5}$	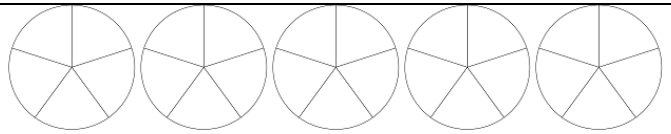		

LES FRACTIONS CM2

	Colorie la fraction indiquée	Nombre entier + fraction < 1	Encadre entre deux nombres entiers qui se suivent
	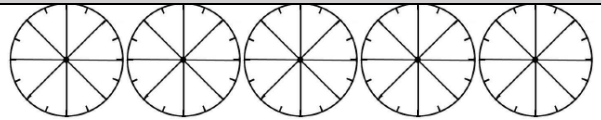	….. + ___	…… < ___ < ……
	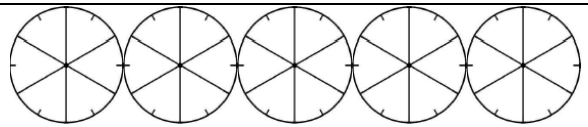		
	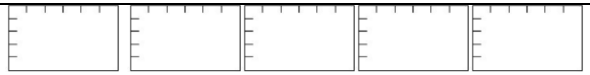		
	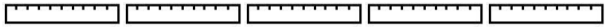		
	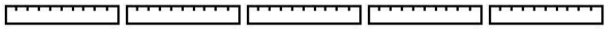		
	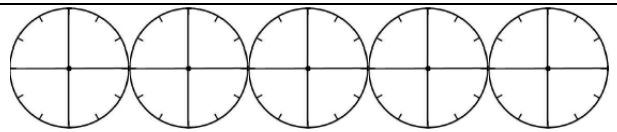		
	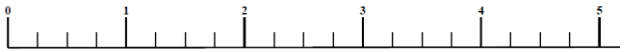		
	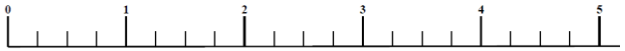		
	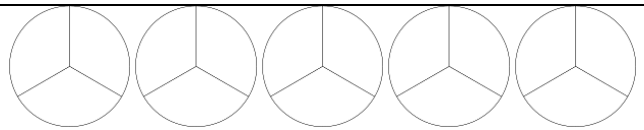		
	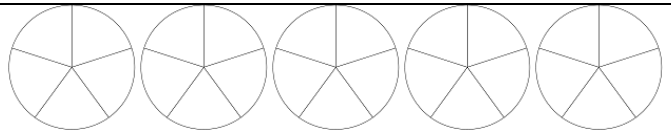		