Colorie les nombres et leur nuage . Entoure le nombre mystère.

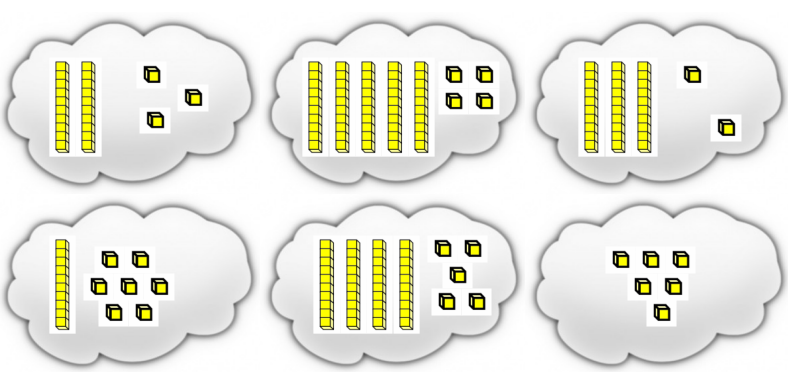

45 17 23 32 6 60 54

http://chezlulu.eklablog.fr

Colorie les nombres et leur nuage . Entoure le nombre mystère.

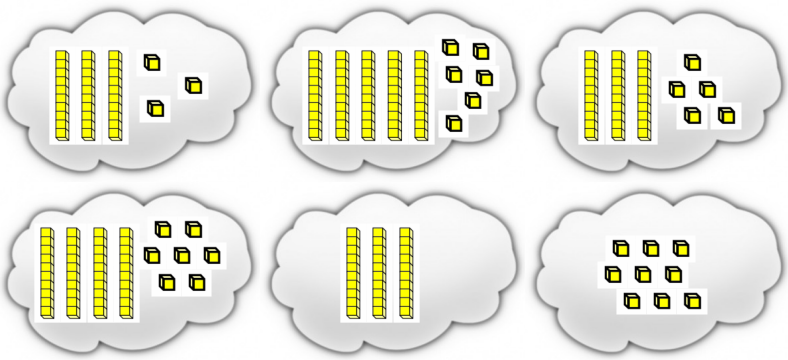

45 47 9 30 56 33 35

http://chezlulu.eklablog.fr

Colorie les nombres et leur nuage . Entoure le nombre mystère.

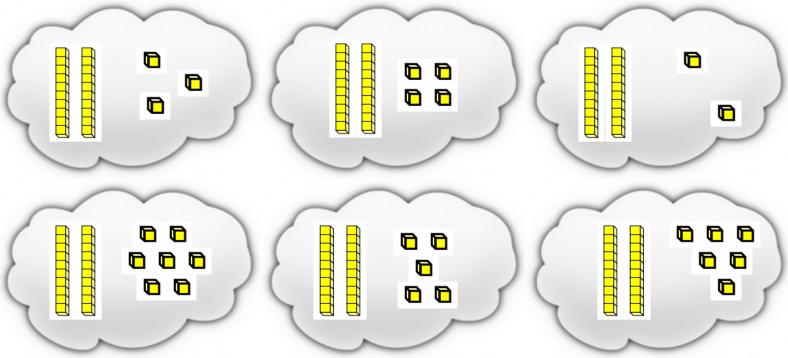

25 27 23 24 26 22 28

http://chezlulu.eklablog.fr

Colorie les nombres et leur nuage . Entoure le nombre mystère.

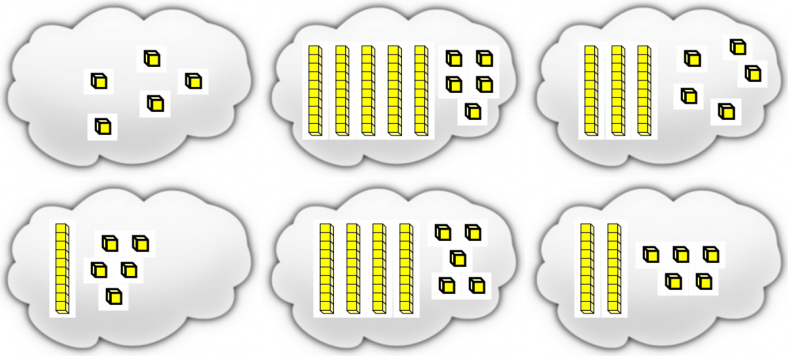

45 15 35 65 5 55 25

http://chezlulu.eklablog.fr

Colorie les nombres et leur nuage . Entoure le nombre mystère.

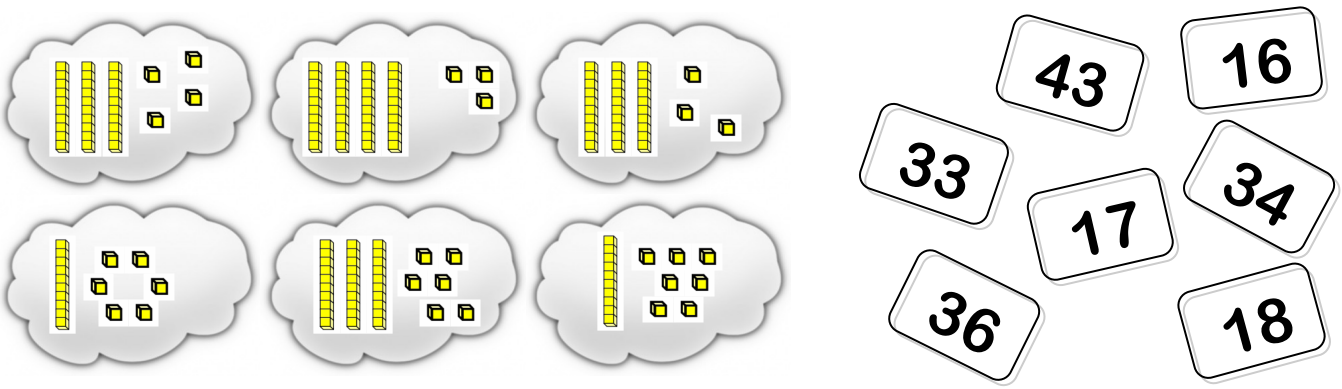

http://chezlulu.eklablog.fr

Colorie les nombres et leur nuage . Entoure le nombre mystère.

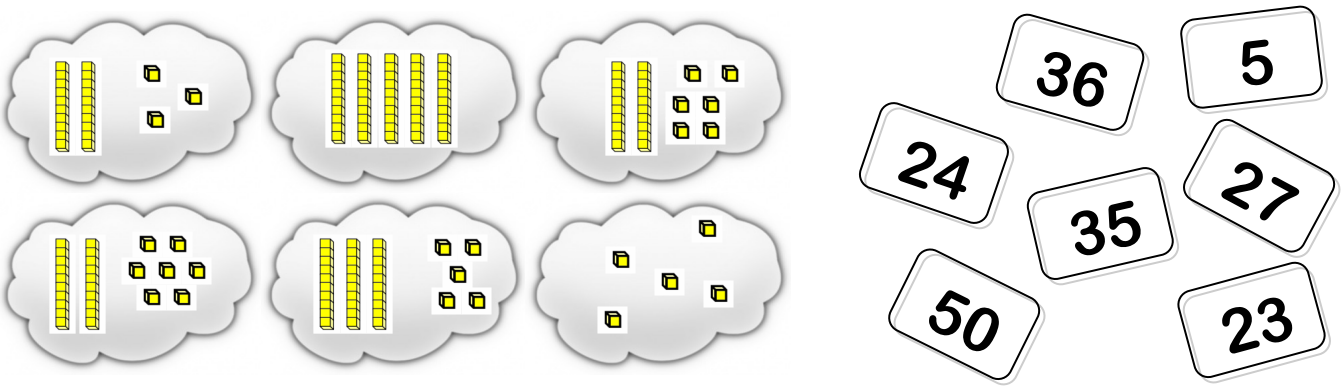

http://chezlulu.eklablog.fr

Colorie les nombres et leur nuage . Entoure le nombre mystère.

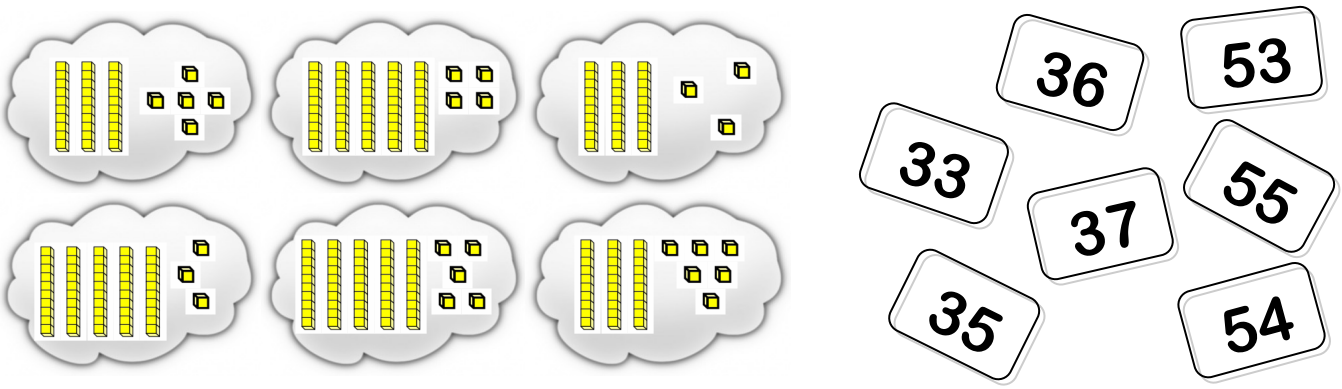

http://chezlulu.eklablog.fr

Colorie les nombres et leur nuage . Entoure le nombre mystère.

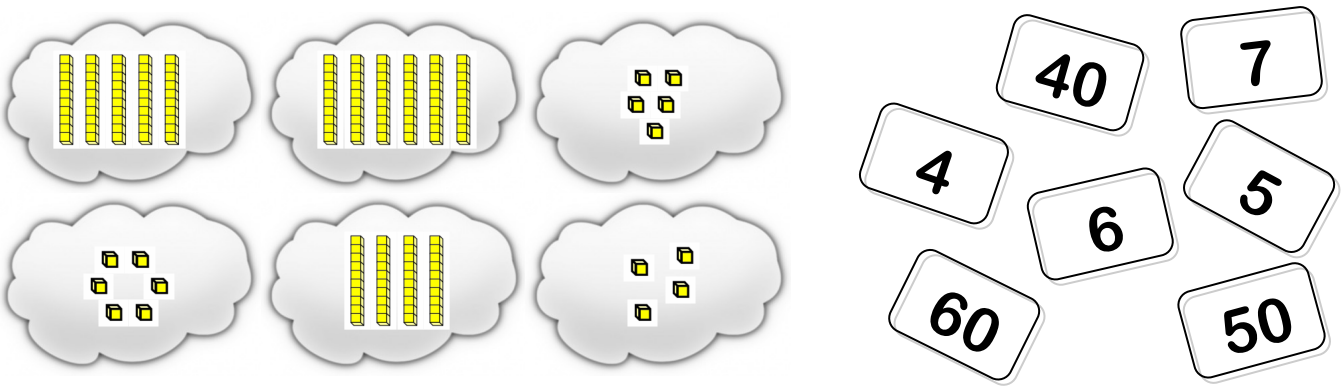

http://chezlulu.eklablog.fr

Colorie les nombres et leur nuage . Entoure le nombre mystère.

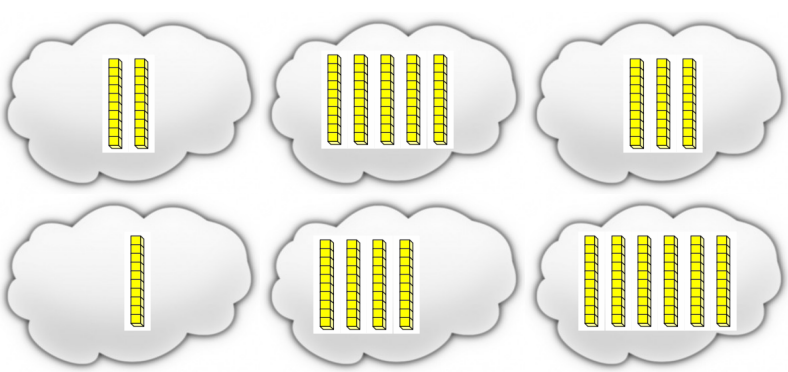

40 70 20 10 30 60 50

http://chezlulu.eklablog.fr

Colorie les nombres et leur nuage . Entoure le nombre mystère.

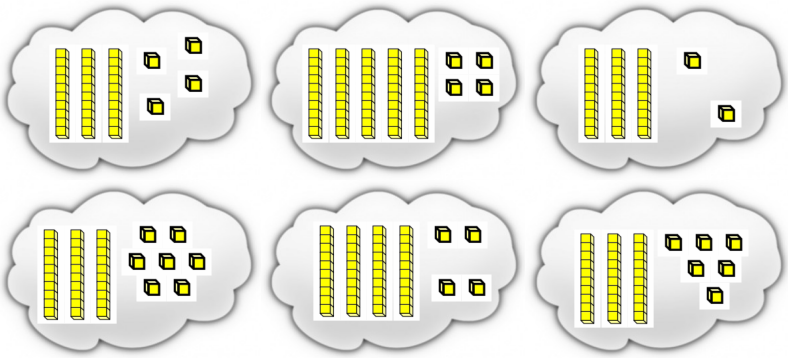

44 37 23 36 32 54 34

http://chezlulu.eklablog.fr

Colorie les nombres et leur nuage . Entoure le nombre mystère.

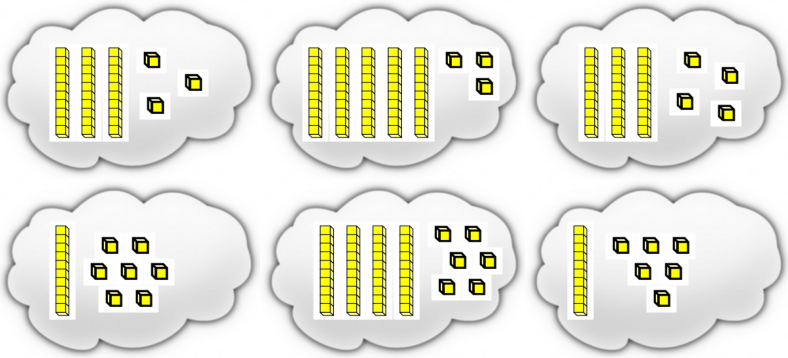

34 17 53 46 33 16 54

http://chezlulu.eklablog.fr

Colorie les nombres et leur nuage . Entoure le nombre mystère.

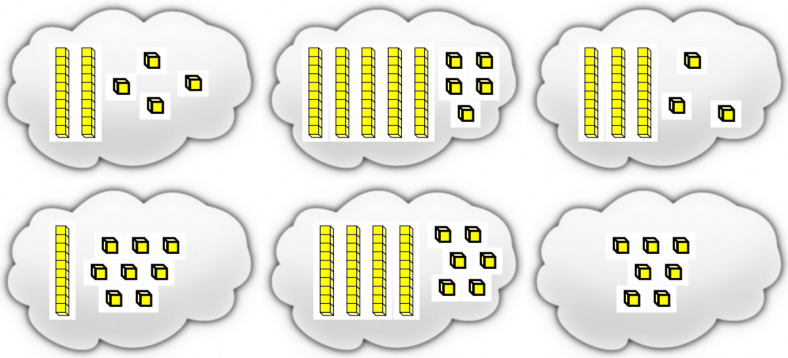

46 18 24 7 33 70 55

http://chezlulu.eklablog.fr

Colorie les nombres et leur nuage . Entoure le nombre mystère.

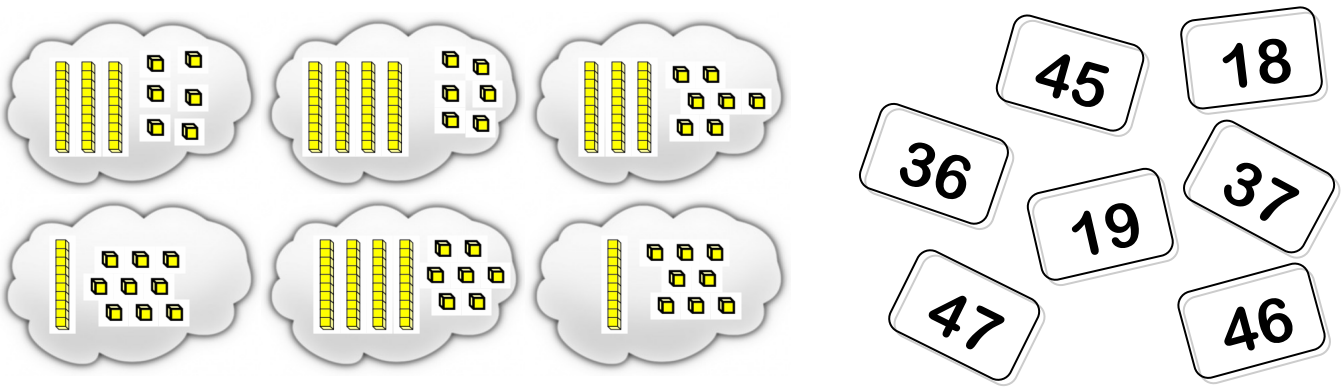

http://chezlulu.eklablog.fr

Colorie les nombres et leur nuage . Entoure le nombre mystère.

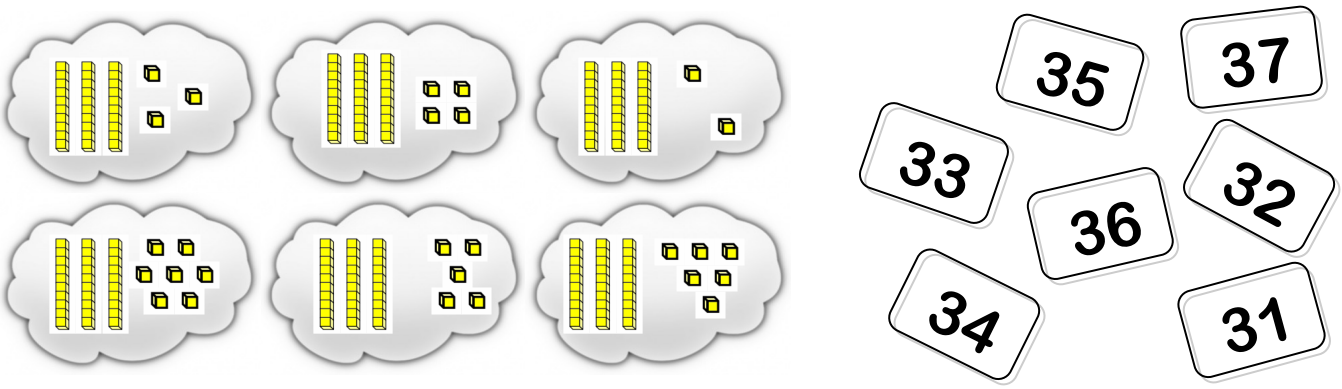

http://chezlulu.eklablog.fr

Colorie les nombres et leur nuage . Entoure le nombre mystère.

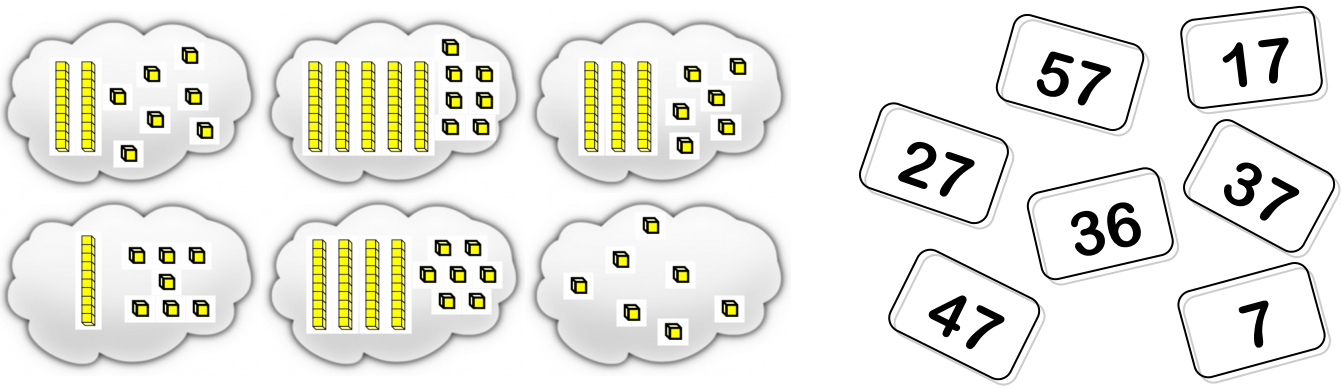

http://chezlulu.eklablog.fr

Colorie les nombres et leur nuage . Entoure le nombre mystère.

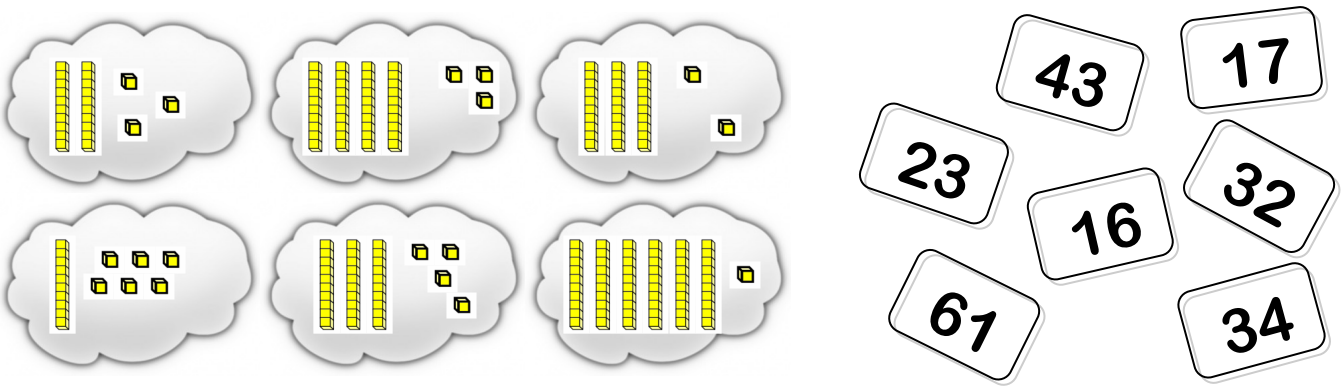

http://chezlulu.eklablog.fr

Colorie les nombres et leur nuage . Entoure le nombre mystère.

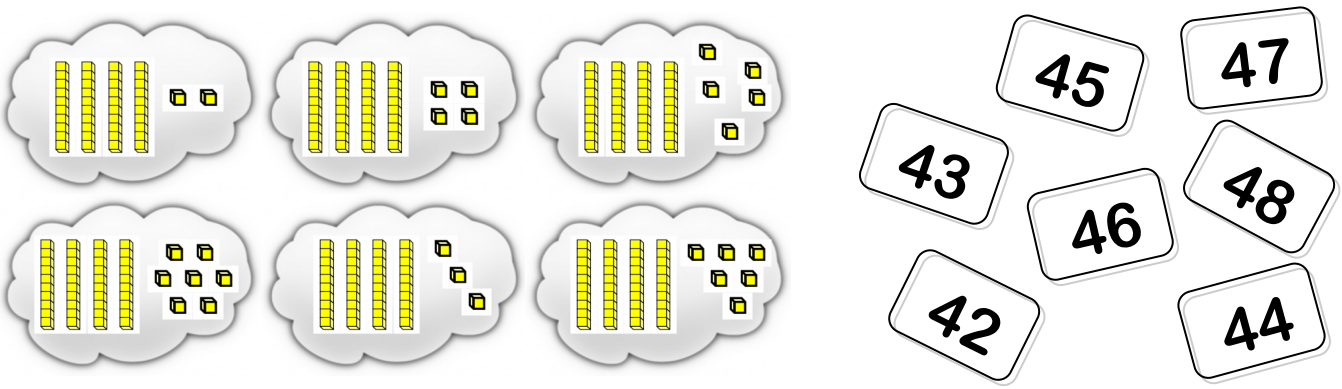

http://chezlulu.eklablog.fr

Colorie les nombres et leur nuage . Entoure le nombre mystère.

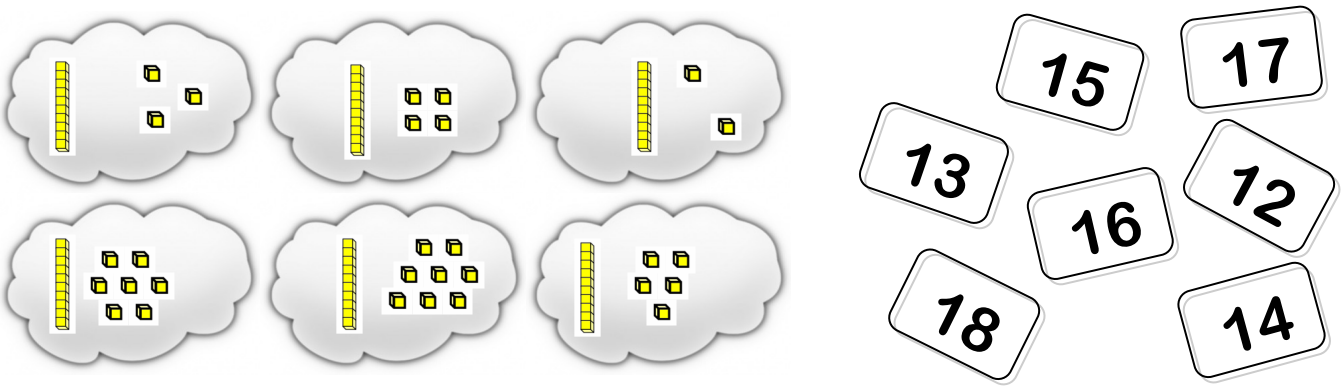

http://chezlulu.eklablog.fr

Colorie les nombres et leur nuage . Entoure le nombre mystère.

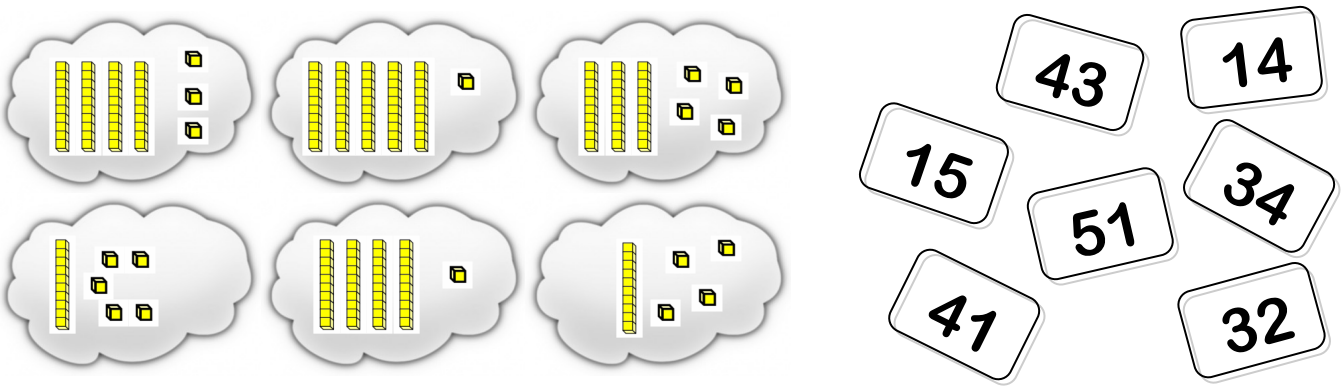

http://chezlulu.eklablog.fr

Colorie les nombres et leur nuage . Entoure le nombre mystère.

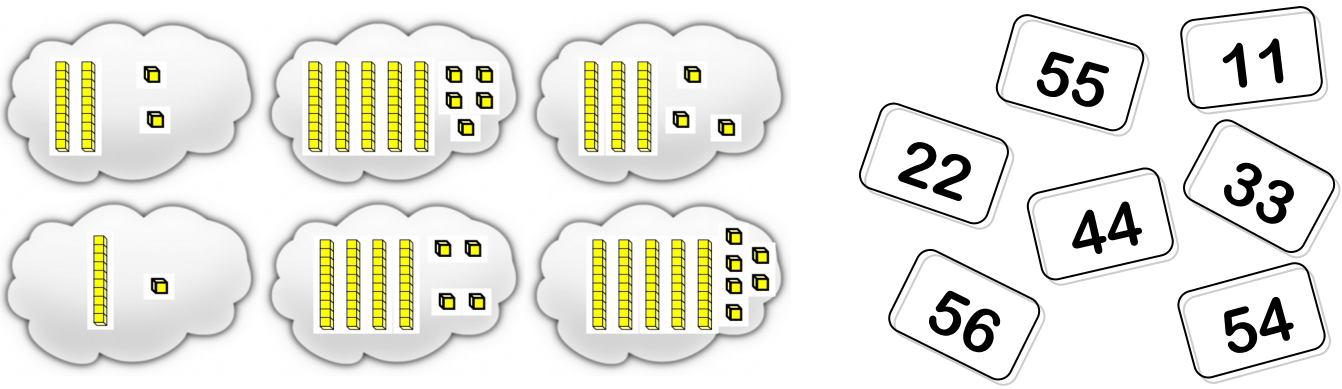

http://chezlulu.eklablog.fr

Colorie les nombres et leur nuage . Entoure le nombre mystère.

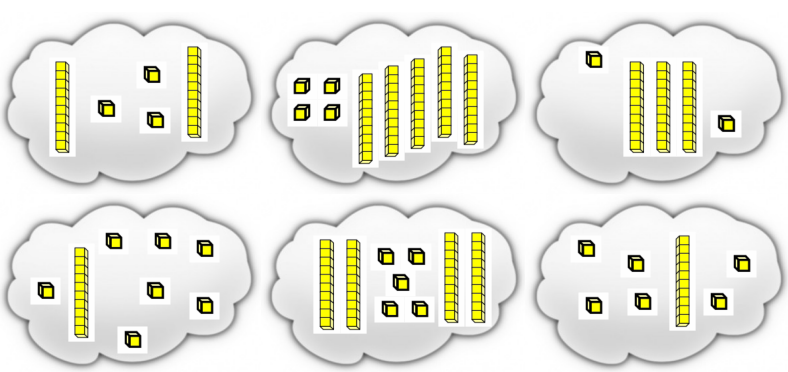

45 17 23 32 16 60 54

http://chezlulu.eklablog.fr

Colorie les nombres et leur nuage . Entoure le nombre mystère.

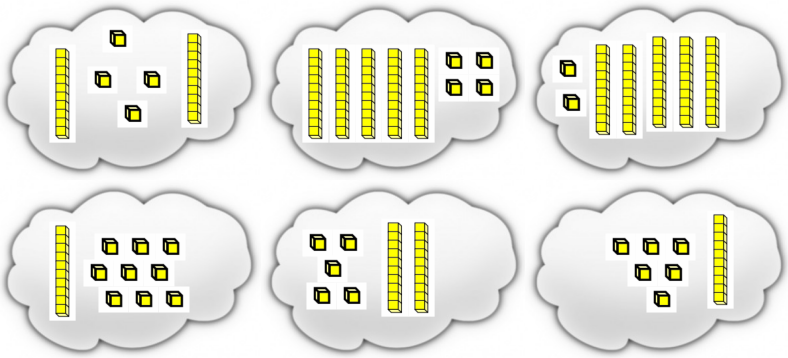

25 19 24 52 16 42 54

http://chezlulu.eklablog.fr

Colorie les nombres et leur nuage . Entoure le nombre mystère.

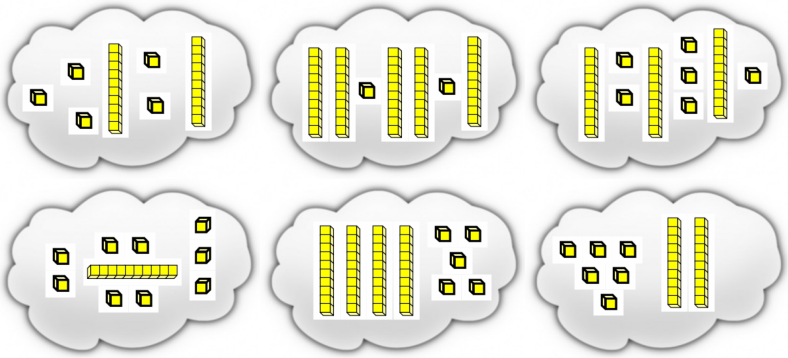

52 19 25 36 26 45 54

http://chezlulu.eklablog.fr

Colorie les nombres et leur nuage . Entoure le nombre mystère.

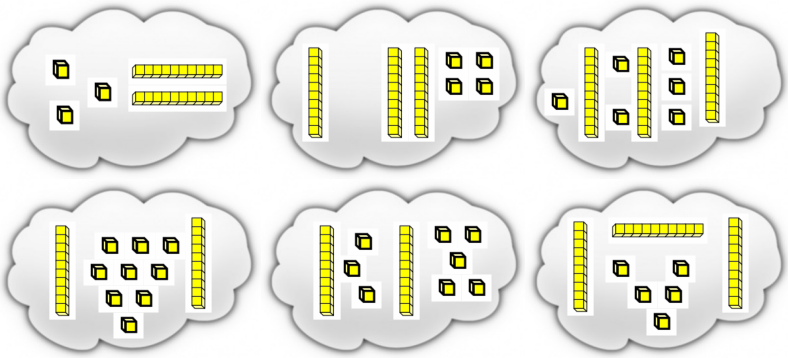

45 35 23 34 29 36 28

http://chezlulu.eklablog.fr

Ecris le nombre de cubes dans chaque nuage.

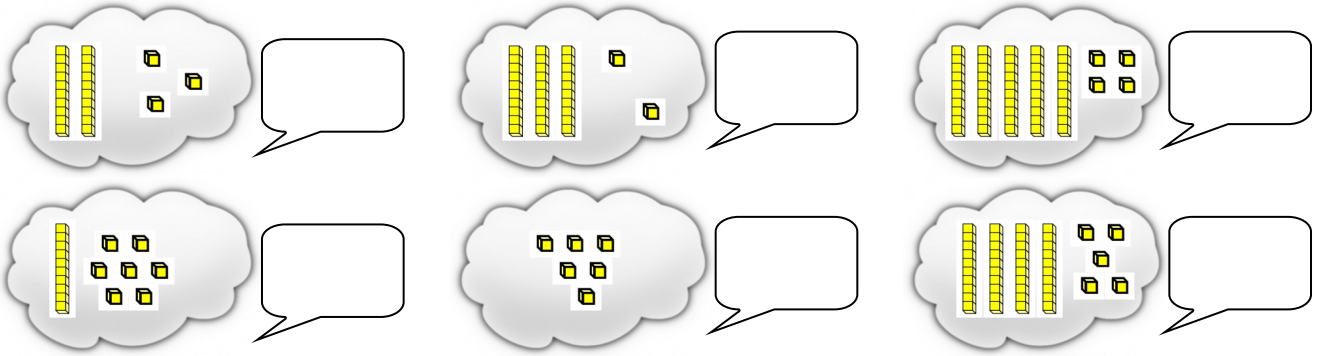

http://chezlulu.eklablog.fr

Ecris le nombre de cubes dans chaque nuage.

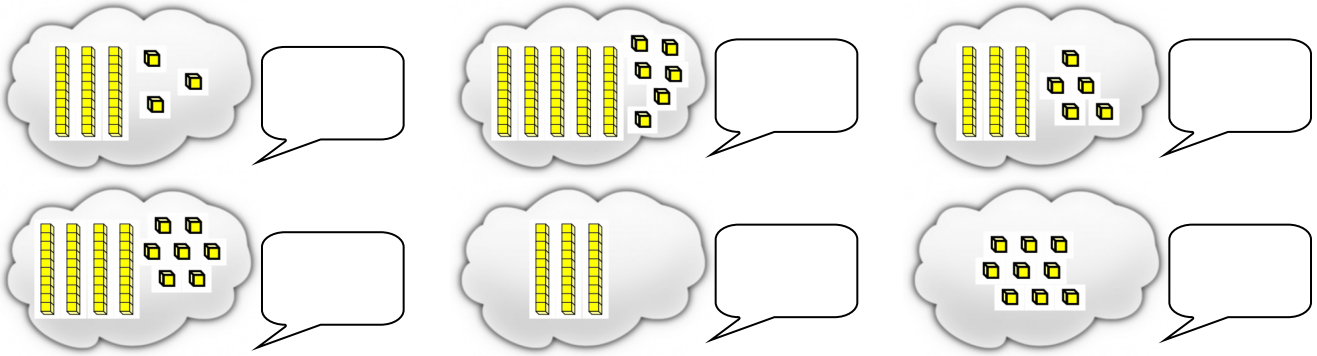

http://chezlulu.eklablog.fr

Ecris le nombre de cubes dans chaque nuage.

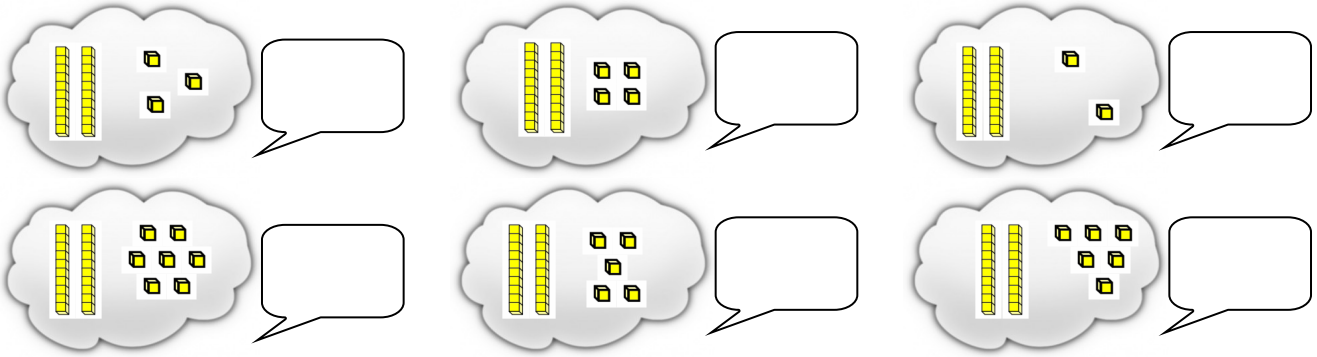

http://chezlulu.eklablog.fr

Ecris le nombre de cubes dans chaque nuage.

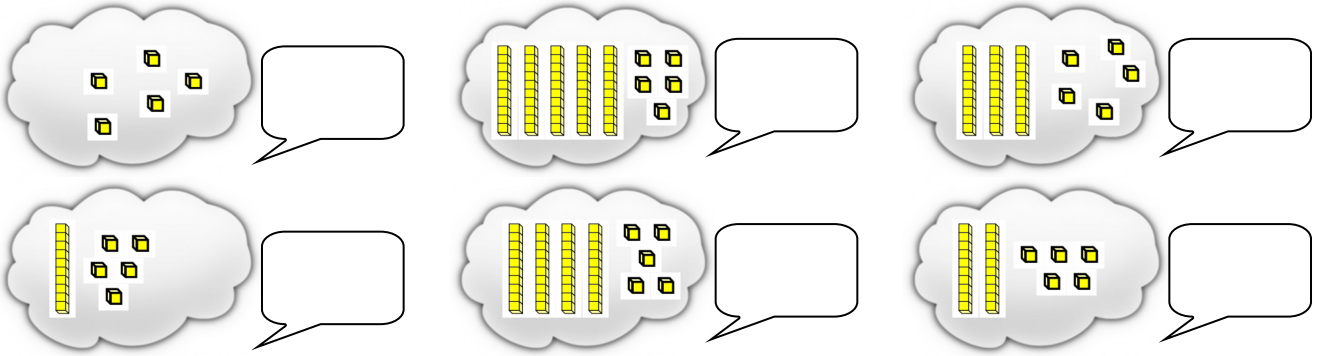

http://chezlulu.eklablog.fr

Ecris le nombre de cubes dans chaque nuage.

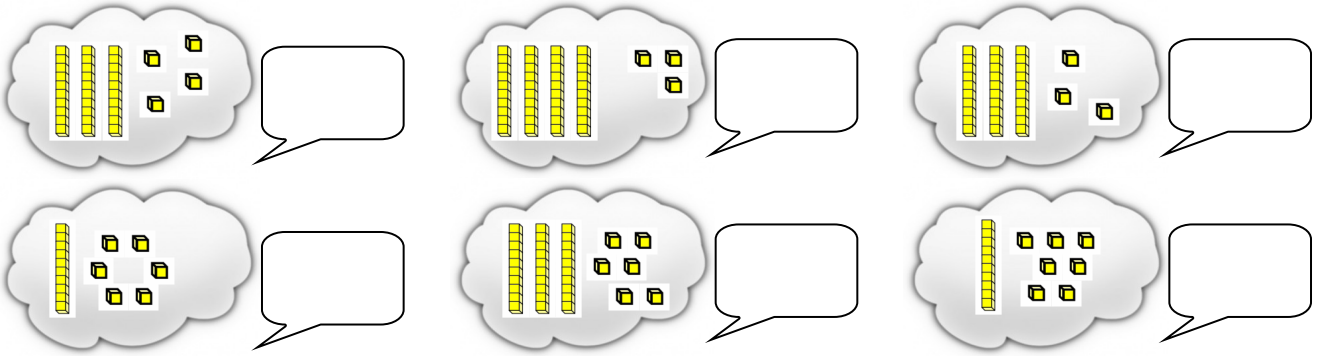

http://chezlulu.eklablog.fr

Ecris le nombre de cubes dans chaque nuage.

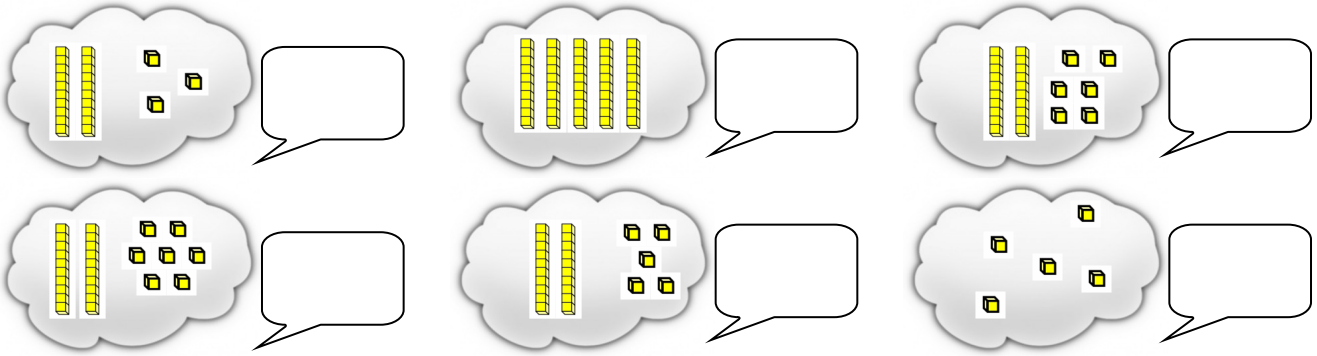

http://chezlulu.eklablog.fr

Ecris le nombre de cubes dans chaque nuage.

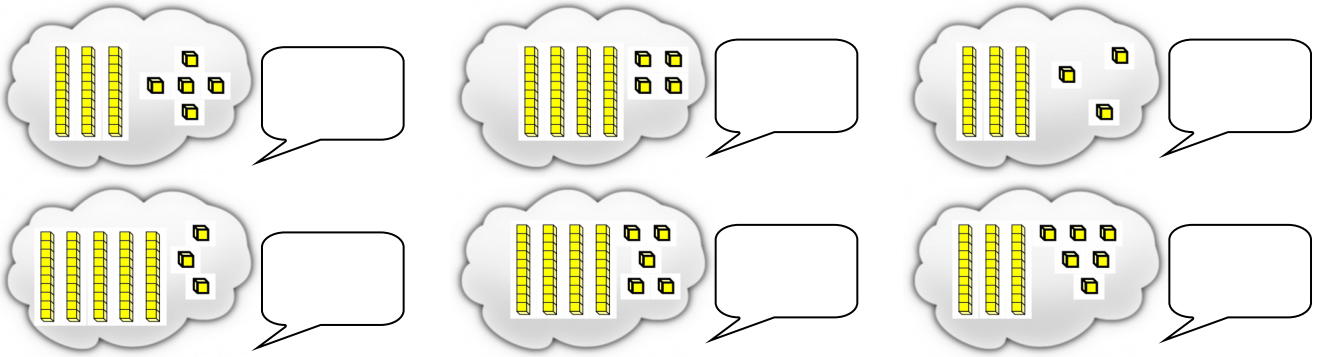

http://chezlulu.eklablog.fr

Ecris le nombre de cubes dans chaque nuage.

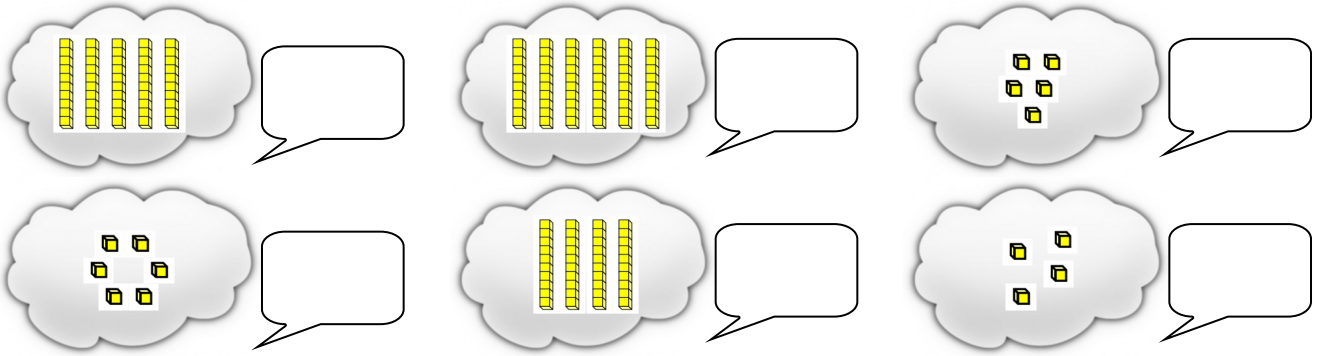

http://chezlulu.eklablog.fr

Ecris le nombre de cubes dans chaque nuage.

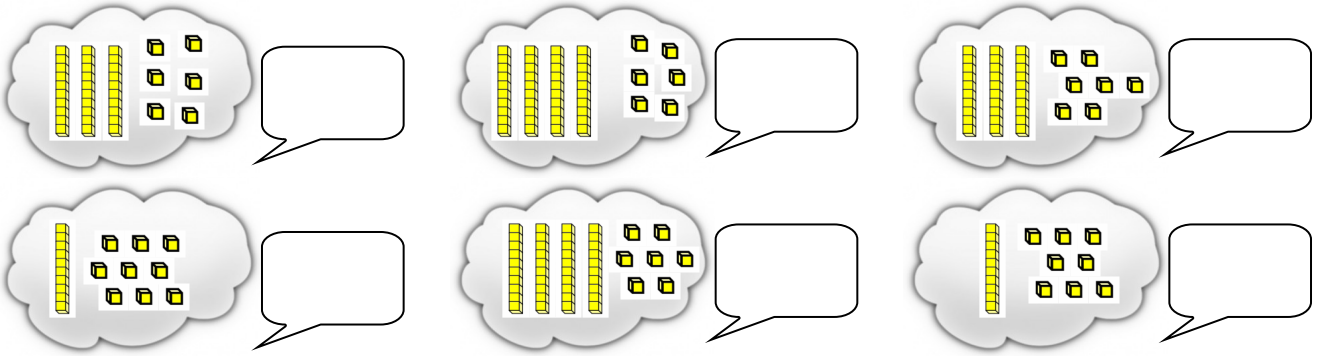

http://chezlulu.eklablog.fr

Ecris le nombre de cubes dans chaque nuage.

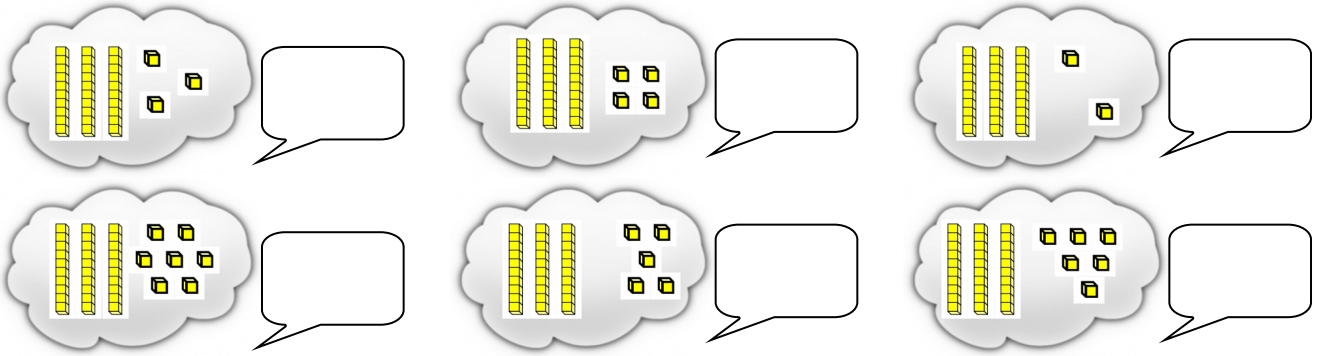

http://chezlulu.eklablog.fr

Ecris le nombre de cubes dans chaque nuage.

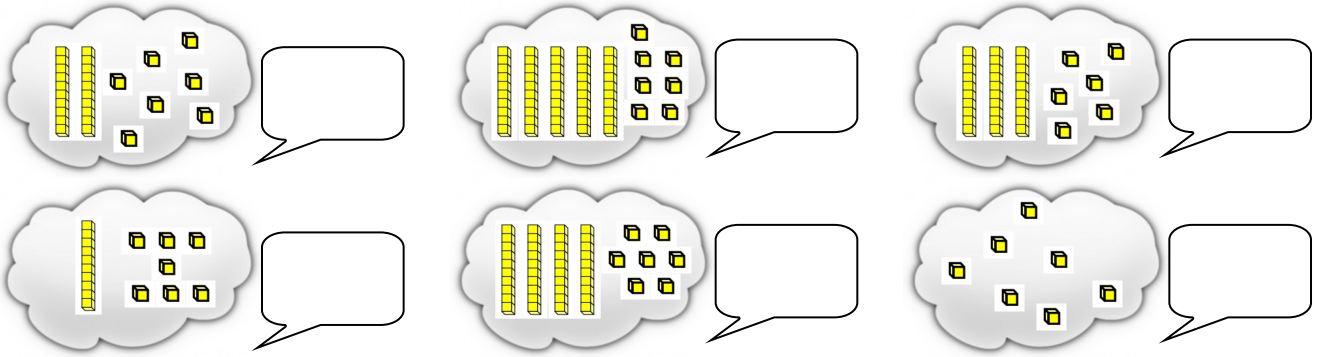

http://chezlulu.eklablog.fr

Ecris le nombre de cubes dans chaque nuage.

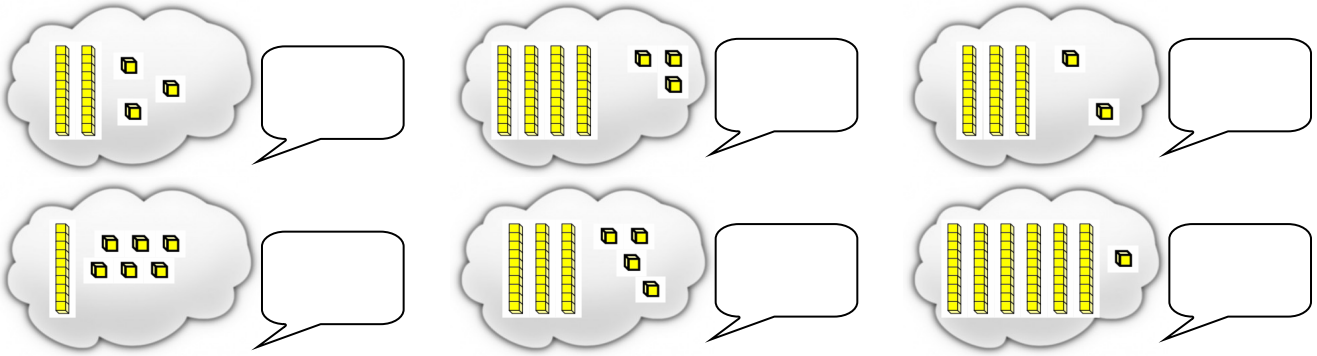

http://chezlulu.eklablog.fr

Ecris le nombre de cubes dans chaque nuage.

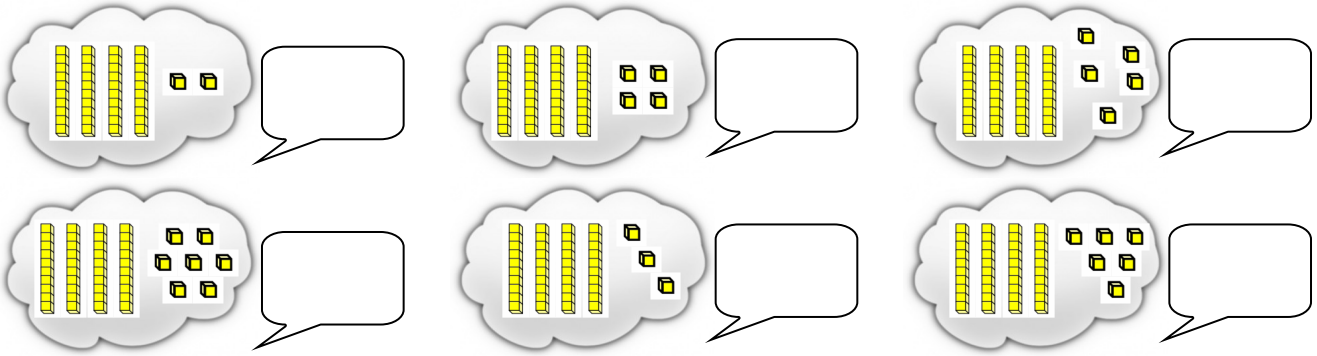

http://chezlulu.eklablog.fr

Ecris le nombre de cubes dans chaque nuage.

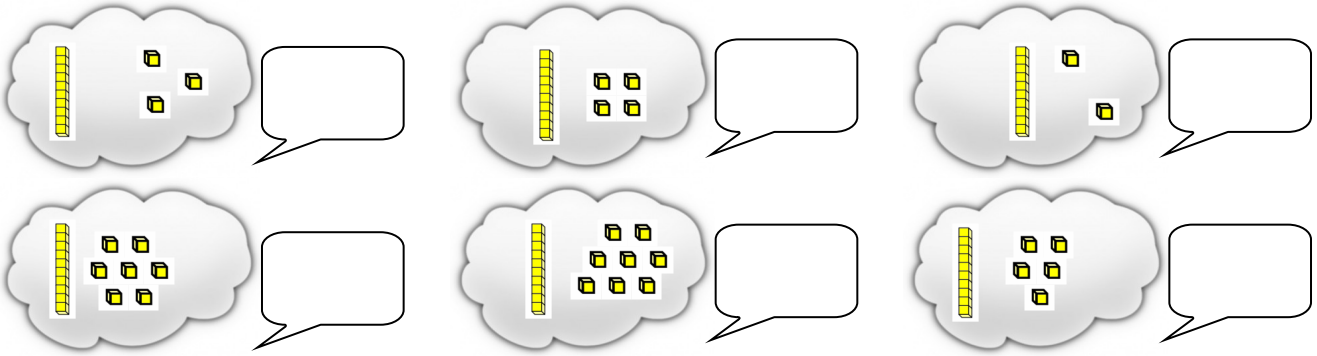

http://chezlulu.eklablog.fr

Ecris le nombre de cubes dans chaque nuage.

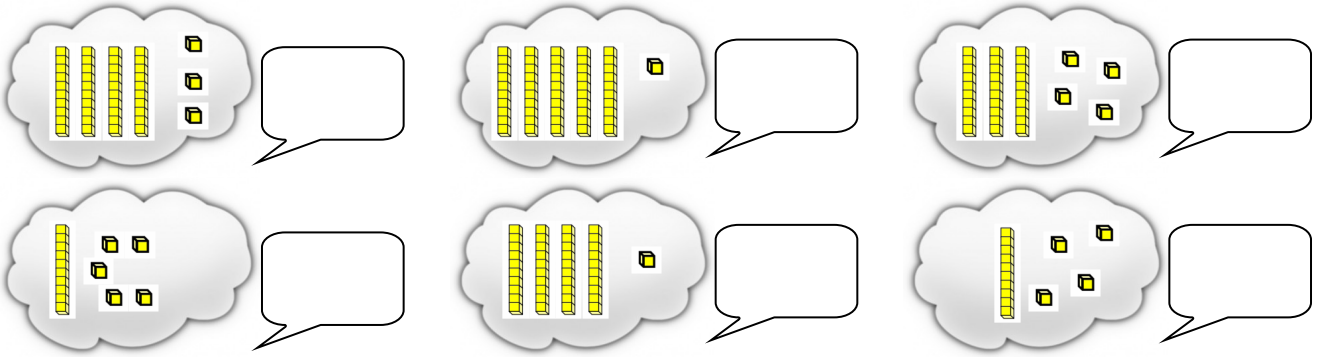

http://chezlulu.eklablog.fr

Ecris le nombre de cubes dans chaque nuage.

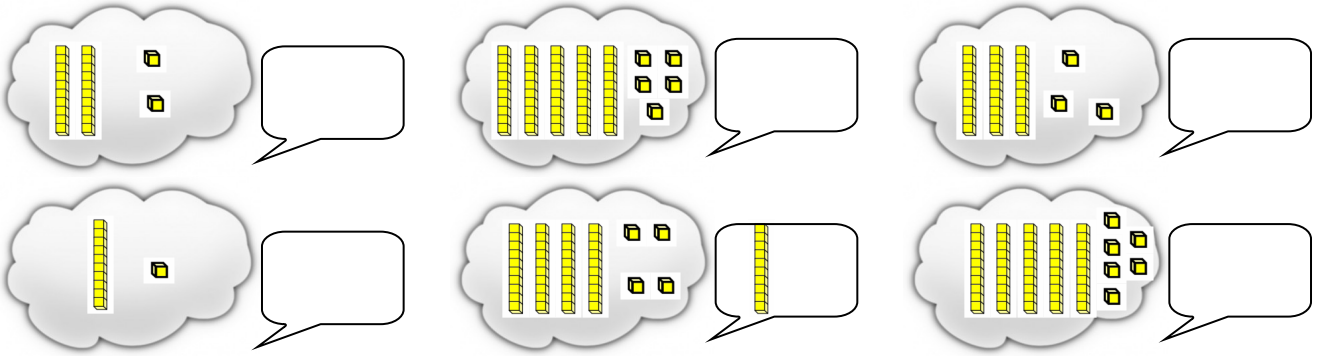

http://chezlulu.eklablog.fr

Ecris le nombre de cubes dans chaque nuage.

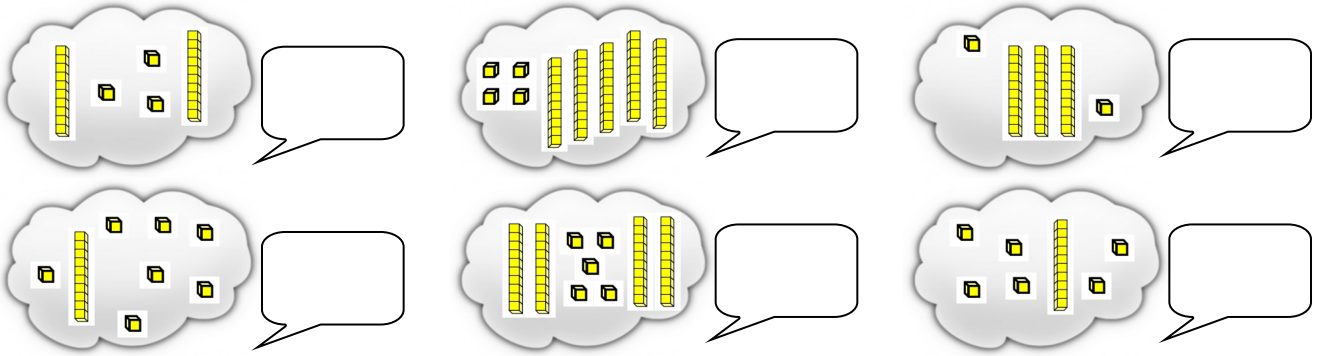

http://chezlulu.eklablog.fr

Ecris le nombre de cubes dans chaque nuage.

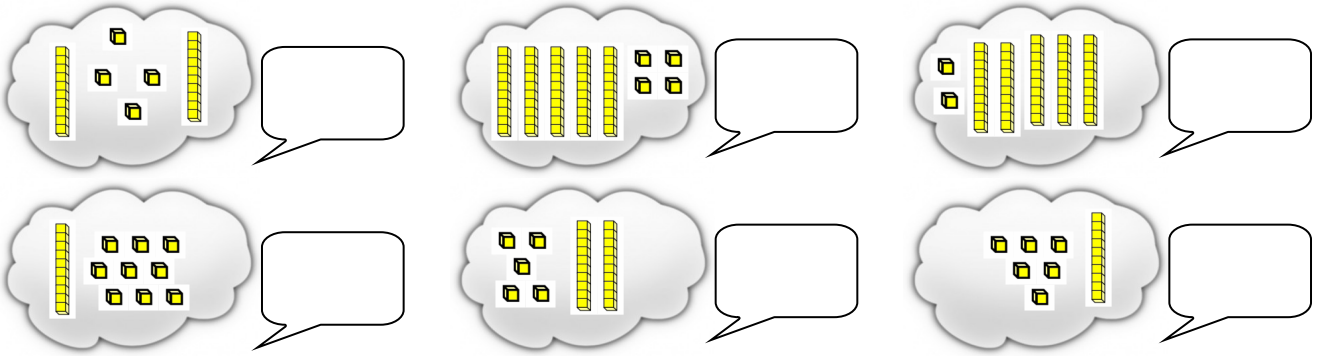

http://chezlulu.eklablog.fr

Ecris le nombre de cubes dans chaque nuage.

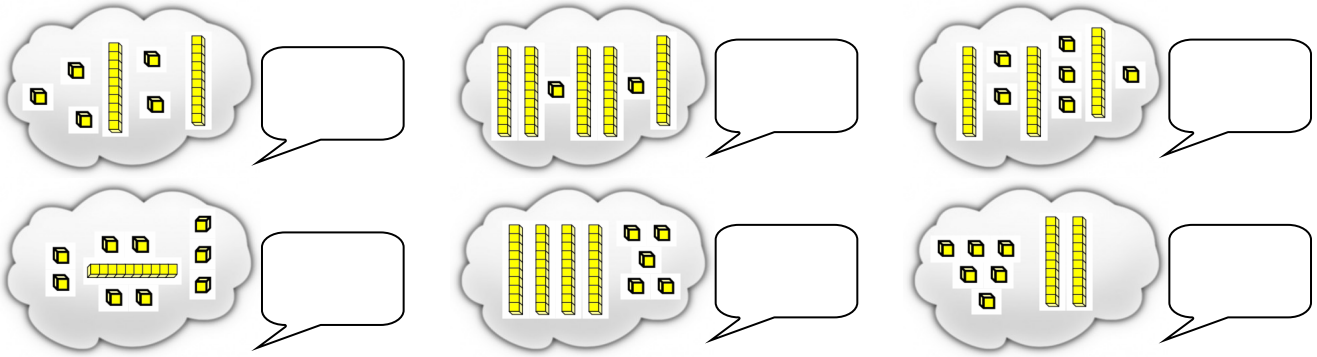

http://chezlulu.eklablog.fr

Ecris le nombre de cubes dans chaque nuage.

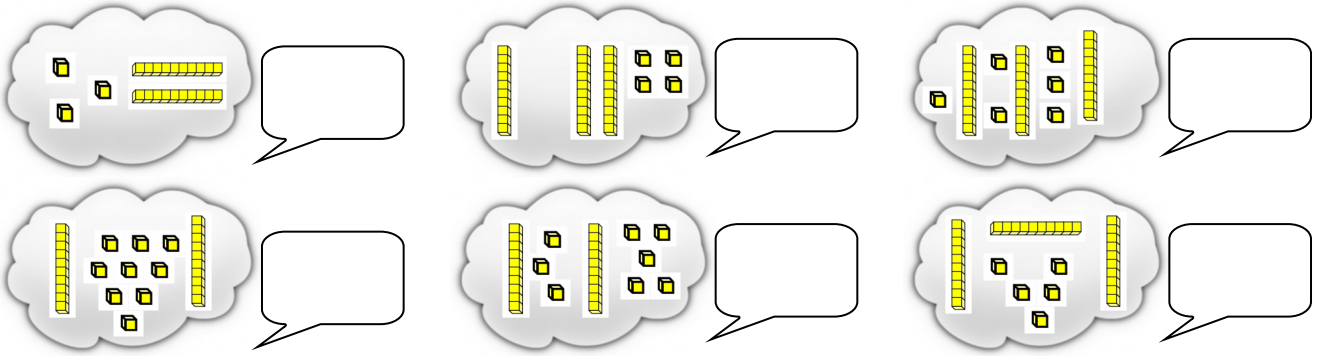

http://chezlulu.eklablog.fr